Grade 1 – Math
Comparing Sets

Example	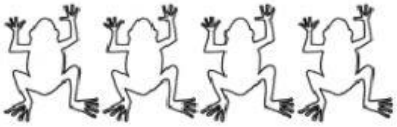	is more than > **as many as =** is less than <	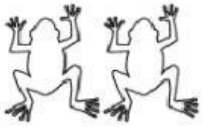
1)	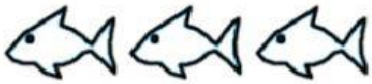	is more than > **as many as =** is less than <	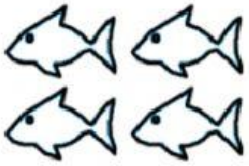
2)	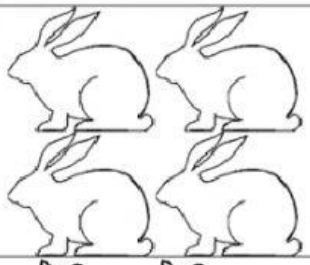	is more than > **as many as =** is less than <	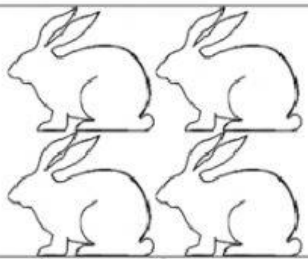
3)	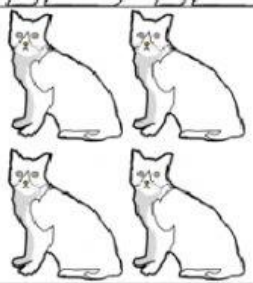	is more than > **as many as =** is less than <	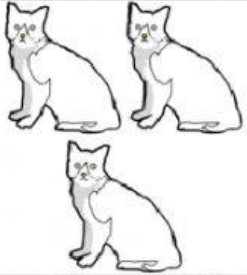
4)	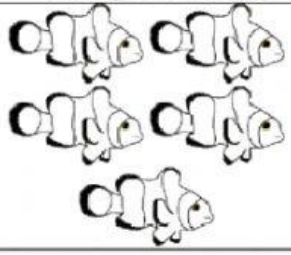	is more than > **as many as =** is less than <	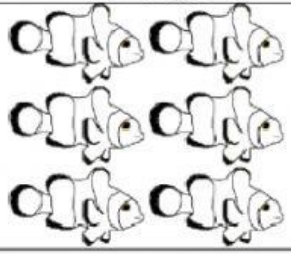
5)	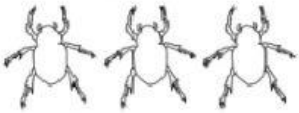	is more than > **as many as =** is less than <	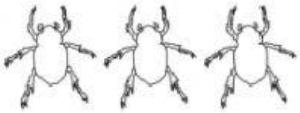

LIVEWORKSHEETS

Compare the sets. Write greater than, less than or as many as inside the box.

1)	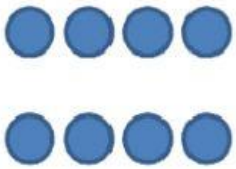		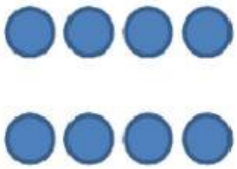
2)	6		5
3)	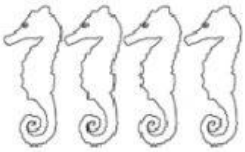		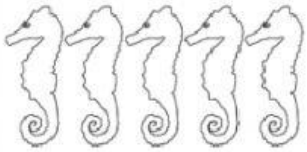
4)	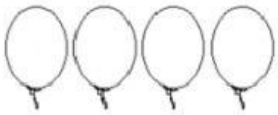		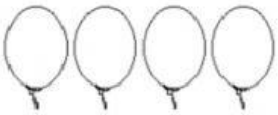
5)	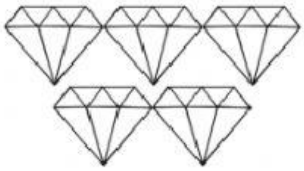		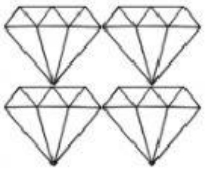
6)	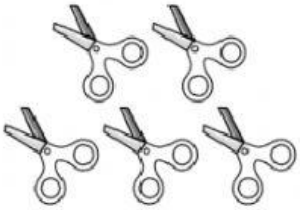		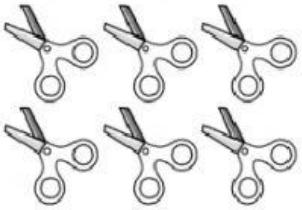

LIVEWORKSHEETS