NAMA:_____ KELAS:_____

Operasi Tambah Dalam Lingkungan 18

1.	3 + 2 = ☐	2.	5 + 4 = ☐
3.	7 + 2 = ☐	4.	6 + 3 = ☐
5.	10 + 1 = ☐	6.	12 + 5 = ☐

LIVEWORKSHEETS

7.	13 + 4 = ☐	8.	11 + 6 = ☐
9.	10 + 6 = ☐	10.	15 + 2 = ☐
11.	16 + 1 = ☐	12.	12 + 3 = ☐

LIVEWORKSHEETS