Toán: Phép cộng với số 1, 2, 3, 4

Tính

A.

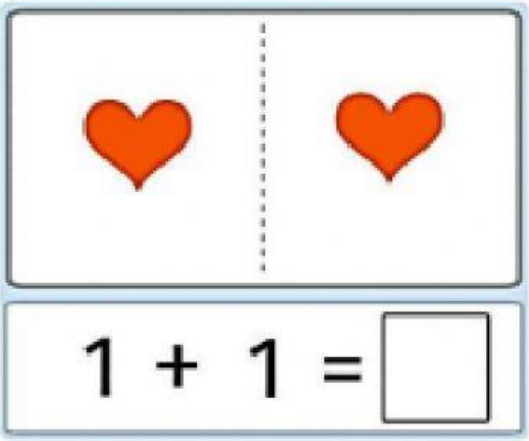

1 + 1 = ☐

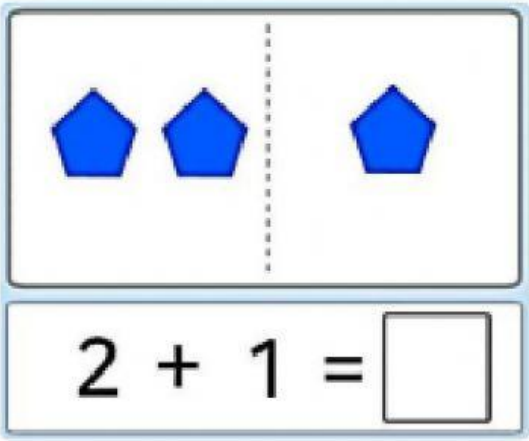

2 + 1 = ☐

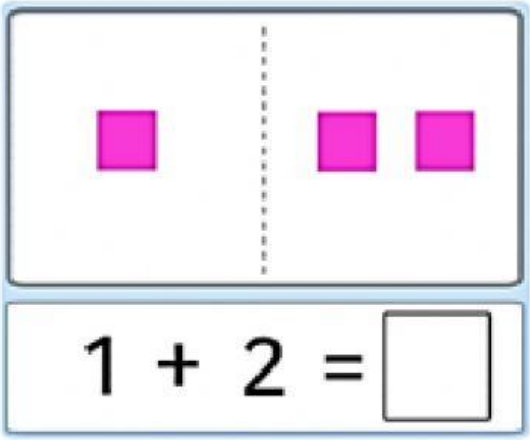

1 + 2 = ☐

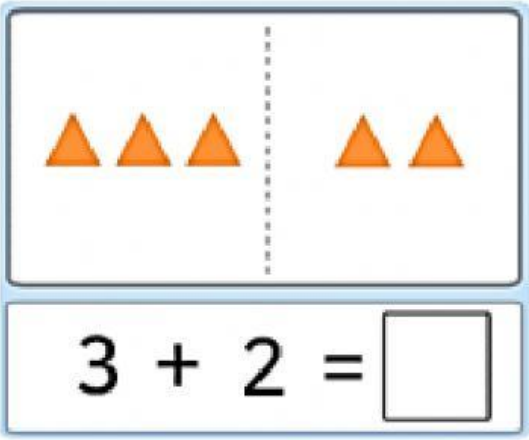

3 + 2 = ☐

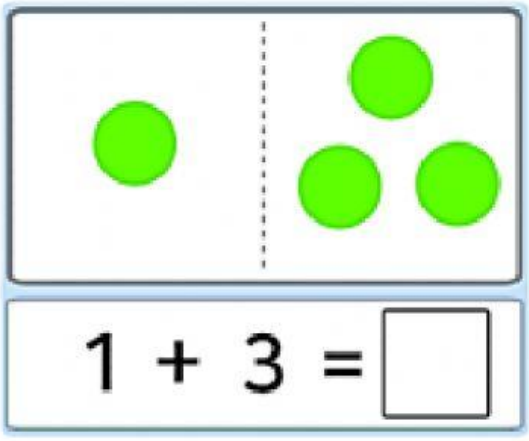

1 + 3 = ☐

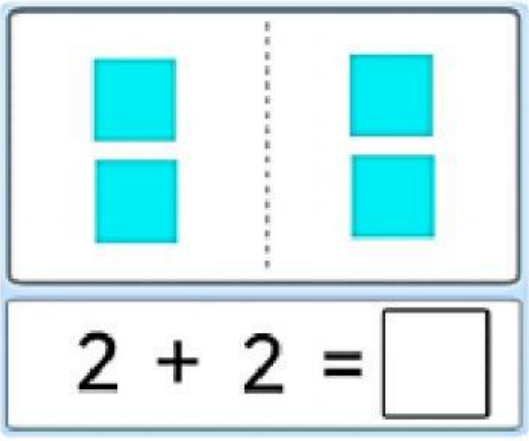

2 + 2 = ☐

LIVEWORKSHEETS

B.

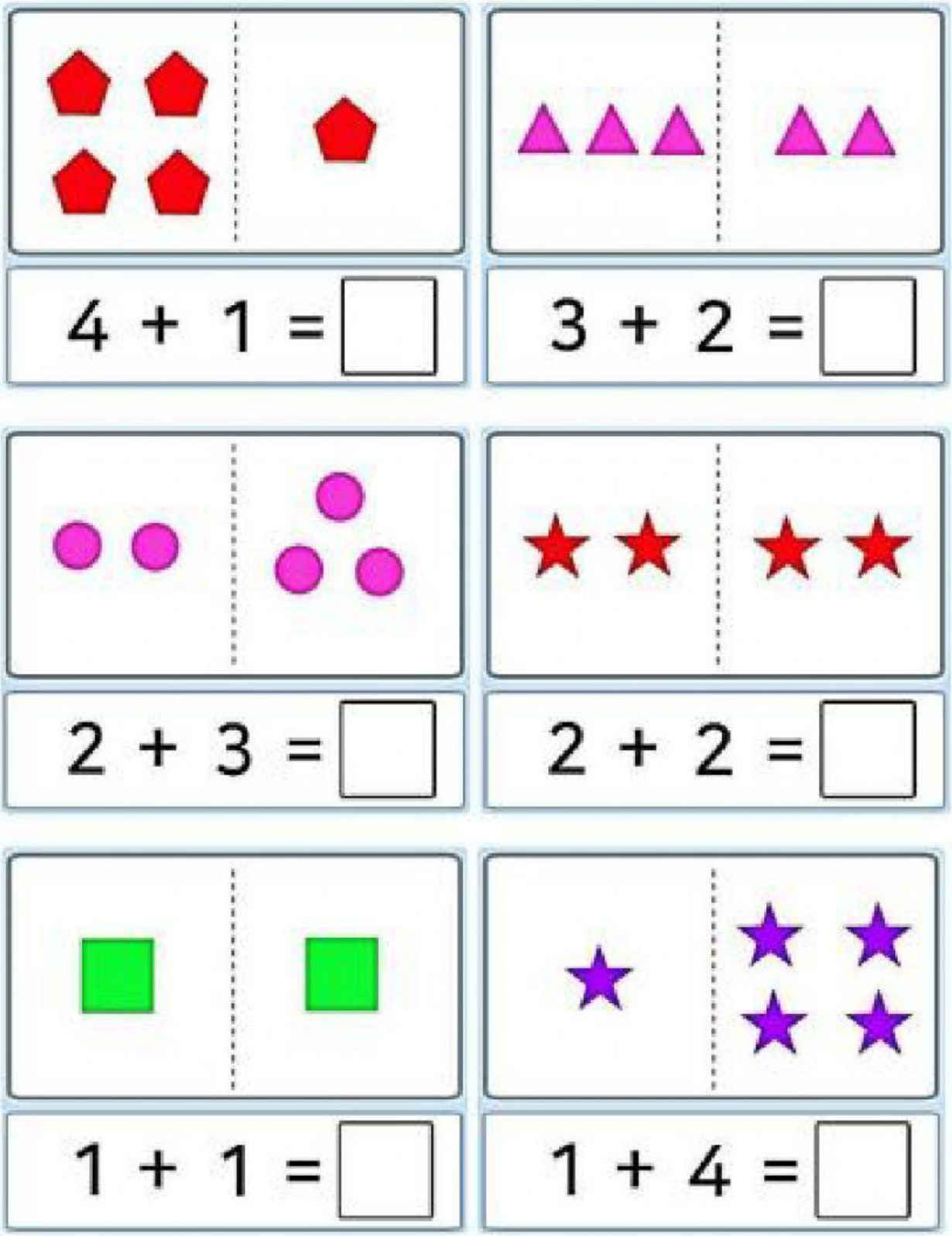

LIVEWORKSHEETS