I.E.P. Miraflores School

AREA: MATEMATICA - TEMA: EL NUMERO 18

AULA: 5 AÑOS Miss Chabela

1. **COMPLETA NUMEROS ANTERIOR Y POSTERIOR**

	17	
	16	
	10	
	6	

	18	
	7	
	9	
	13	

2. **CUENTA Y ESCOGE**

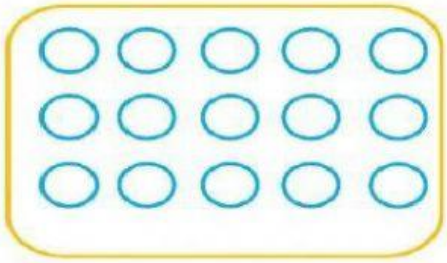

15 16 17

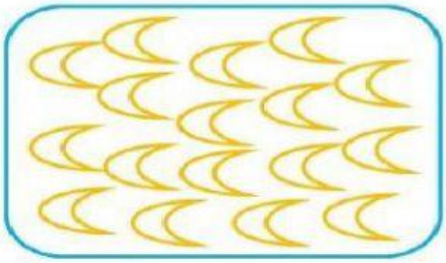

16 17 18

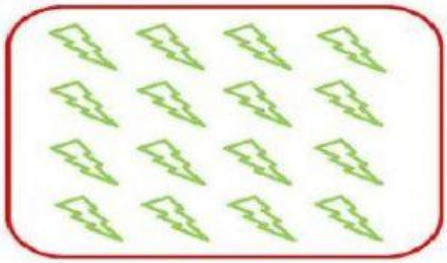

14 15 16

LIVEWORKSHEETS

3.

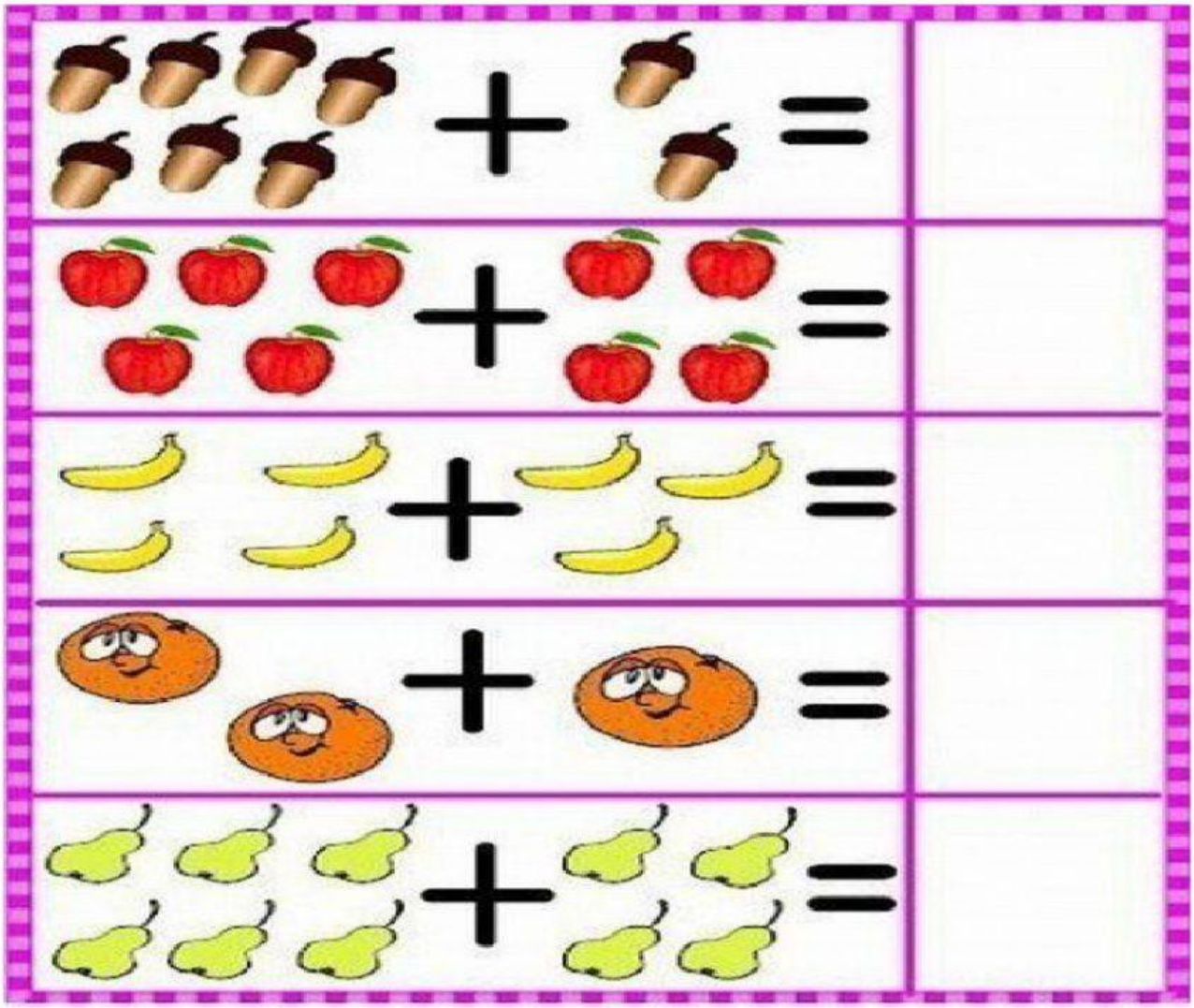

SUMA

4. **COMPLETA**

1			4		6			9
	11		13			16	17	

LIVEWORKSHEETS

5. RESTA

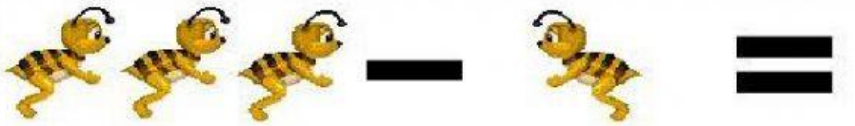	
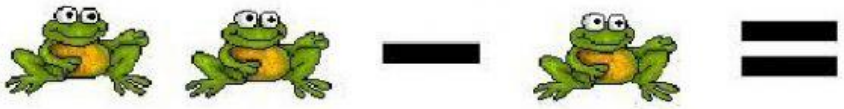	
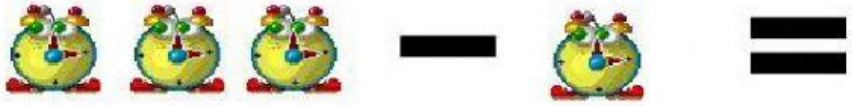	
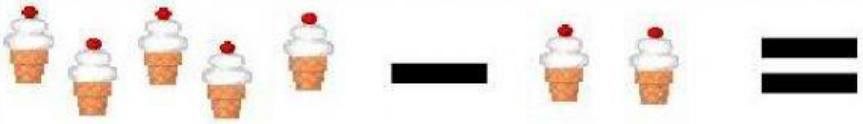	
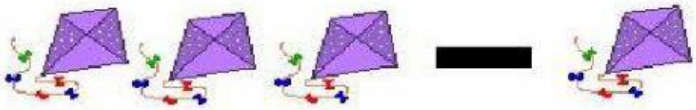	

LIVEWORKSHEETS