Which part of the plant that we eat?

Write: roots - stem - leaves - flowers – fruits – seeds

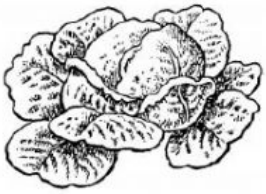 cabbage	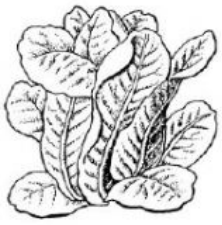 lettuce	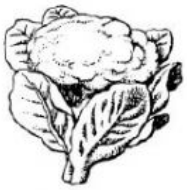 cauliflower
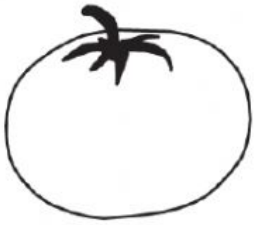 tomato	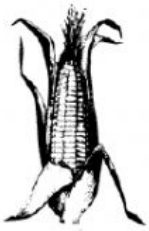 corn	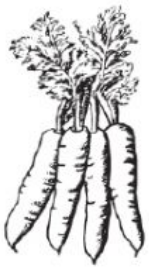 carrots
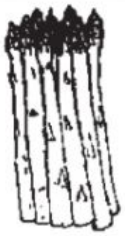 asparagus	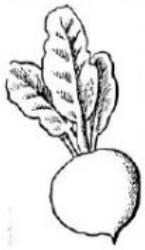 beets	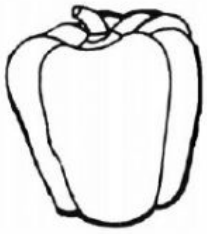 pepper
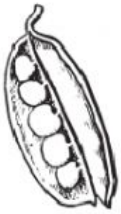 peas	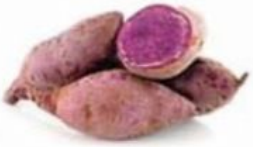 Sweet Potatoes	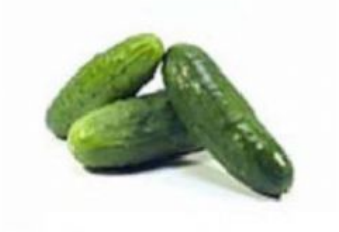 Cucumbers

LIVEWORKSHEETS

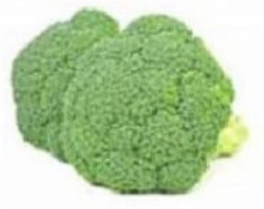 Broccoli	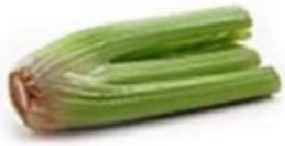 Celery	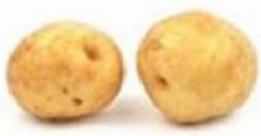 Potatoes
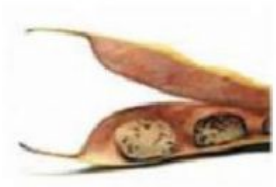 Beans	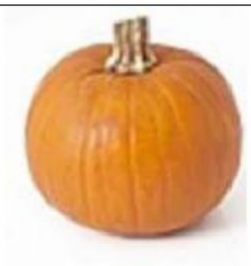 Pumpkins	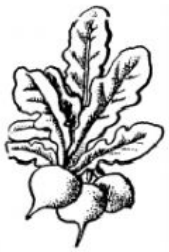 radishes

II.

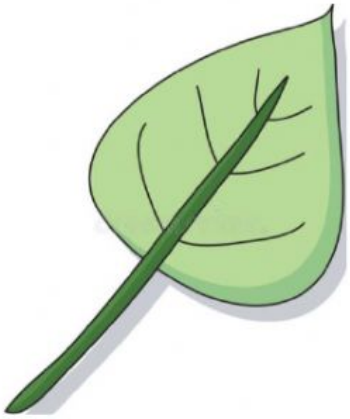

Based on this picture, answer the questions below:

a. Name this part of the plant.

_____

b. Complete this table.

Parts	Function

LIVEWORKSHEETS