ÁREA DE UN CÍRCULO

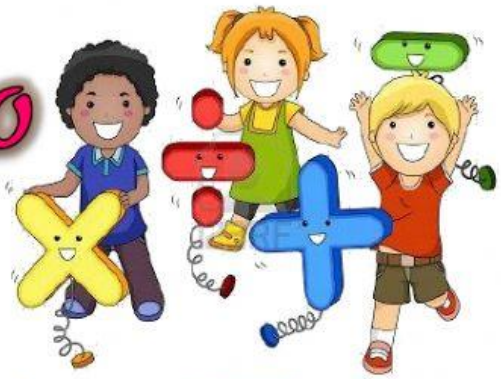

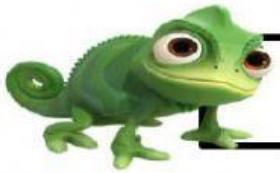

NOMBRES:

Halla el área de los siguientes círculos:

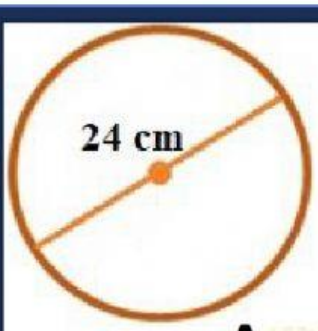

$A_o = \pi R^2$

$A_o =$

$A_o =$

$A_o =$

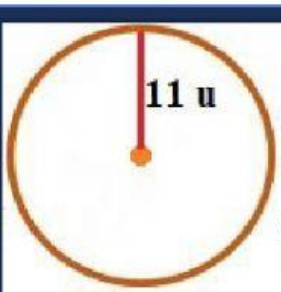

$A_o = \pi R^2$

$A_o =$

$A_o =$

$A_o =$

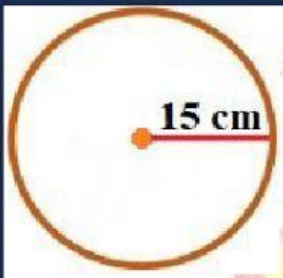

$A_o = \pi R^2$

$A_o =$

$A_o =$

$A_o =$

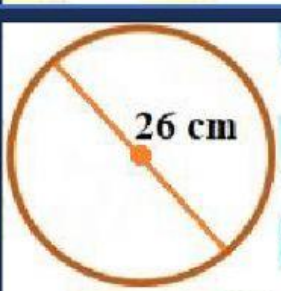

$A_o = \pi R^2$

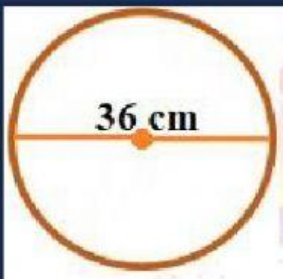

$A_o =$

$A_o =$

$A_o =$

$A_o = \pi R^2$

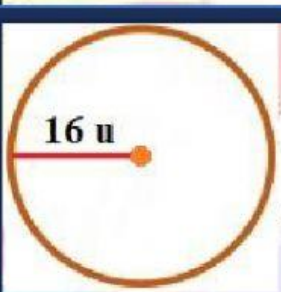

$A_o =$

$A_o =$

$A_o =$

$A_o = \pi R^2$

$A_o =$

$A_o =$

$A_o =$

LIVEWORKSHEETS