- Cuenta los puntos de las fichas del dominó y une el resultado con el número que corresponda.
- Cuenta las bolitas y elige el número correcto.
- Completa con: <, >, =

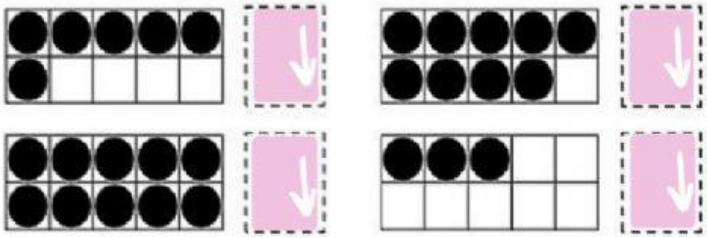

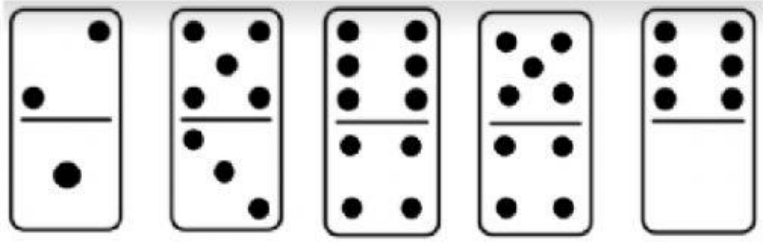

1 2 3 4 5 6 7 8 9 10

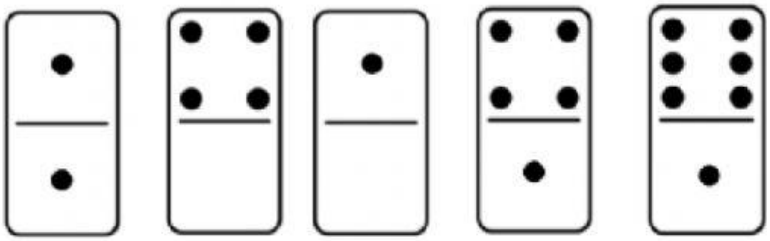

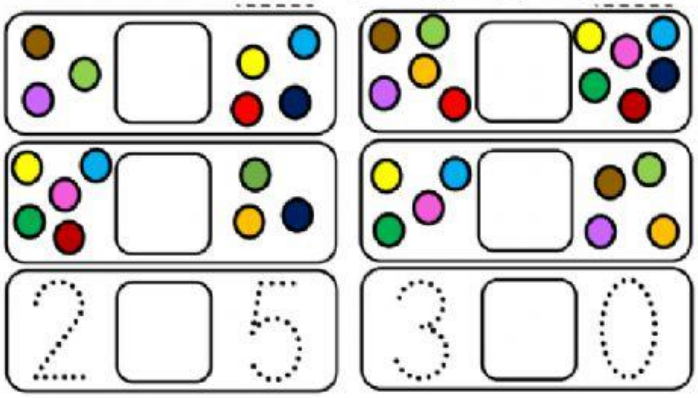

< < < > > =

alba_alp