FALTAN _____ 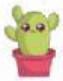 PARA

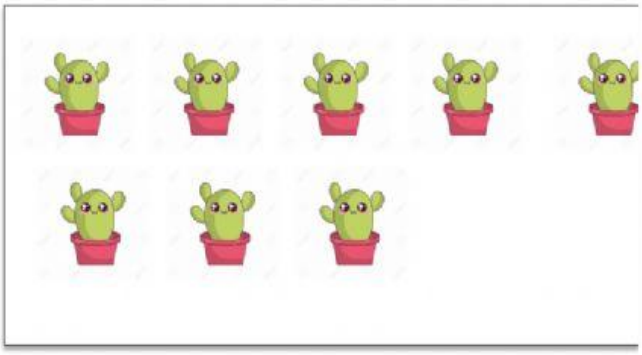

LLEGAR A 10

FALTAN _____ 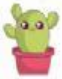 PARA

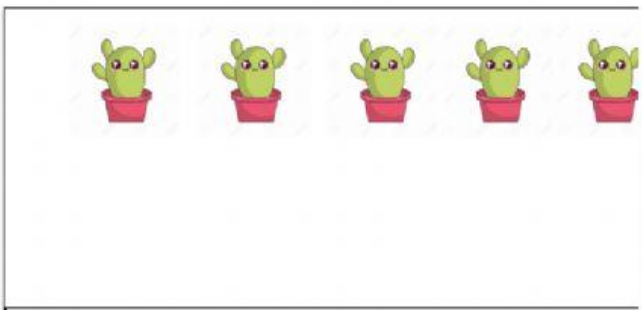

LLEGAR A 10

FALTAN _____ 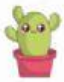 PARA

LLEGAR A 10

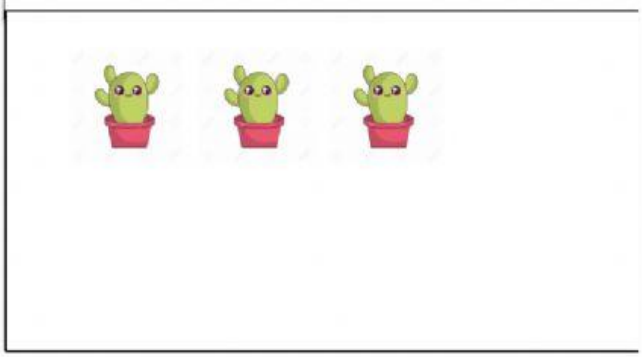

LIVEWORKSHEETS

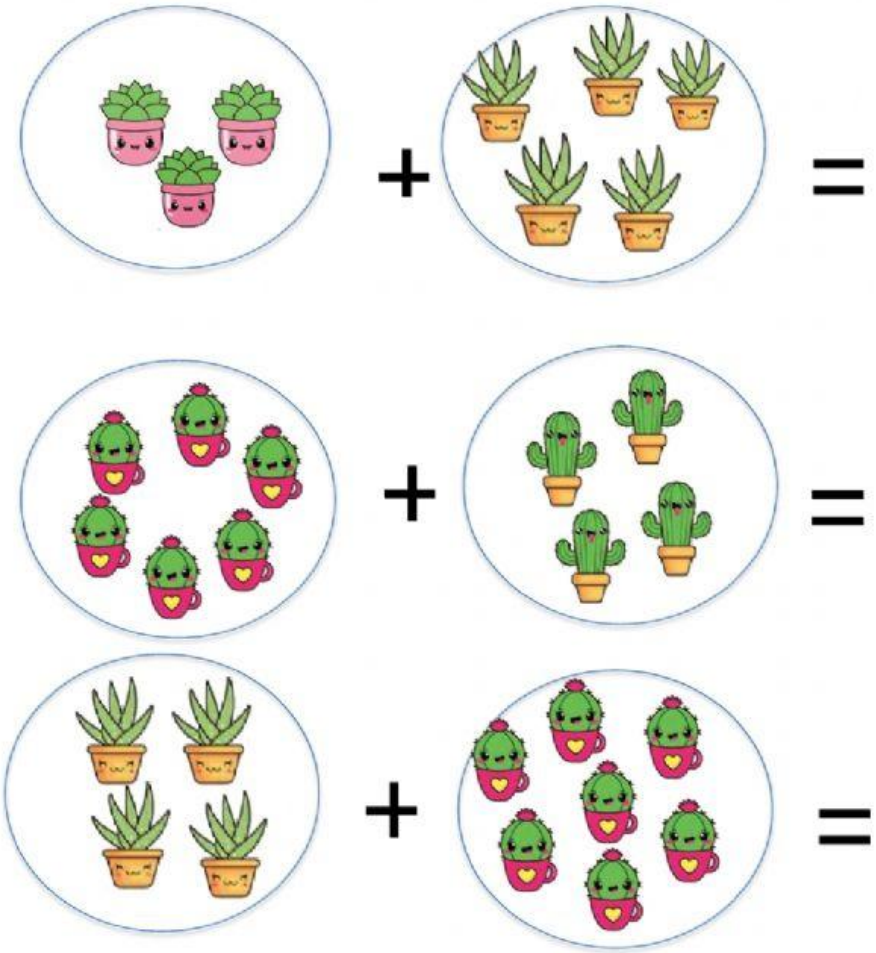

LIVEWORKSHEETS

¿ CÓMO SIGUE LA SERIE?

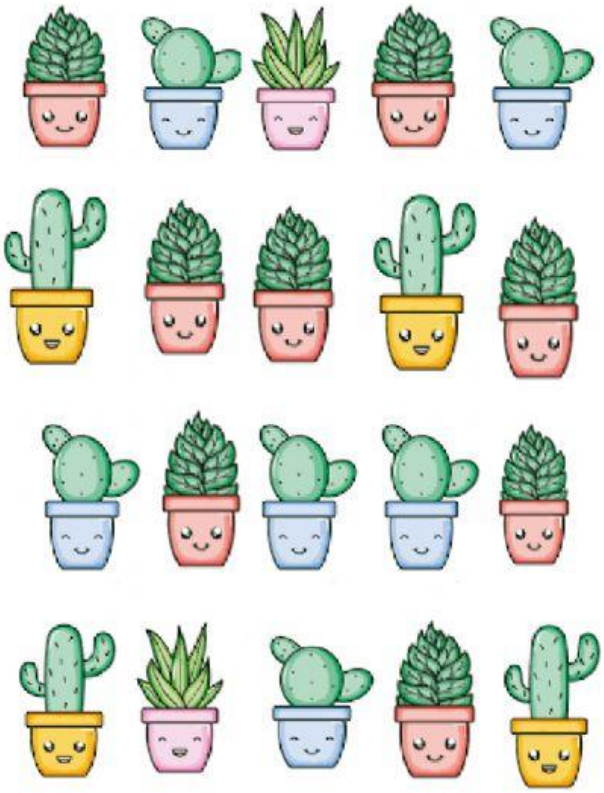

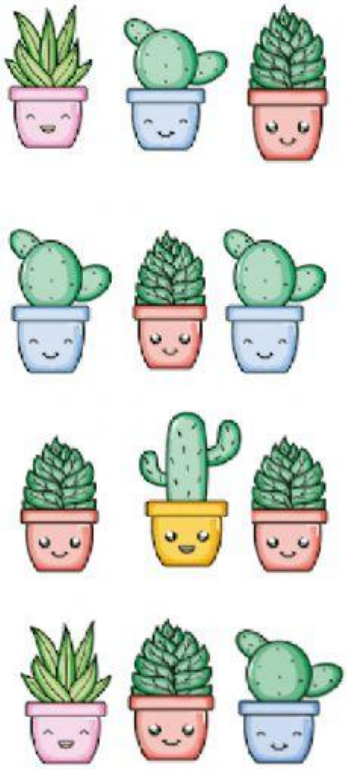

LIVEWORKSHEETS