CONTE A QUANTIDADE DAS IMAGENS E ESCOLHA A OPÇÃO CORRETA:

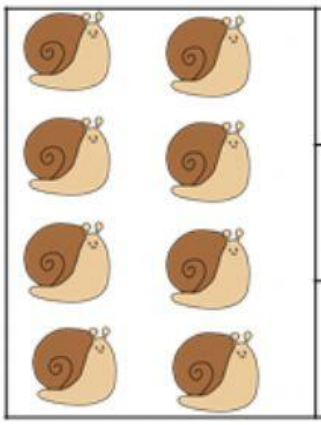

9
8
3

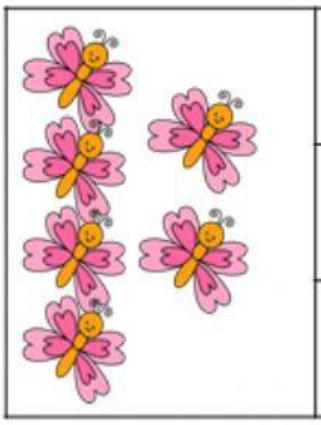

9
5
6

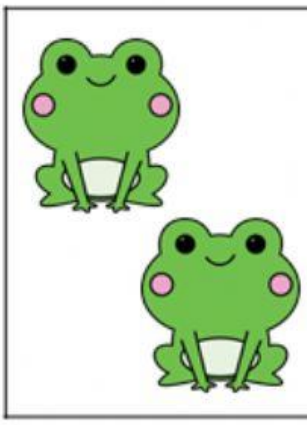

5
6
2

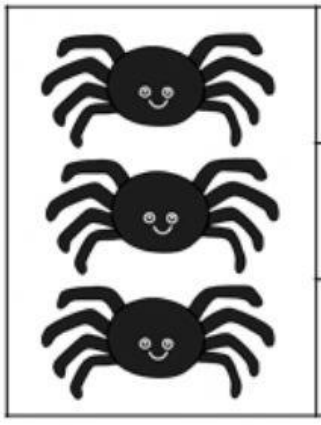

6
4
3

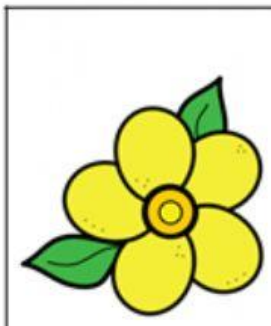

1
2
0

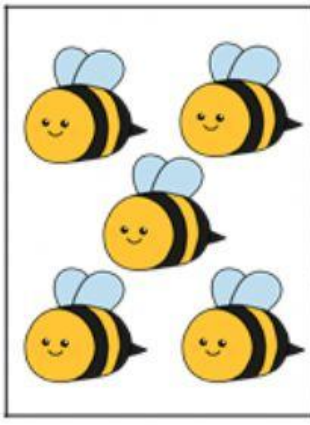

4
6
5

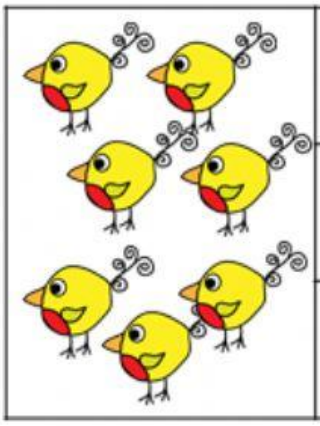

1
7
9

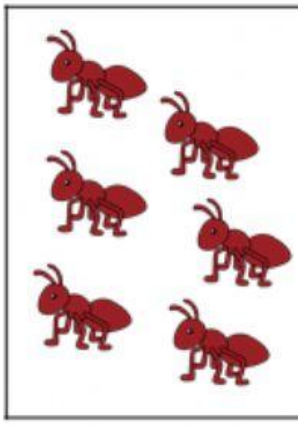

6
9
5

6
5
0

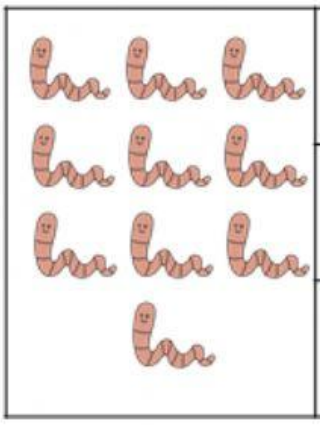

12
10
9

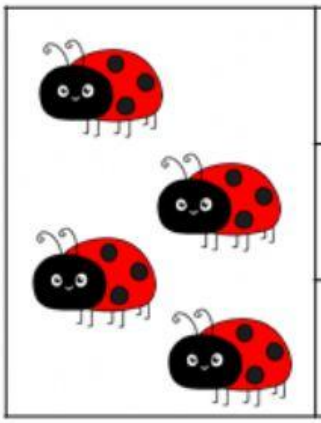

4
5
3

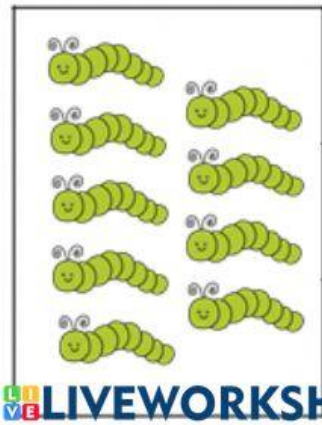

6
9
7

LIVEWORKSHEETS