B Mark ✓ the time that represents the shaded region on the clock face. **TP3**

1 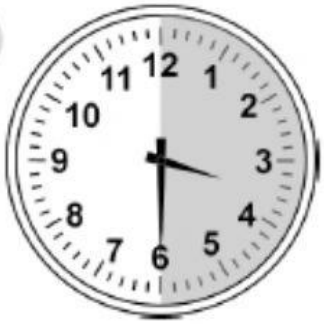	Half of an hour	
	Three quarters of an hour	

2 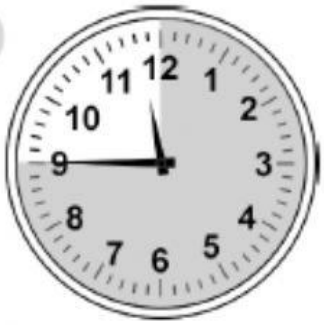	Three quarters of an hour	
	Quarter of an hour	

3 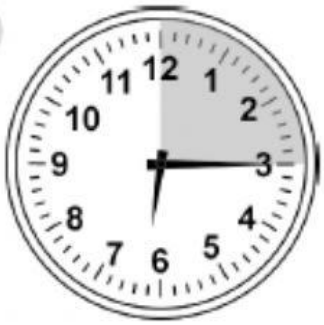	Half of an hour	
	Quarter of an hour	

4 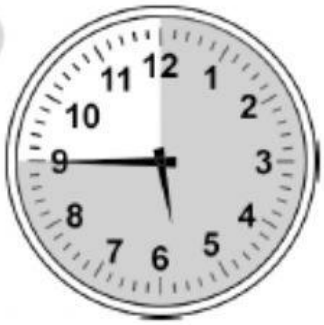	Quarter of an hour	
	Three quarters of an hour	

5 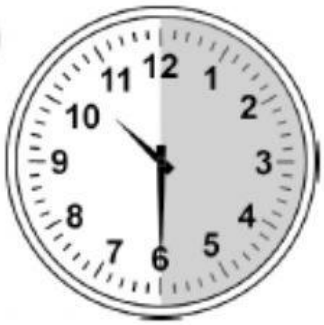	Quarter of an hour	
	Half of an hour	

LIVEWORKSHEETS