SUMAS CON PALILLOS

Realiza las sumas con tus palillos y completa.

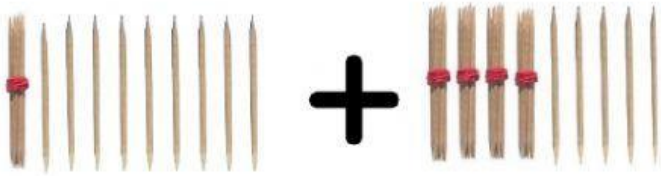

___ + ___ = ___

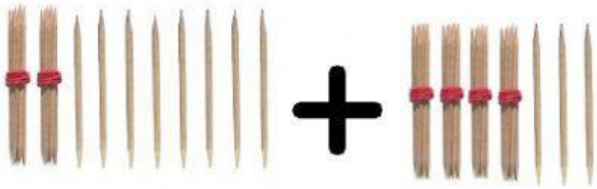

___ + ___ = ___

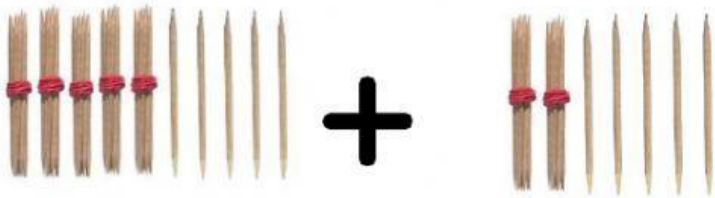

___ + ___ = ___

LIVEWORKSHEETS

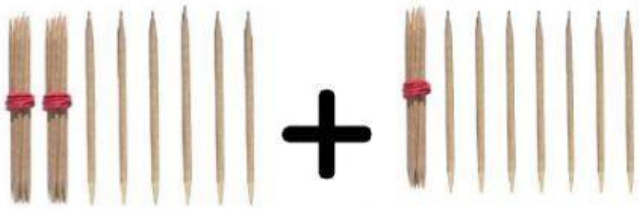

+ =

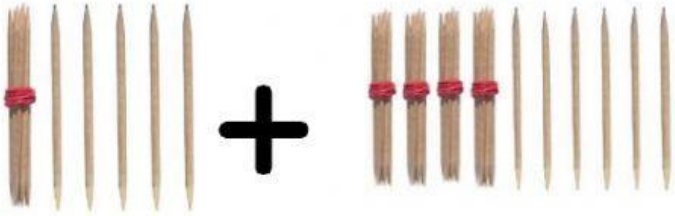

+ =

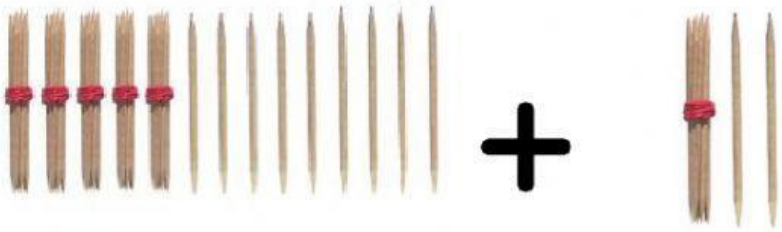

+ =

LIVEWORKSHEETS