Medians of Triangles Constructions

Locate the centroid of each triangle.

5)

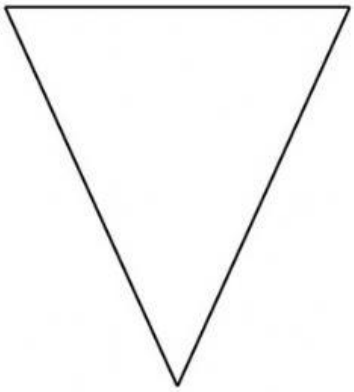

6)

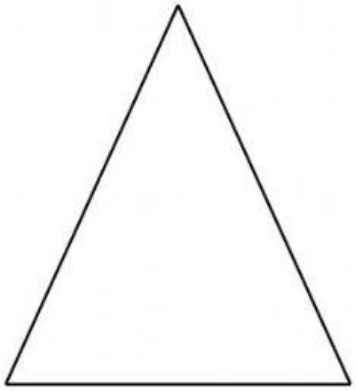

Construct all 3 medians in each triangle to show they are concurrent.

7)

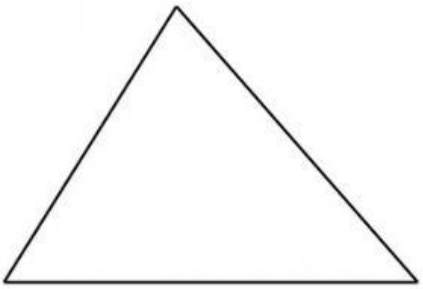

8)

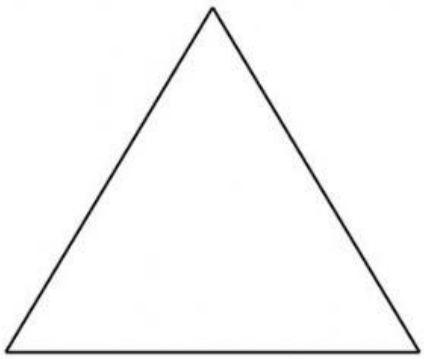

LIVEWORKSHEETS