COMPARE FRACTIONS

A. Compare and choose the correct answer.

1. 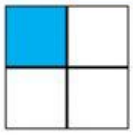 _____ 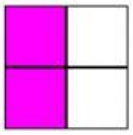

2. 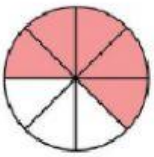 _____ 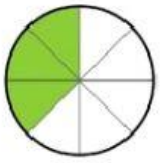

3. $\frac{4}{5}$ _____ $\frac{1}{5}$

4. $\frac{3}{7}$ _____ $\frac{6}{7}$

5. $\frac{7}{q}$ _____ $\frac{2}{q}$

B. Compare and write 'larger than' or 'smaller than'.

1. 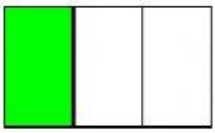 _____ 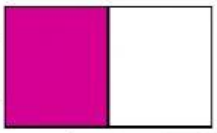

2. 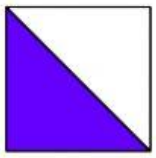 _____ 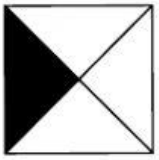

3. 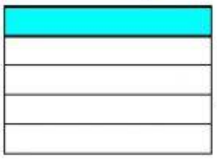 _____ 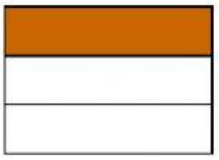

4. $\frac{1}{6}$ _____ $\frac{1}{4}$

5. $\frac{1}{3}$ _____ $\frac{1}{q}$

LIVEWORKSHEETS