Nama: Tarikh:

Tolak& Pangkah

Kira rama-rama yang telah (x) dan tolak. Kemudian, tulis jawapan yang betul.

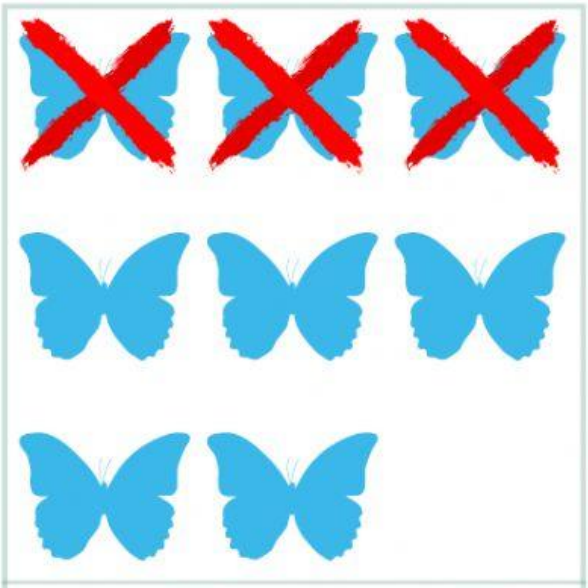

8 - ◯ = ◯

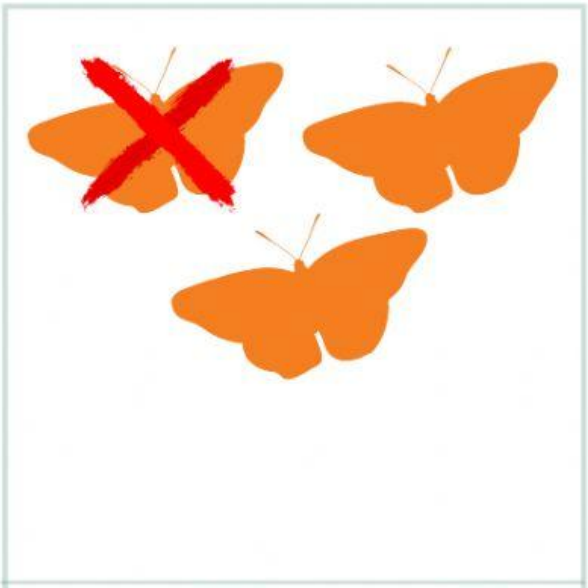

3 - ◯ = ◯

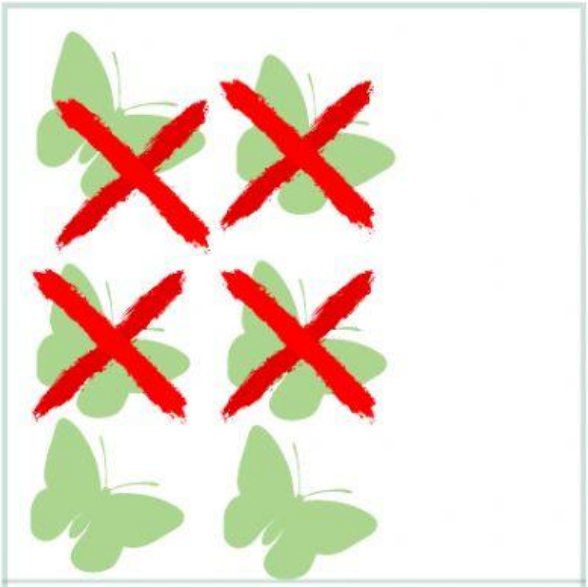

6 - ◯ = ◯

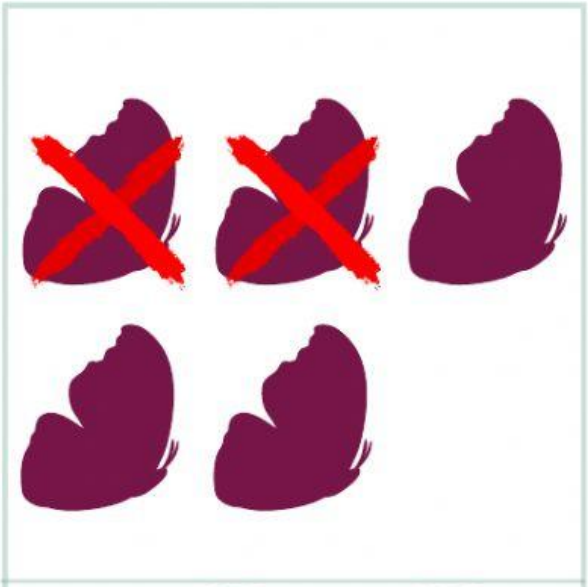

5 - ◯ = ◯

Disediakan oleh : Cikgu Nur Mahfuzah

LIVEWORKSHEETS

Nama: Tarikh:

Tolak& Pangkah

Kira rama-rama yang telah (x) dan tolak. Kemudian, tulis jawapan yang betul.

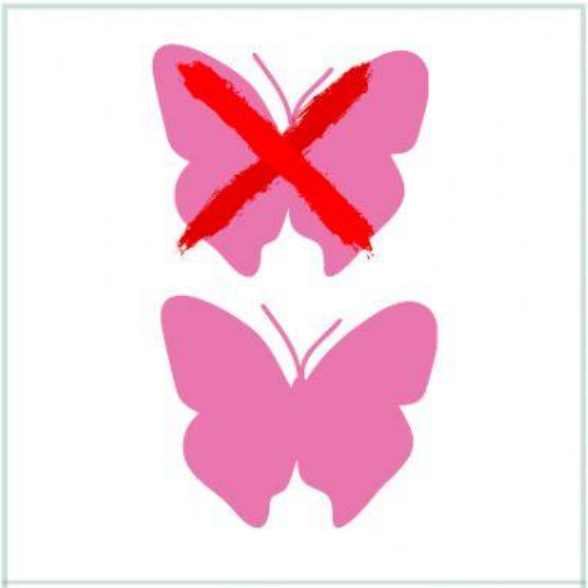

2 - ◯ = ◯

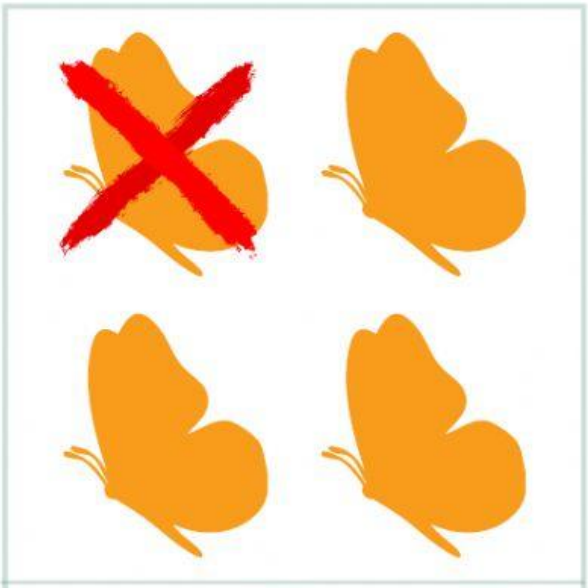

4 - ◯ = ◯

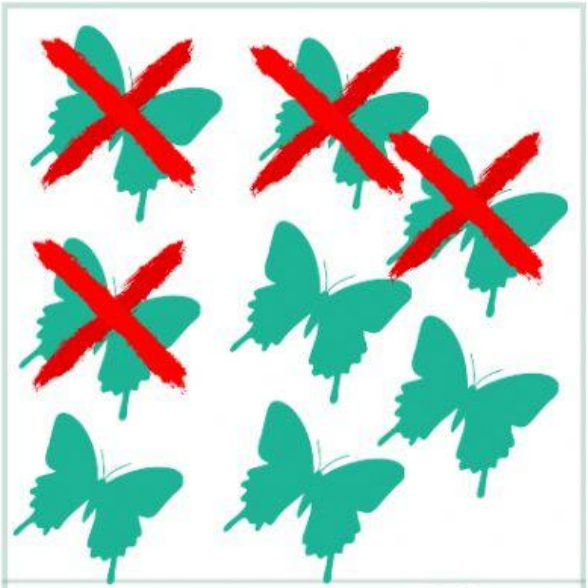

8 - ◯ = ◯

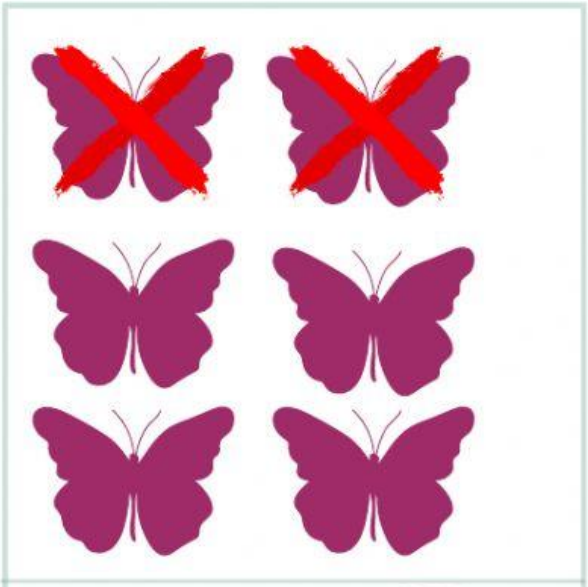

6 - ◯ = ◯

Disediakan oleh : Cikgu Nur Mahfuzah

LIVEWORKSHEETS

Nama: Tarikh:

Tolak& Pangkah

Kira rama-rama yang telah (x) dan tolak. Kemudian, tulis jawapan yang betul.

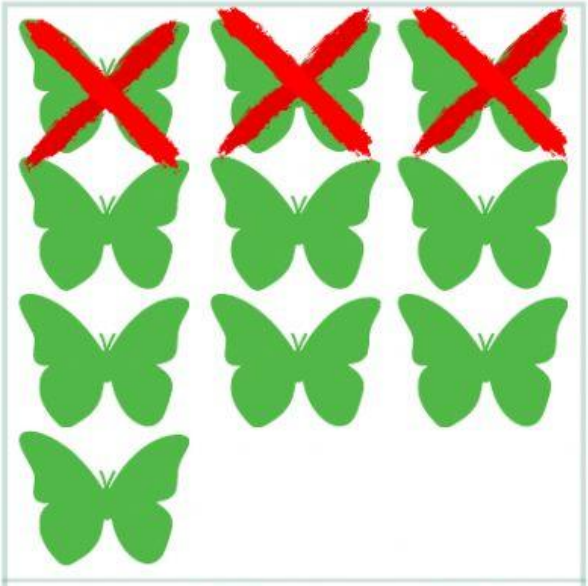

10 - ◯ = ◯

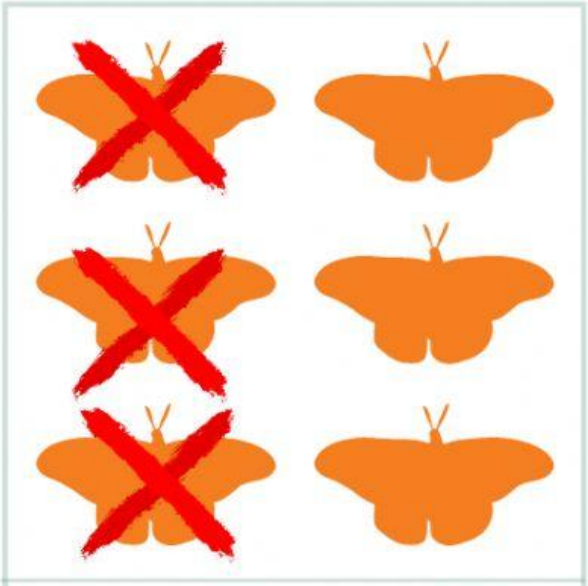

6 - ◯ = ◯

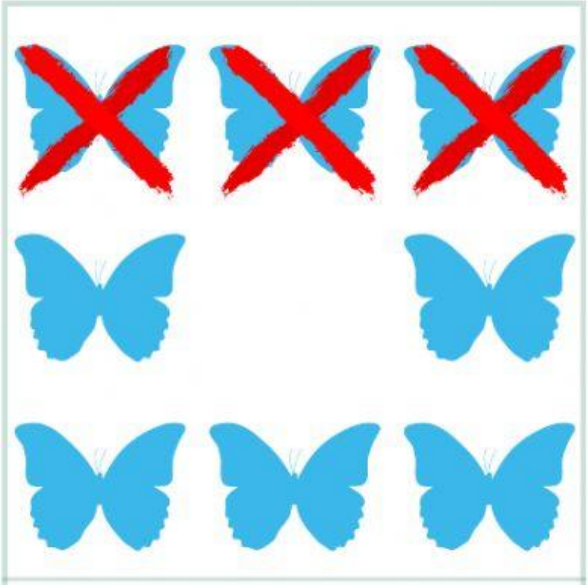

8 - ◯ = ◯

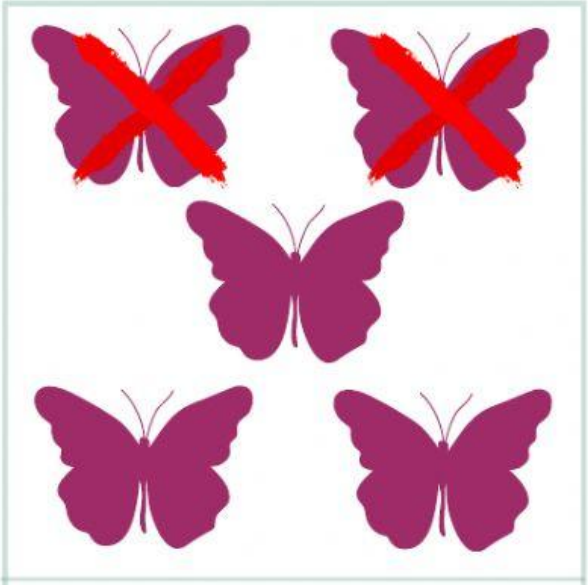

5- ◯ = ◯

Disediakan oleh : Cikgu Nur Mahfuzah

LIVEWORKSHEETS