Write the correct time underneath the clock:

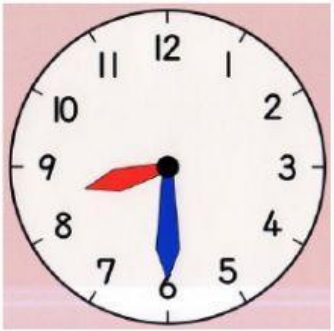	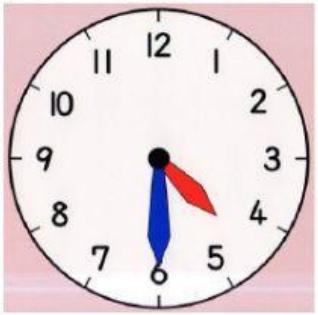	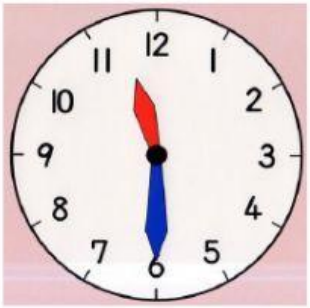
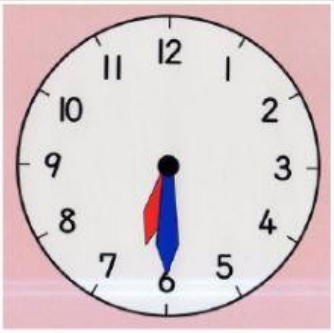	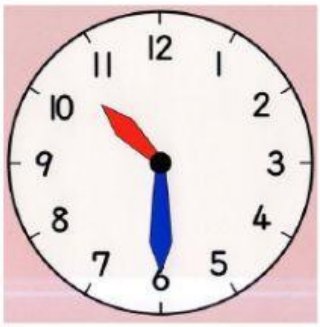	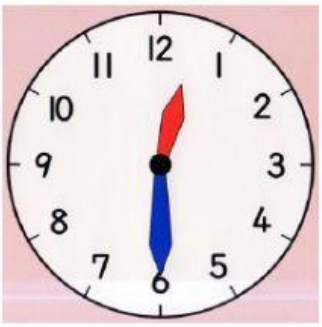

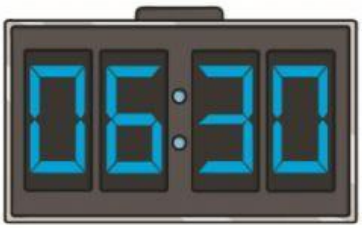

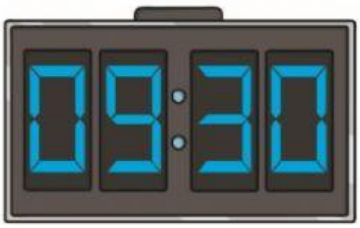

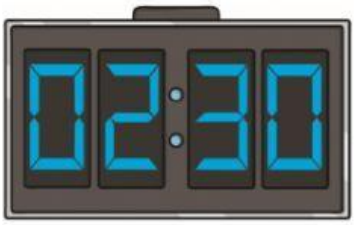

Draw a line from the digital time to the time in words:

Half past 2

Half past 6

Half past 9

LIVEWORKSHEETS