THEME 1 NUMBERS Lesson 4

A. Look and write

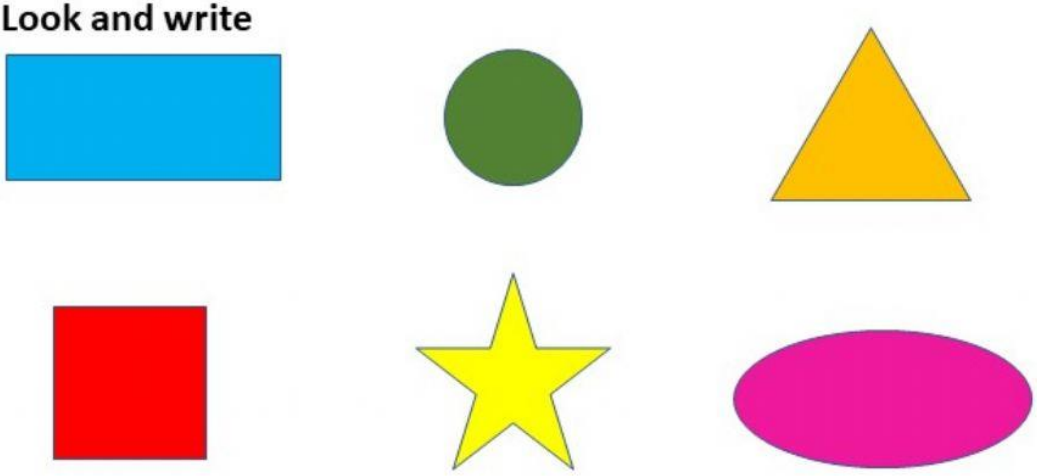

B. Count and write the answer

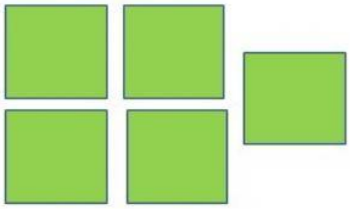

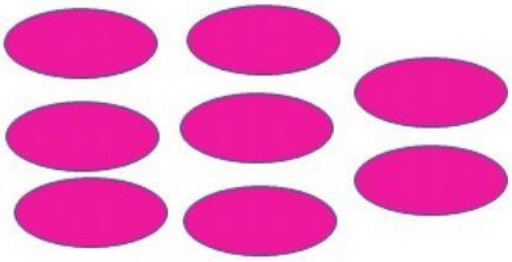

How many squares can you see?
->

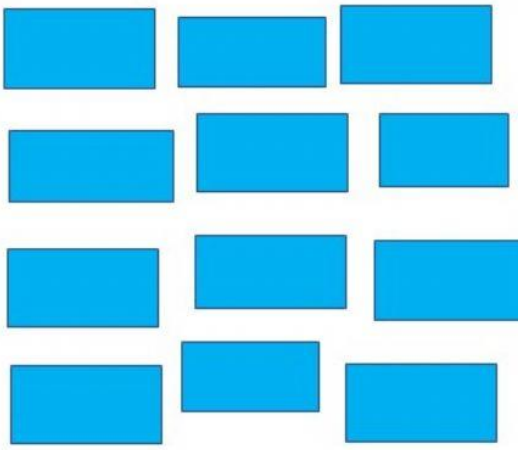

How many ovals can you see?
->

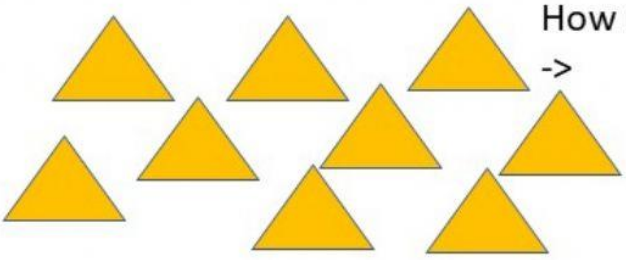

How many rectangles can you see?
->

How many triangles can you see?
->

LIVEWORKSHEETS