Mathematics – Grade1

More, fewer, as many as

Exercise 1.

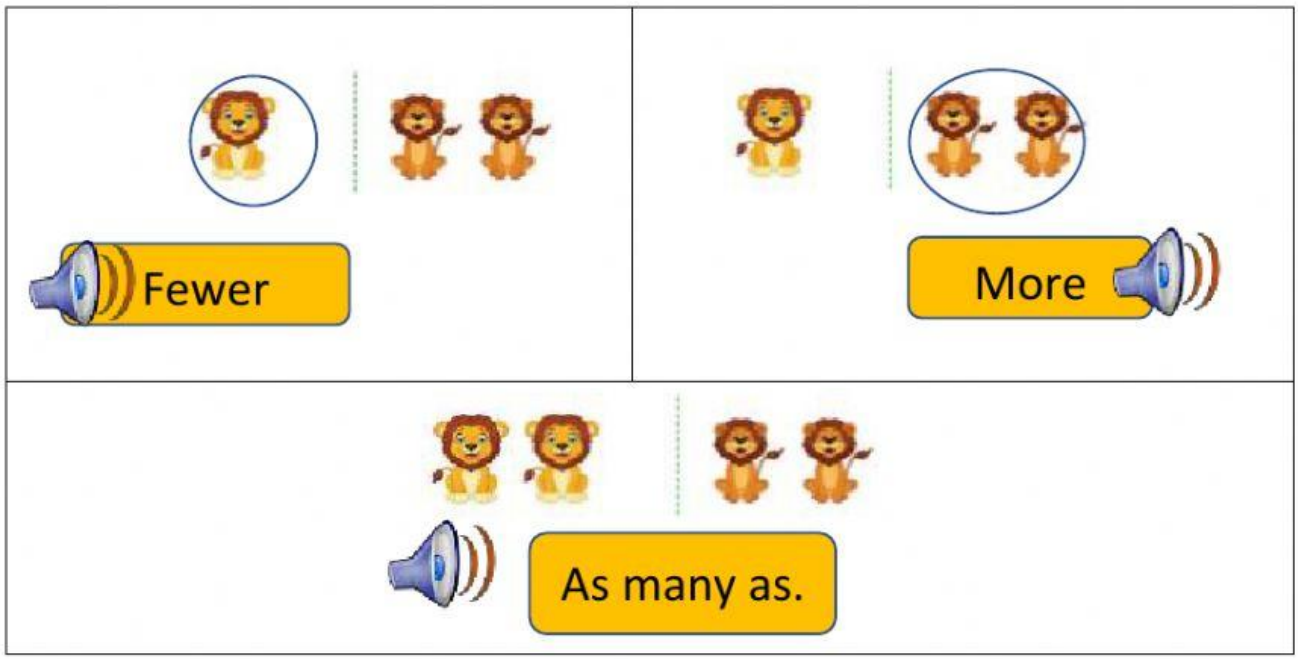

Listen and repeat

Exercise 2: Use "more or fewer" to compare

1.

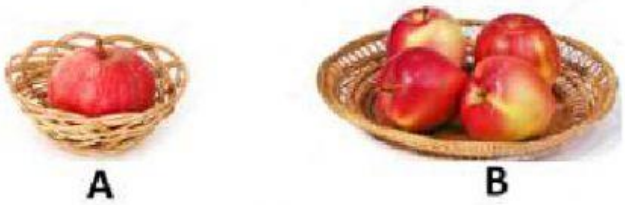

A B

2.

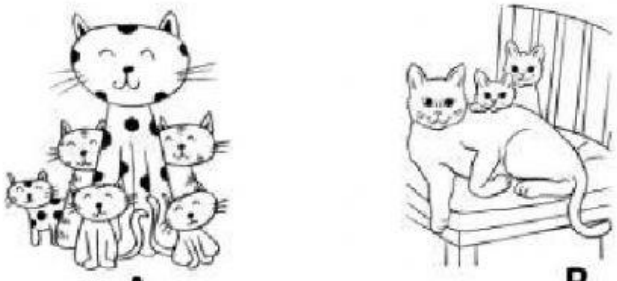

A B

LIVEWORKSHEETS

Exercise 3: Tick to choose the correct answer:

1. Which group has **more**?

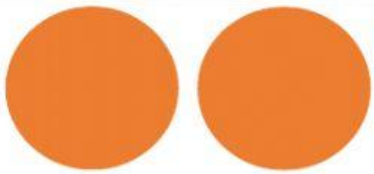 A	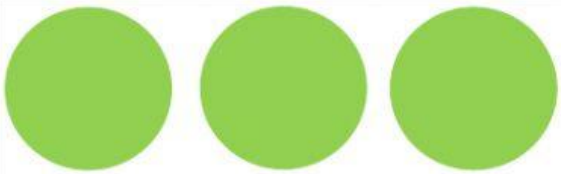 B

2. Which group has **fewer**?

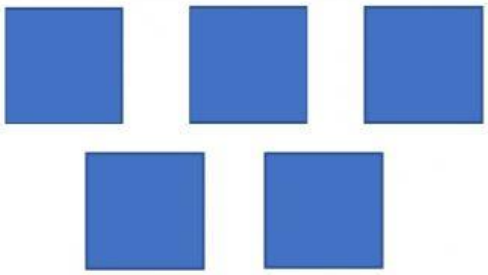 A	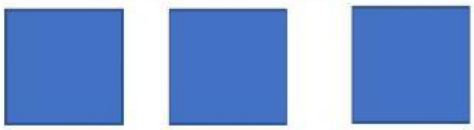 B

3. Which group has **fewer**?

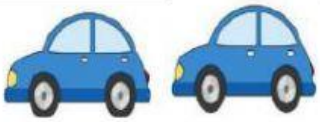 A	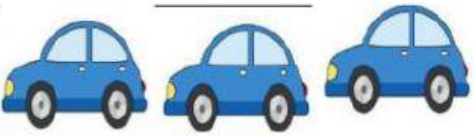 B

4. Which group has **more**?

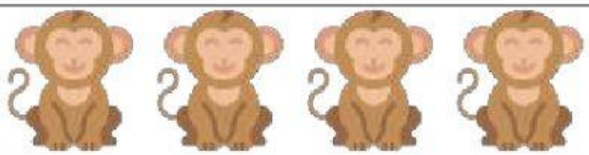 A	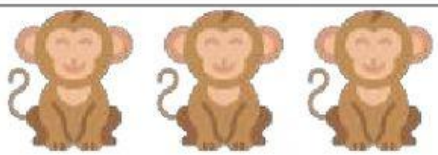 B

LIVEWORKSHEETS