Sarasas Witaed Ekkachai School
ASEAN Bilingual Programme
Kg3/__, Semester 1/2021
Subject: Math

Name: _____ Student No. _____

Count and select the correct answer below and drag in to the box.

1. 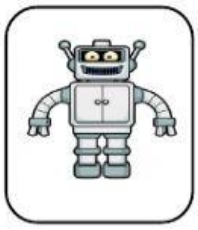 + 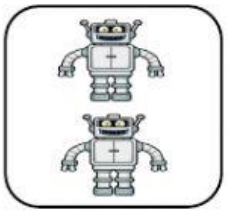 = ☐

2. 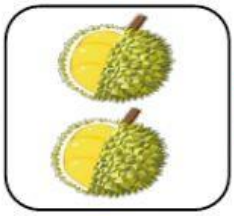 + 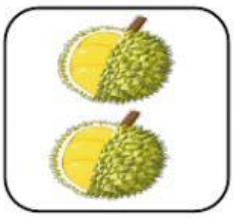 = ☐

3. 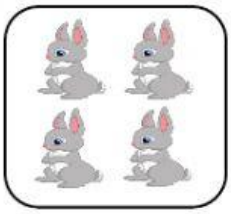 + 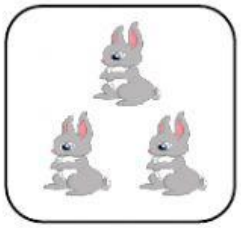 = ☐

4. 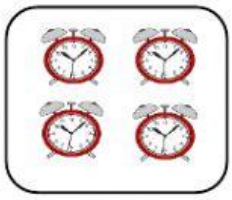 + 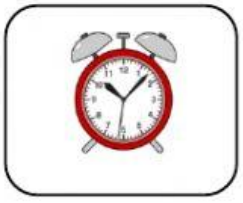 = ☐

5. 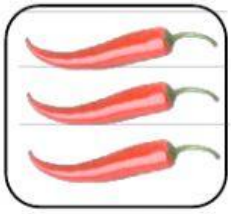 + 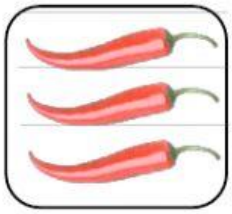 = ☐

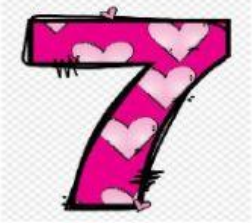 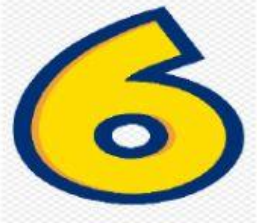 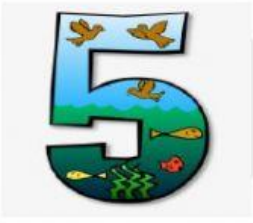 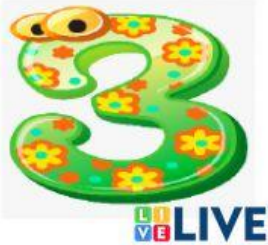 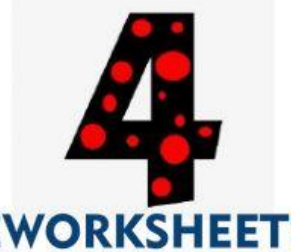

LIVEWORKSHEETS