Profesora Agripina
Profesora Consuelo

Guía Interactiva

Nombre:_____

1. Selecciona el nombre de la figura 3D y une con su red.

Nombre	Figura 3D	Red
	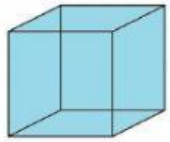	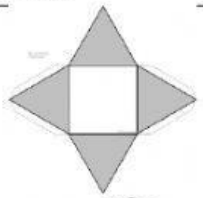
	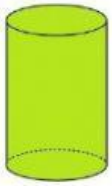	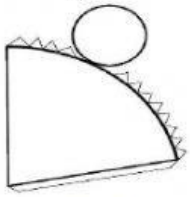
	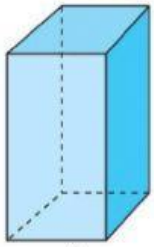	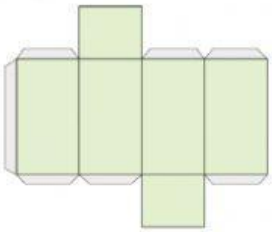
	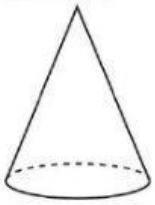	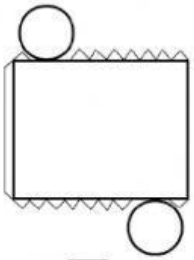
	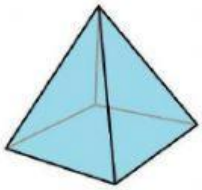	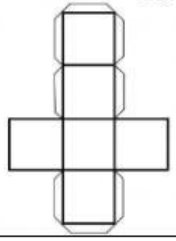

LIVEWORKSHEETS

Profesora Agripina
Profesora Consuelo

2. Arrastra las partes de la figura 3D según indica cada flecha.

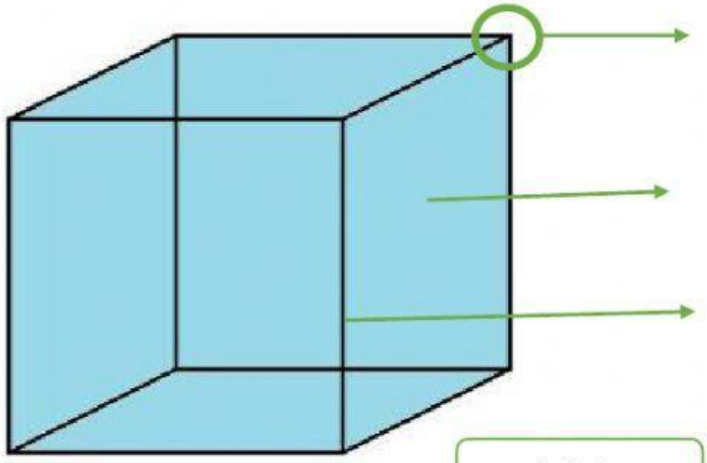

Arista | Vértice | Cara

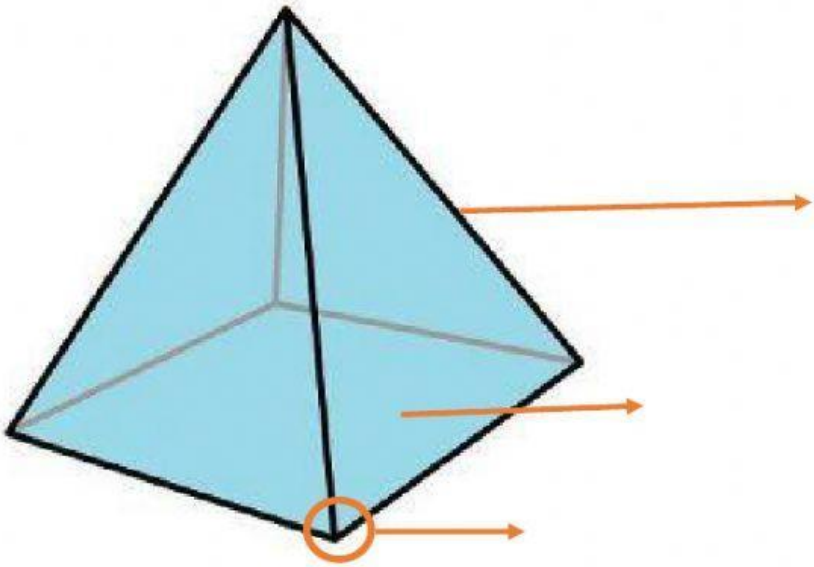

Arista | Vértice | Cara

LIVEWORKSHEETS

Profesora Agripina
Profesora Consuelo

3. Identifica si es un **poliedro** o es un **cuerpo redondo**.

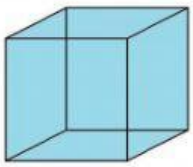	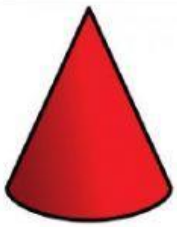	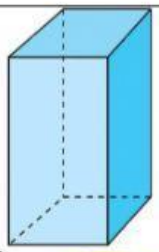
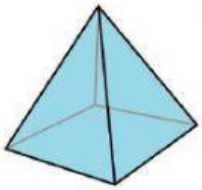	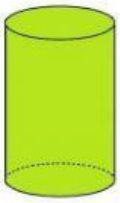	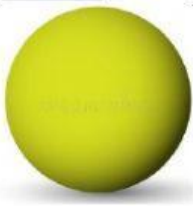
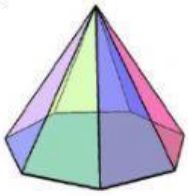	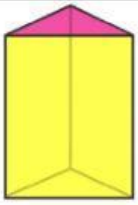	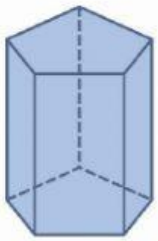

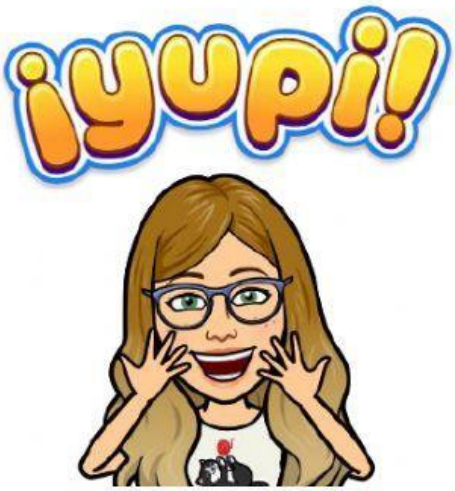

Bien hecho recuerda enviar tu guía al correo consuelogonzalez01@gmail.com

LIVEWORKSHEETS