(NM) T3W8 **RCYPS 2021** **Prompt: _____**

Name: _____ Date: _____

Count the money.

Match the money to the price tag.

$4.20

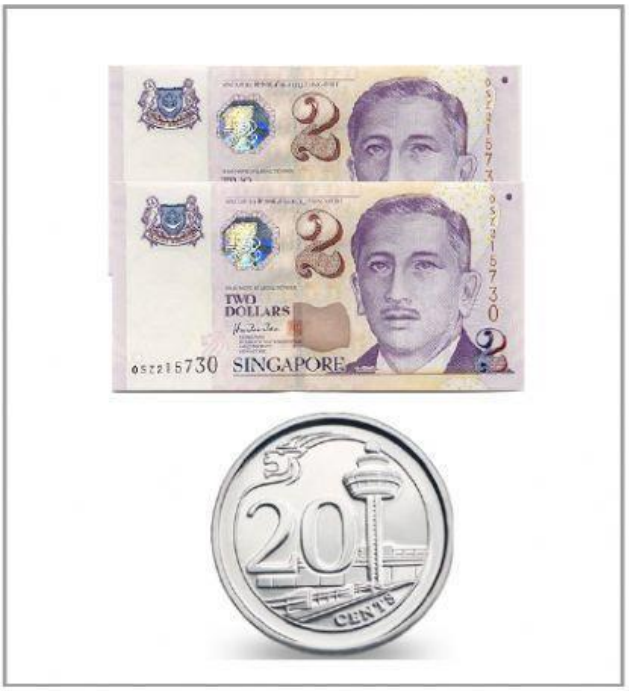

$7.10

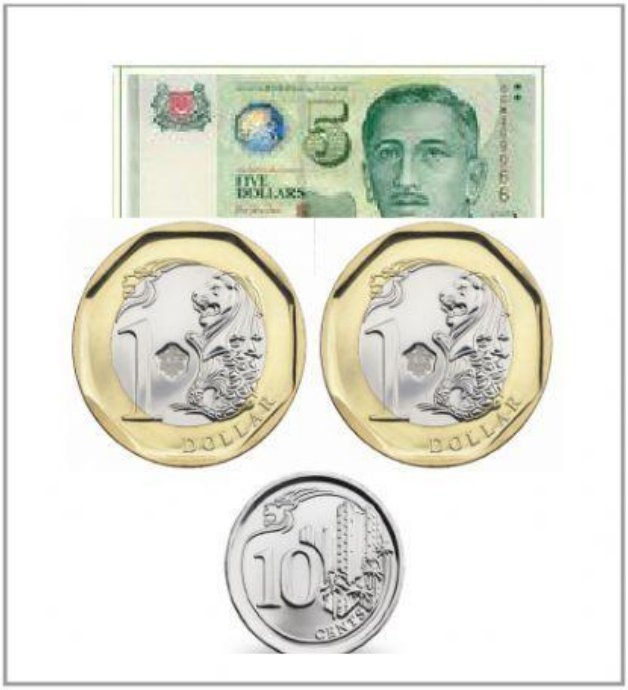

LIVEWORKSHEETS

Count the money.

Match the money to the price tag.

$25.00

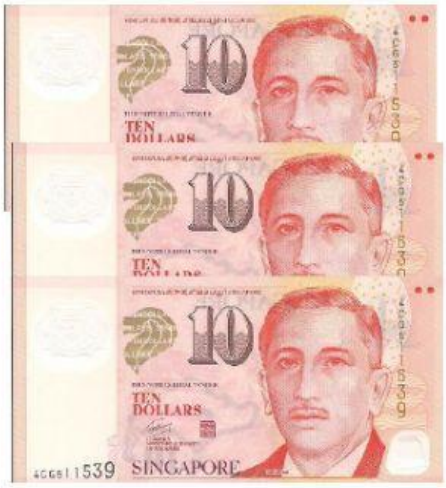

$30.00

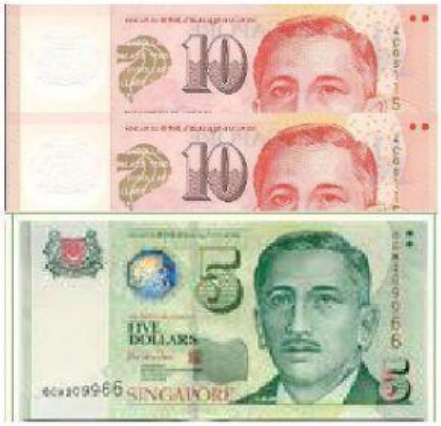

LIVEWORKSHEETS

Count the money.

Match the money to the price tag.

$40.00

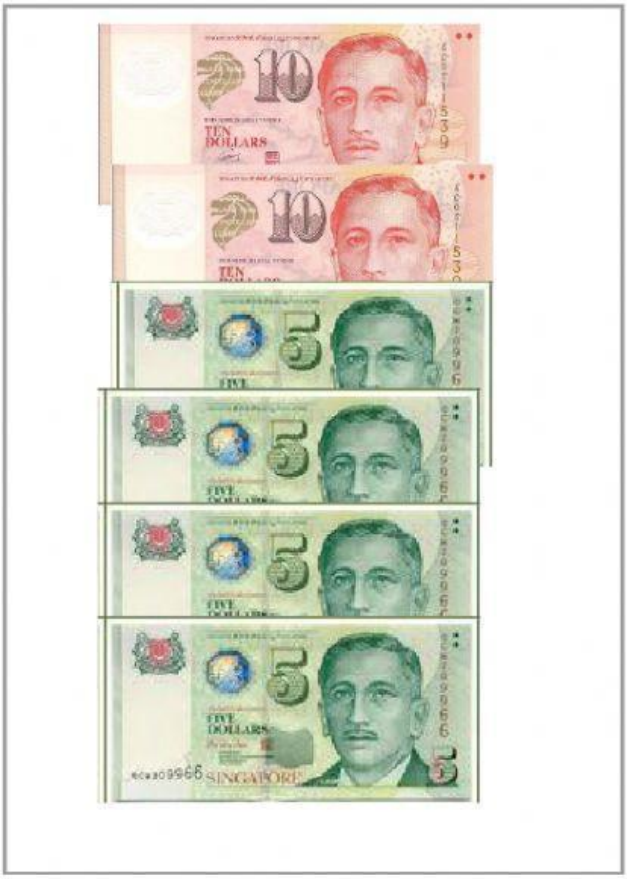

$50.00

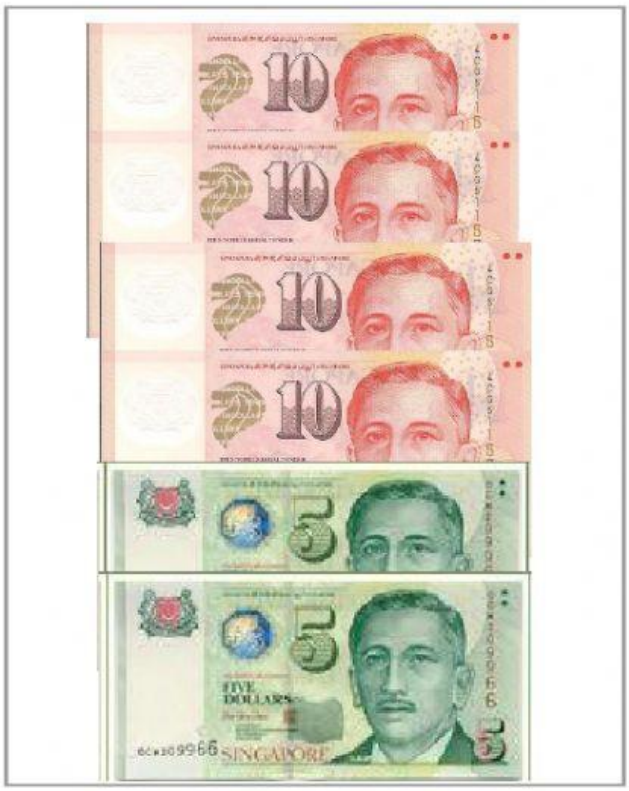

LIVEWORKSHEETS

Instructions:

1. **Count** the money
2. **Type** the amount.

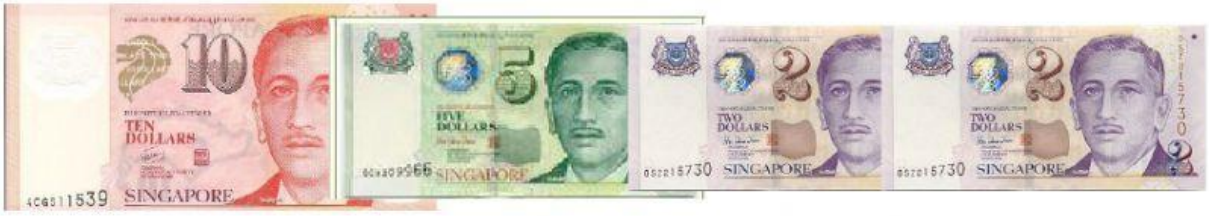

$_____

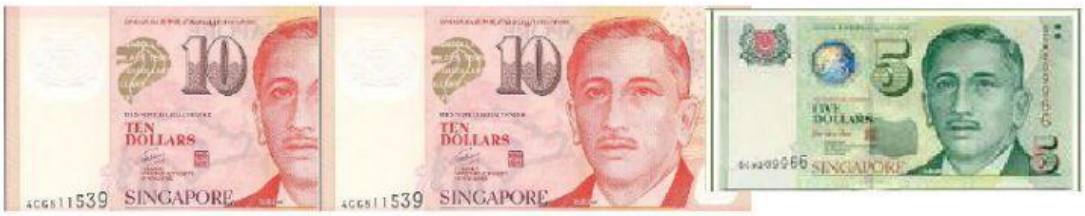

$_____

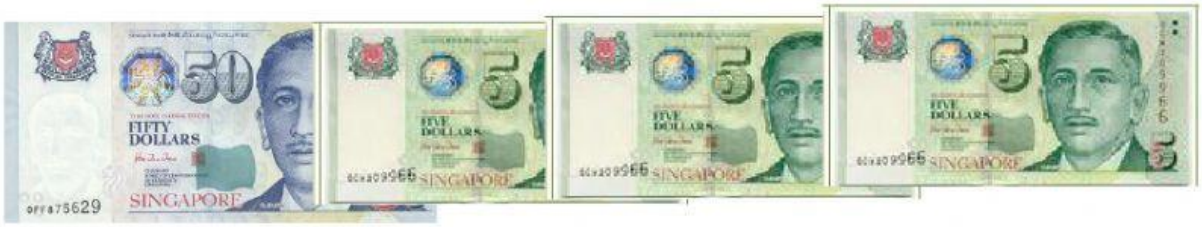

$_____

LIVEWORKSHEETS

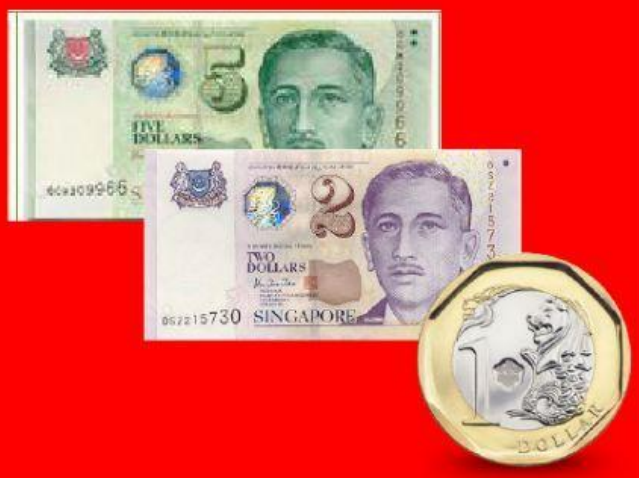

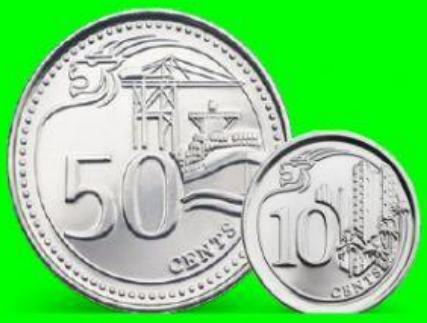

Instructions:

1. **Count** the money
2. **Type** the amount in the blanks provided.

$ _____ . _____

Total amount:

$ _____

LIVEWORKSHEETS

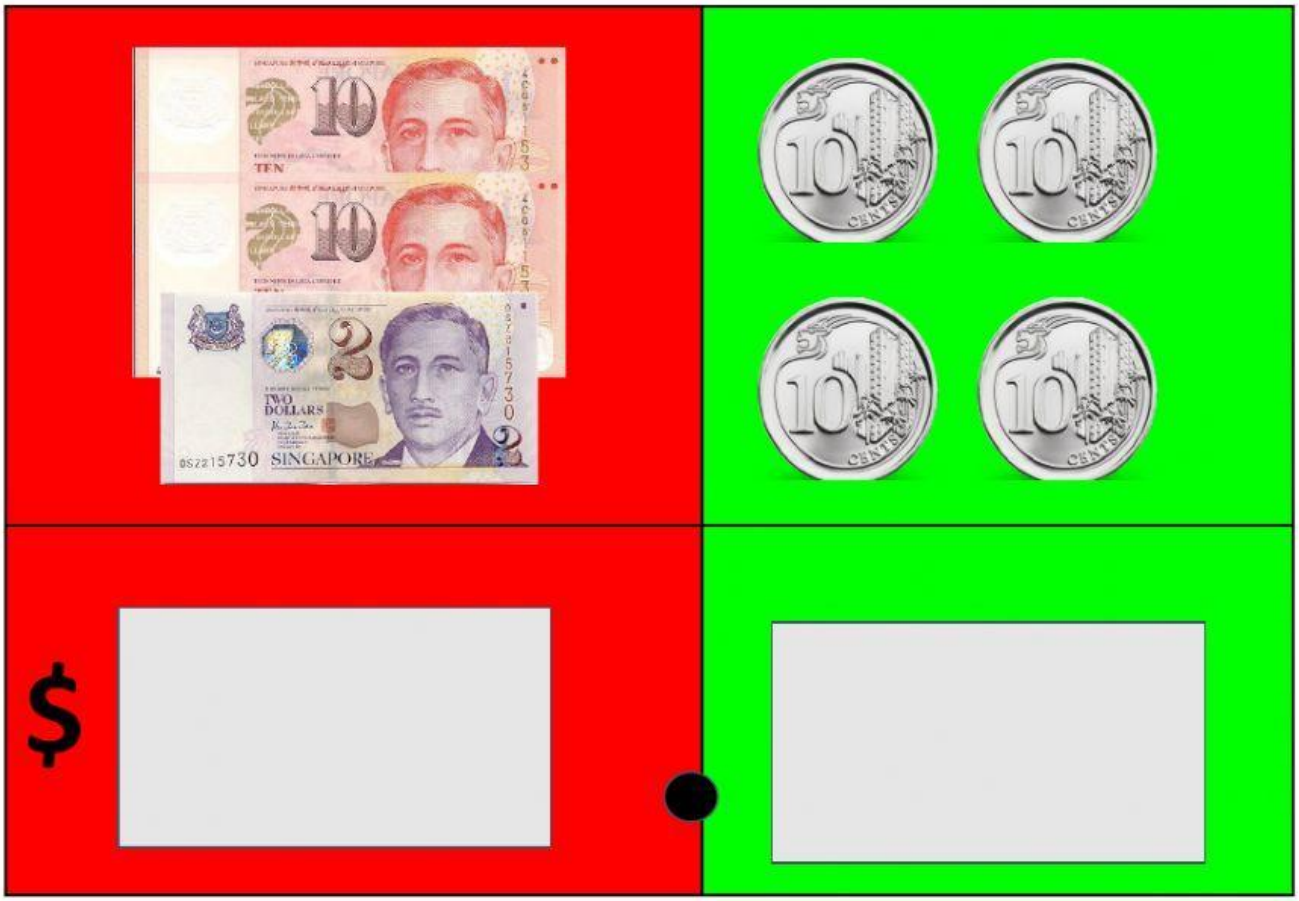

Instructions:

1. **Count** the money
2. **Type** the amount in the blanks provided.

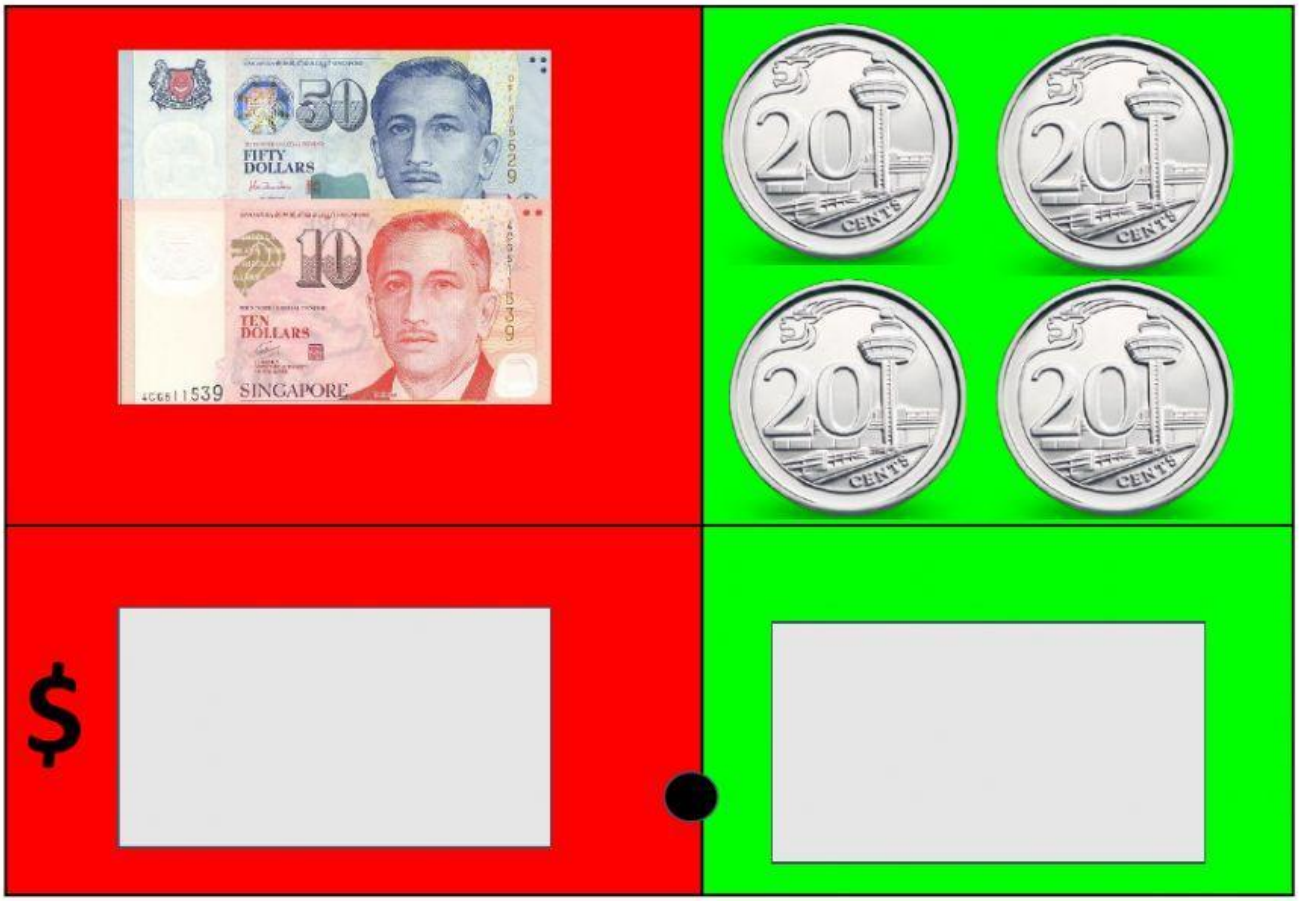

$ _____ . _____

Total amount:

$ _____

LIVEWORKSHEETS

Instructions:

1. **Count** the money
2. **Type** the amount in the blanks provided.

Total amount:

$ _____

LIVEWORKSHEETS