Equal Groups **Name: _____**

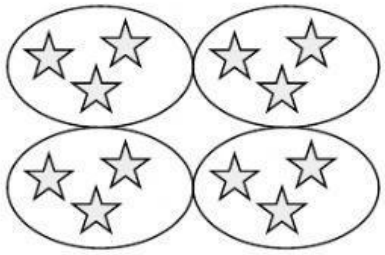	How many circles?	How many stars in each circle?
	4	3
	How many stars altogether? 4x3=12	

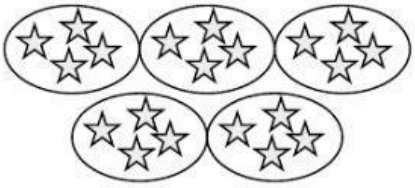	How many circles?	How many stars in each circle?
	How many stars altogether?	

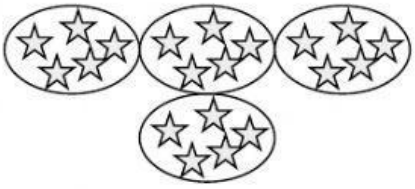	How many circles?	How many stars in each circle?
	How many stars altogether?	

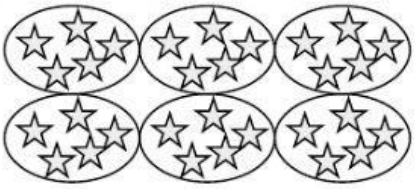	How many circles?	How many stars in each circle?
	How many stars altogether?	

LIVEWORKSHEETS

Arrays

	How many rows?	How many dots in each row?	How many dots altogether?
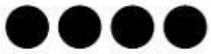	1	4	1x4=4

	How many rows?	How many dots in each row?	How many dots altogether?
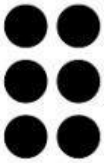			

	How many rows?	How many dots in each row?	How many dots altogether?
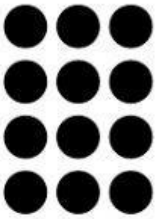			

	How many rows?	How many dots in each row?	How many dots altogether?
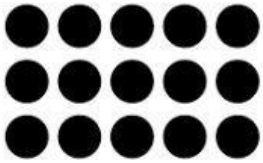			

	How many rows?	How many dots in each row?	How many dots altogether?
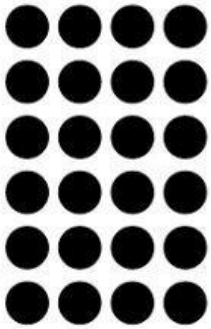			

LIVEWORKSHEETS