Fluency and Skills Practice

Describing Parts of a Whole with Fractions

Name: _____

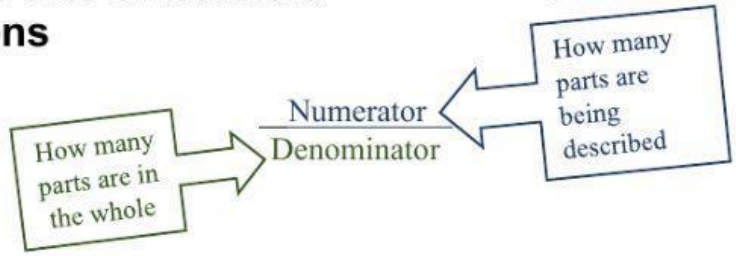

Write the fraction of the figure that is shaded.

Example:

1

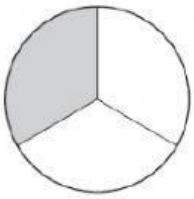

$\frac{1}{3}$

2

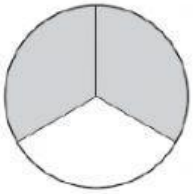

_____

3

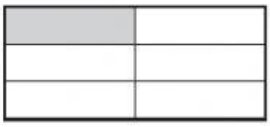

_____

4

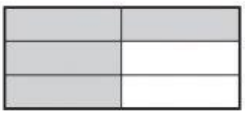

_____

5

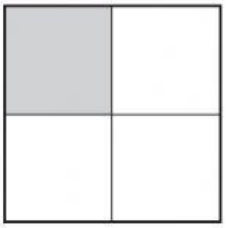

_____

6

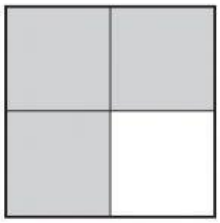

_____

7

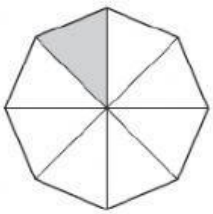

_____

8

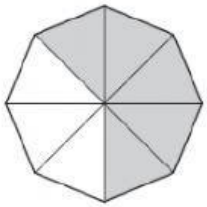

_____

LIVEWORKSHEETS