Applied Practice

Label the cups below; **empty, half full or full**.

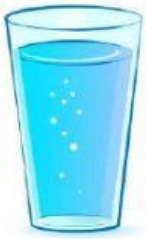	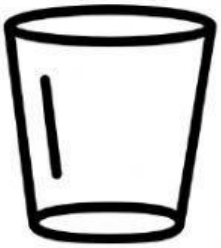	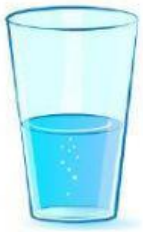

Identify which is heavier or lighter – read the questions **carefully**:

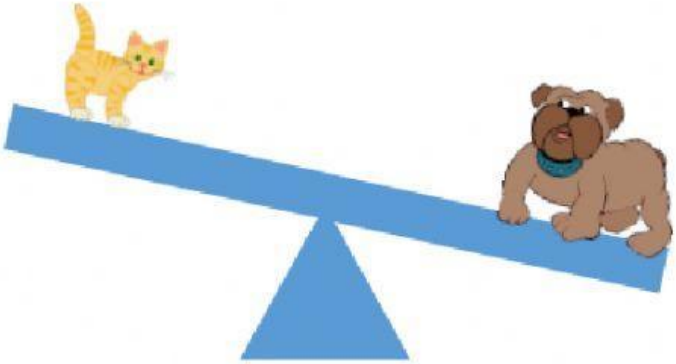

Who is heavier the dog or the cat?

Who is lighter the fox or the horse?

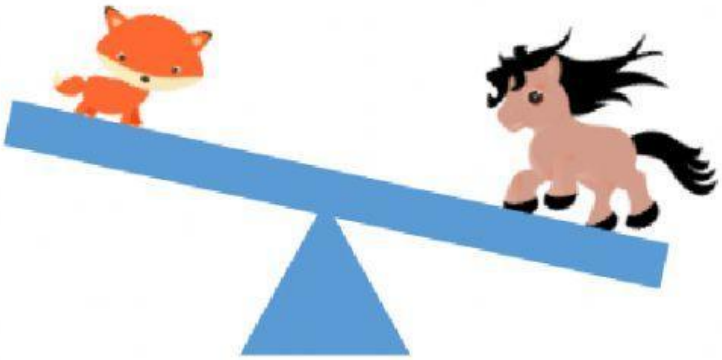

LIVEWORKSHEETS

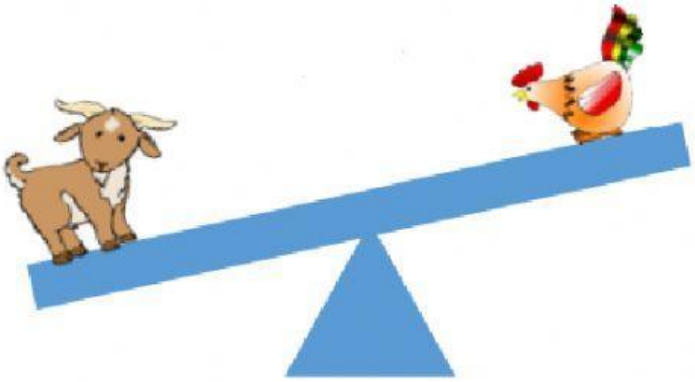

Who is heavier the chicken or the goat?

Identify the missing number below:

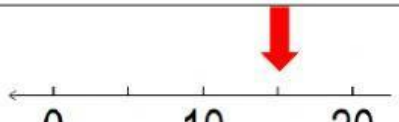	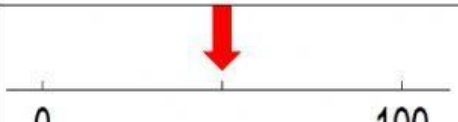	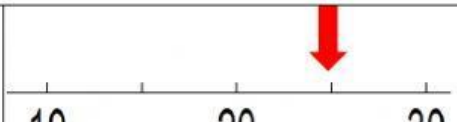

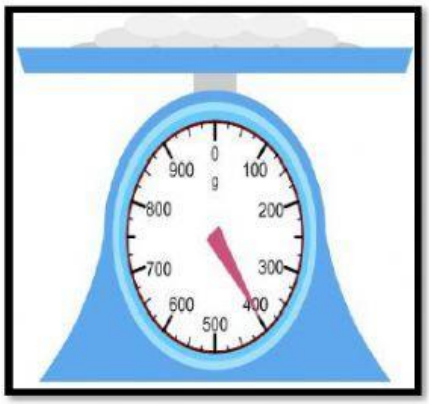

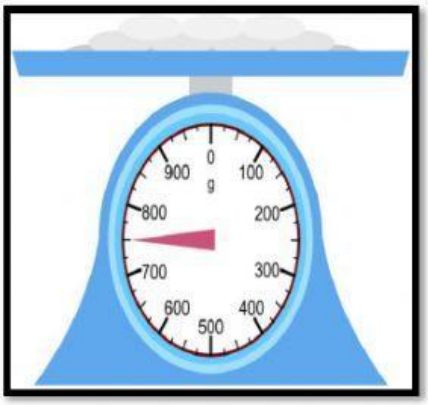

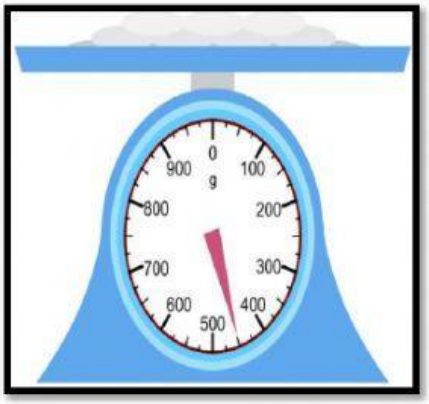

Put these scales in order from lightest to heaviest:

Lightest		Heaviest

LIVEWORKSHEETS