Name : _____

Chapter 2, 1st semester
Grade : 1
Subject : Mathematics

Chapter 2 **Number bonds.**

A. Count the pictures and complete the number bonds.

1.

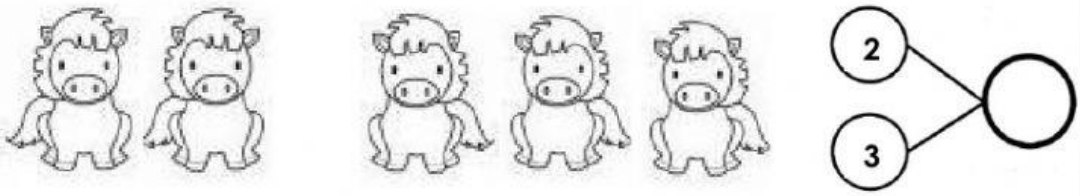

2.

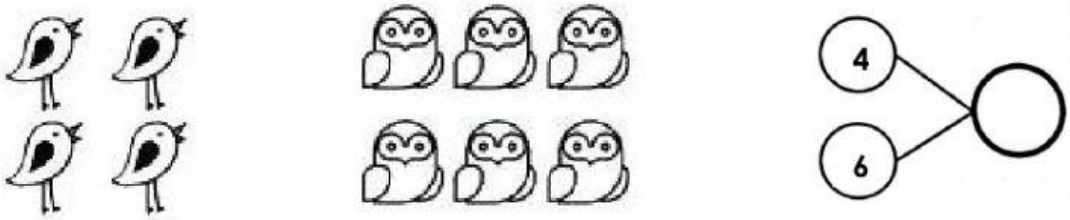

3.

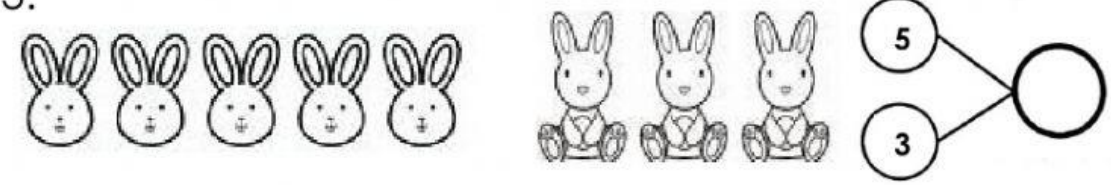

4.

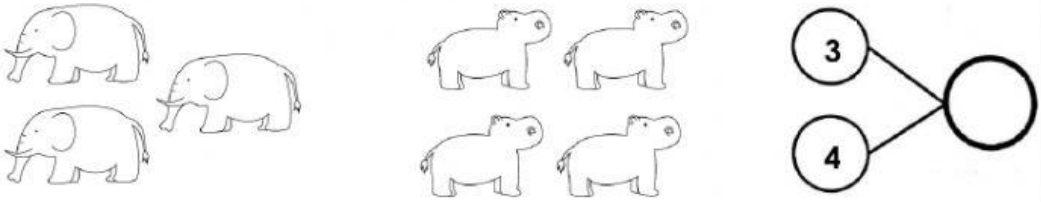

5.

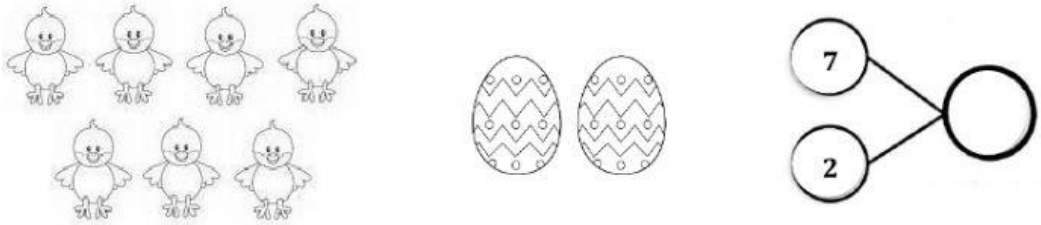

LIVEWORKSHEETS

B. Fill in the missing numbers to complete the number bonds.

1. 6, 0	2. 3, 4	3. 2, 7
4. 8, 1	5. 5, 5	6. 4, 6
7. 3, 8	8. 5, 5	9. 2, 7

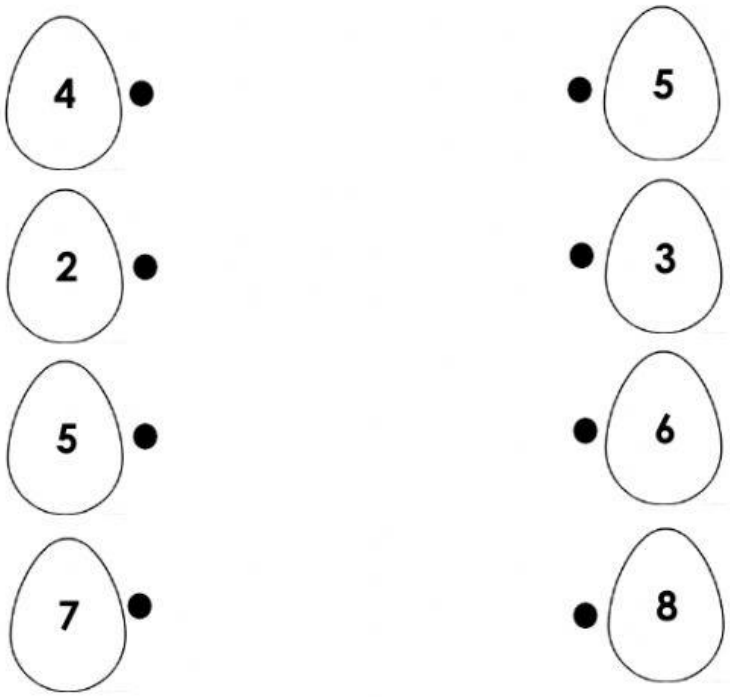

C. Match two numbers to make 10.

LIVEWORKSHEETS

Section E.

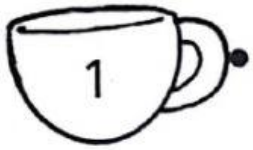

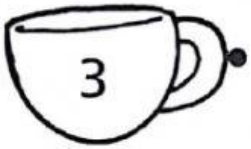

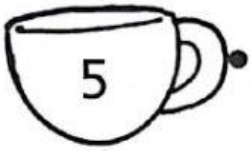

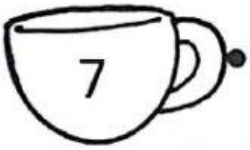

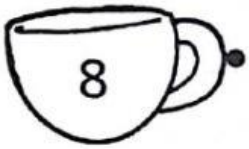

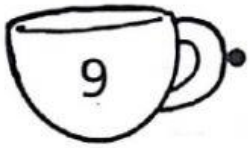

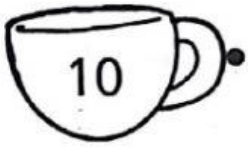

Match the correct set of numbers.

1 + 2

0 + 1

4 + 4

4 + 5

4 + 3

1 + 9

3 + 2

LIVEWORKSHEETS