Elige la respuesta correcta:

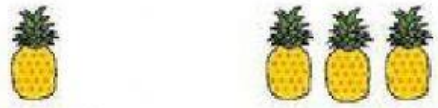

1 + 3 = 5 4 3

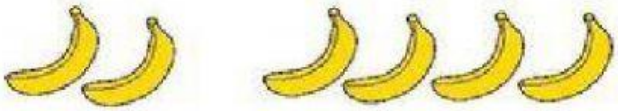

2 + 4 = 6 5 2

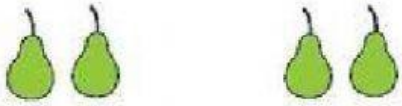

2 + 2 = 4 6 9

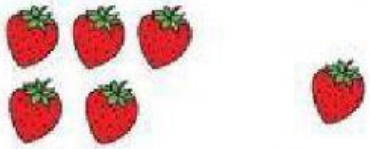

5 + 1 = 3 6 8

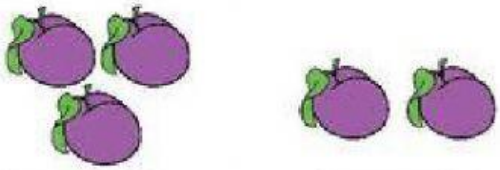

3 + 2 = 1 9 5

My Styles

LIVEWORKSHEETS