Worksheets for Bridge Course

Classes: III, IV, V | Subject: Math's

Medium: English | Topic: weight

Name: | School Name: Ps Jeevanguda

III. Work Sheet

1. Tick ✓ the heavier object:

a).

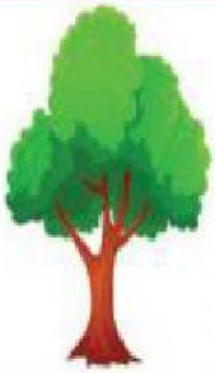

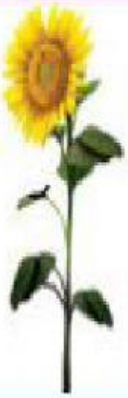

b).

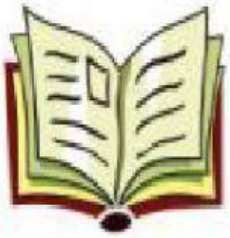

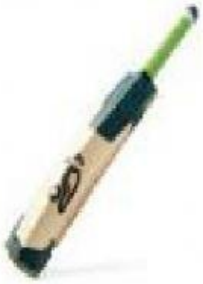

c).

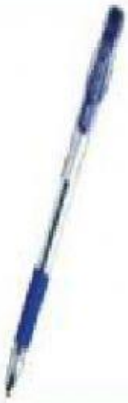

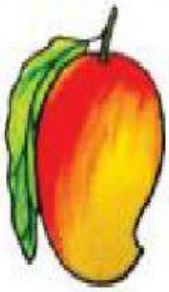

LIVEWORKSHEETS

2. Tick ✓ the object which is lighter

a).	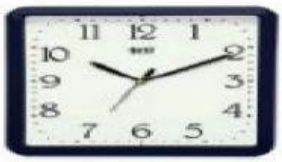	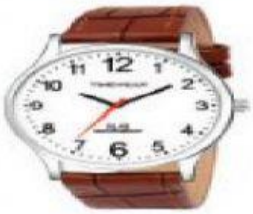
b).	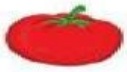	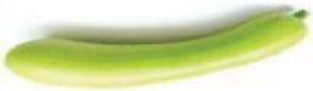
c).	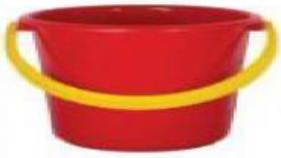	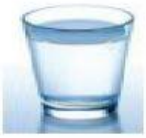

3. Give the rank to the given objects in the order of decreasing the weight.

a).	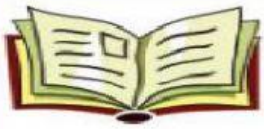	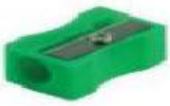	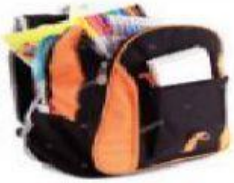
b).	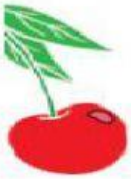	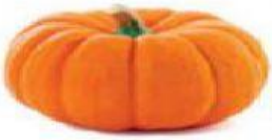	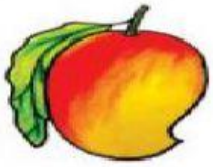
c).	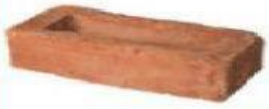	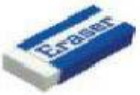	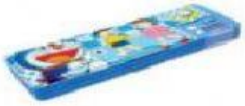

LIVEWORKSHEETS

4. Give the rank to the given objects in the order of increasing the weight.

a).	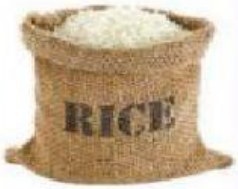	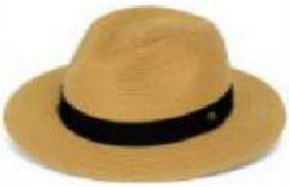	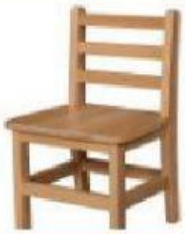
b).	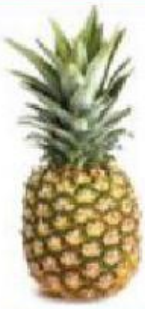	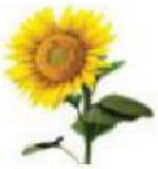	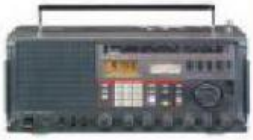
c).	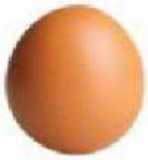	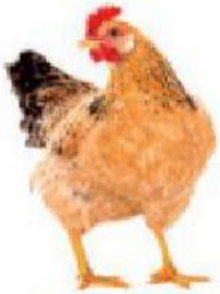	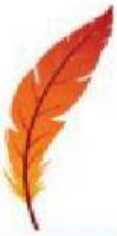

LIVEWORKSHEETS