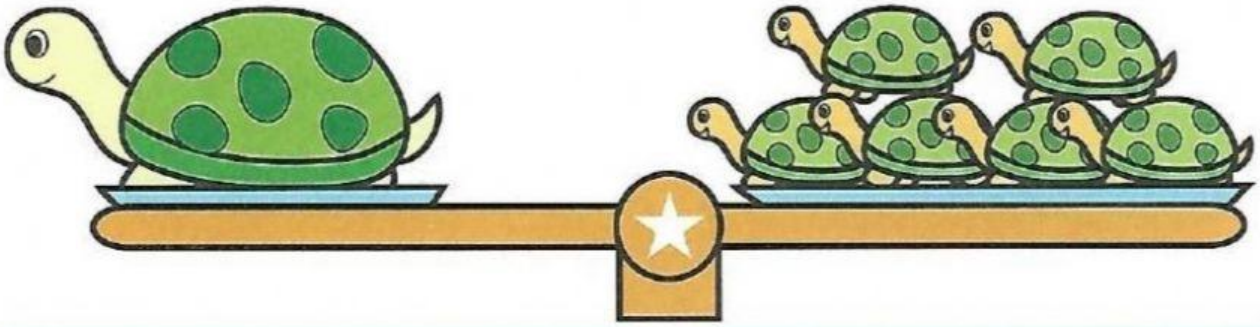

Study the picture below of turtles.

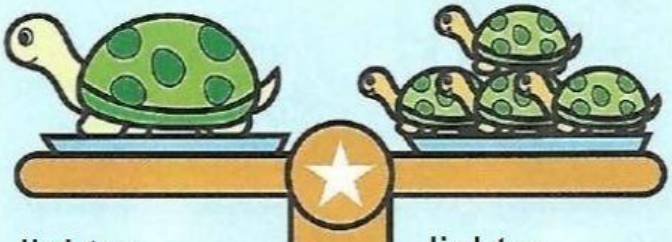

Then decide in the following pictures which is lighter, heavier or having the same weight.

lighter
heavier
same weight

lighter
heavier
same weight

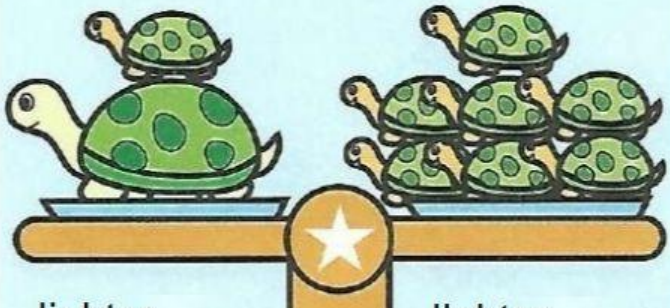

lighter
heavier
same weight

lighter
heavier
same weight

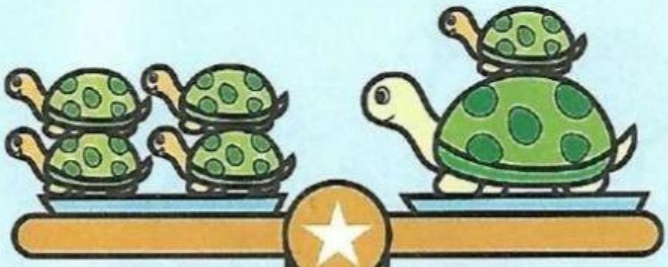

lighter
heavier
same weight

lighter
heavier
same weight

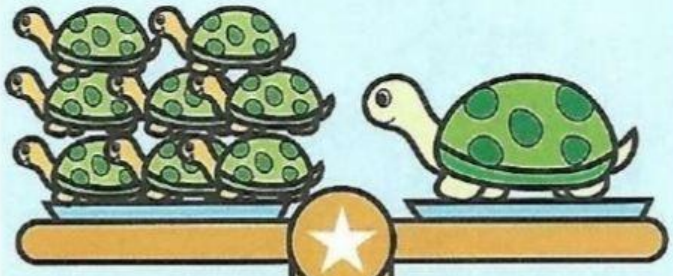

lighter
heavier
same weight

lighter
heavier
same weight

LIVEWORKSHEETS