April 27, Exit Slip

1. Complete the frequency chart showing data of favorite sport.

Favorite Sport	Frequency	Number of votes
Baseball	𝍸 𝍸 III	
Basketball	𝍸 𝍸	
Tennis	𝍸	
Hockey	III	
Hand ball	II	

How many people voted for their favorite sport

_____

2.

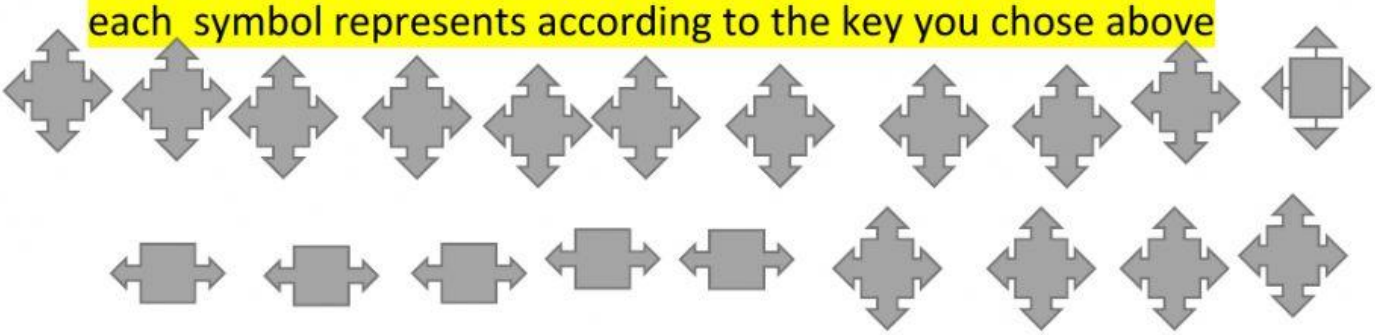

Complete the Picture Graph using the data in Q #1.

Drag the correct number you will choose for your key .

5 10 2 1

(Full Key) = _____ (Half Key) = _____

LIVEWORKSHEETS

Drag the symbols to match with frequency. Remember what each symbol represents according to the key you chose above

Favorite Sport	Frequency	Number of votes
Baseball	𝍸 𝍸 |||	_____ _____ _____ _____ _____ _____ _____
Basketball	𝍸 𝍸	_____ _____ _____ _____ _____
Tennis	𝍸	_____ _____ _____

LIVEWORKSHEETS

Hockey	|||	_____ _____
Hand ball	||	_____

LIVEWORKSHEETS