Name: _____

Grade: _____

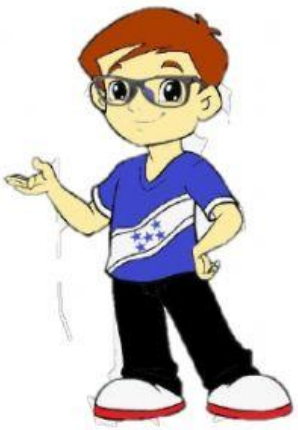

Instructions: Select the correct name for each triangle based on the sides.

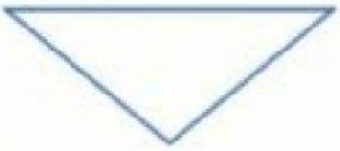

1. _____

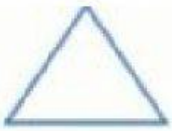

2. _____

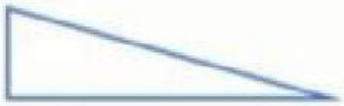

3. _____

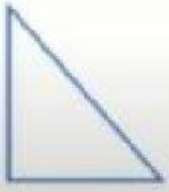

4. _____

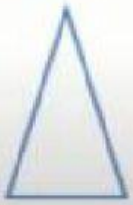

5. _____

LIVEWORKSHEETS

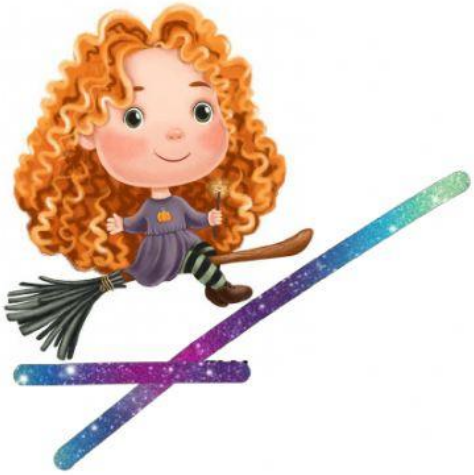

Instructions: Match the triangles with their corresponding name based on their angles.

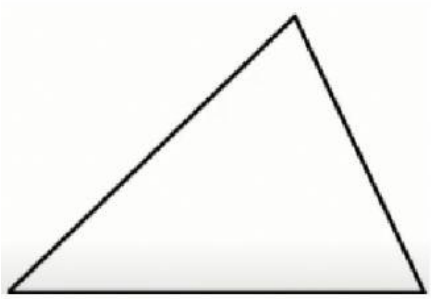

- Right Triangle

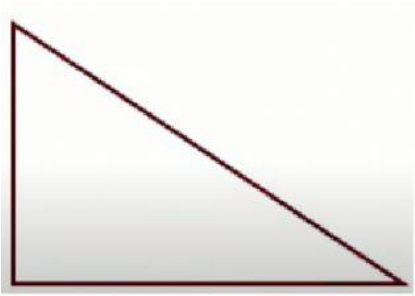

- Obtuse Triangle

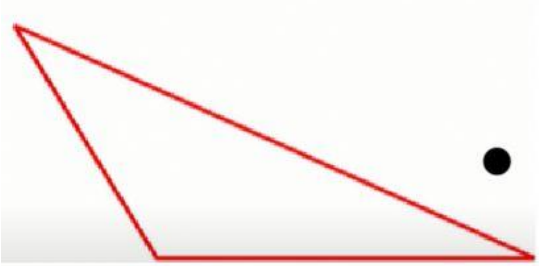

- Acute Triangle

LIVEWORKSHEETS