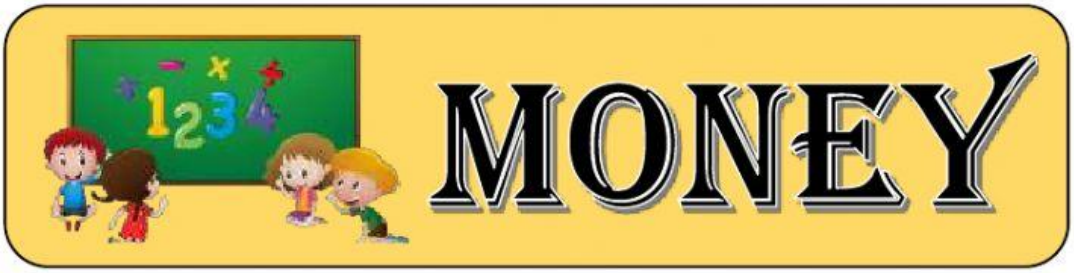

How much coin is there?

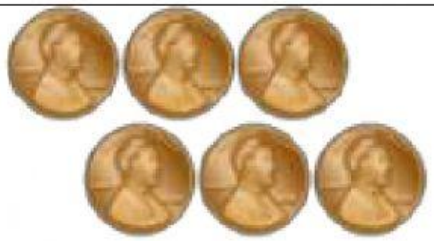 ¢	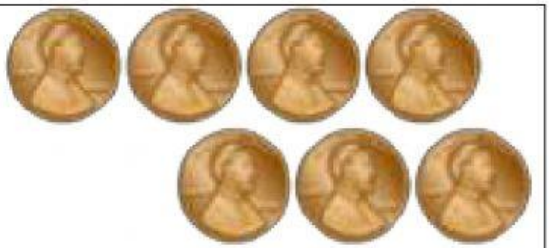 ¢
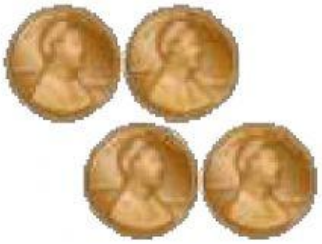 ¢	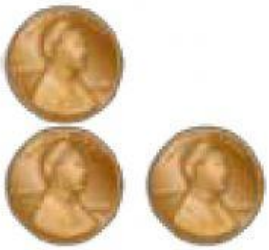 ¢
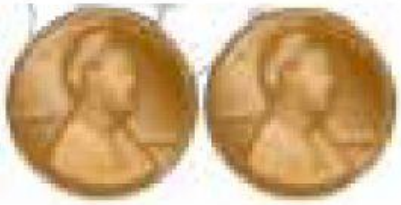 ¢	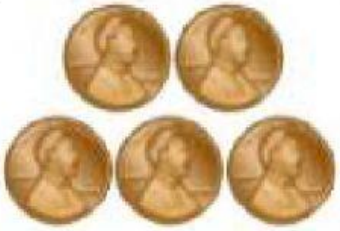 ¢

LIVEWORKSHEETS

Write (yes) on the group of coins that have more values.

1

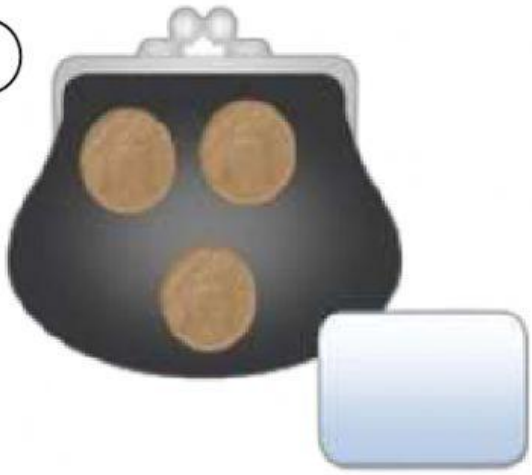

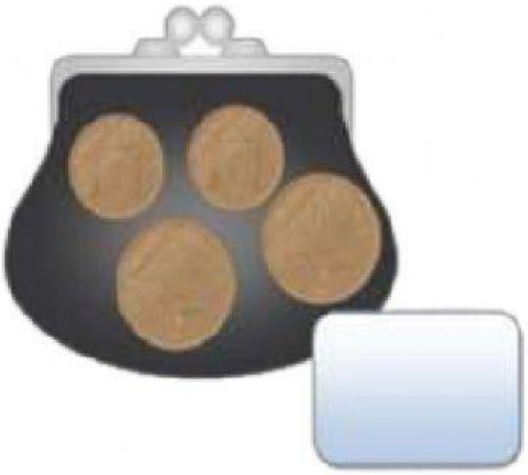

2

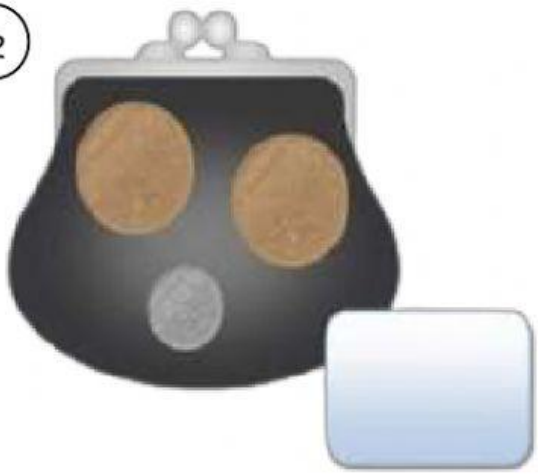

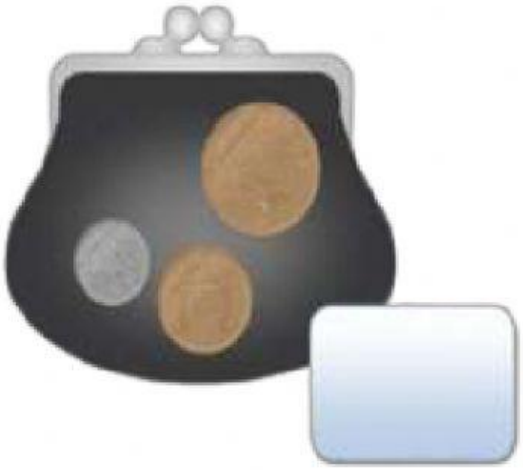

3

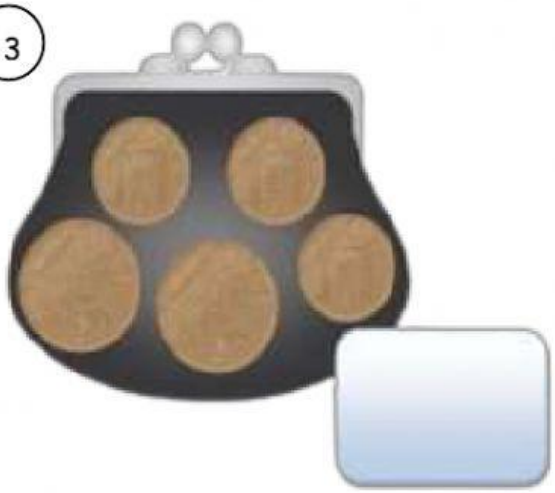

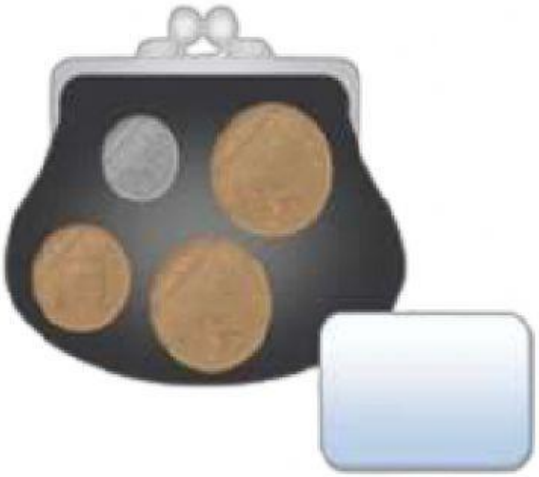

LIVEWORKSHEETS