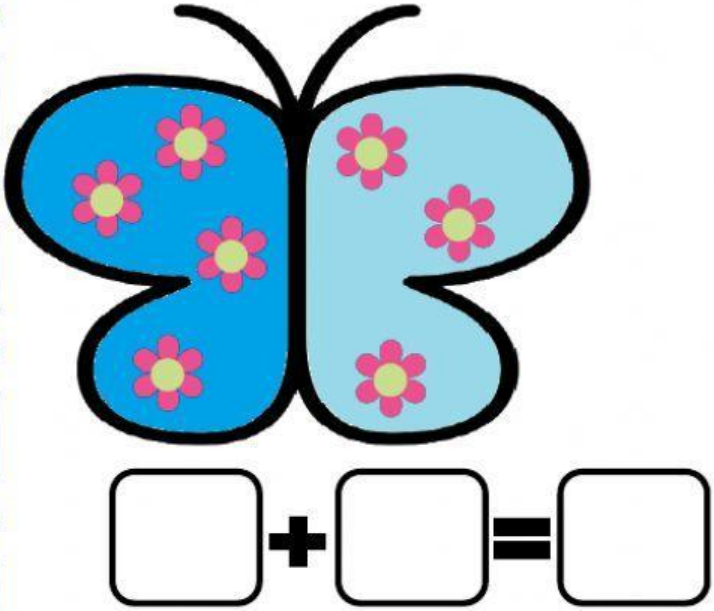

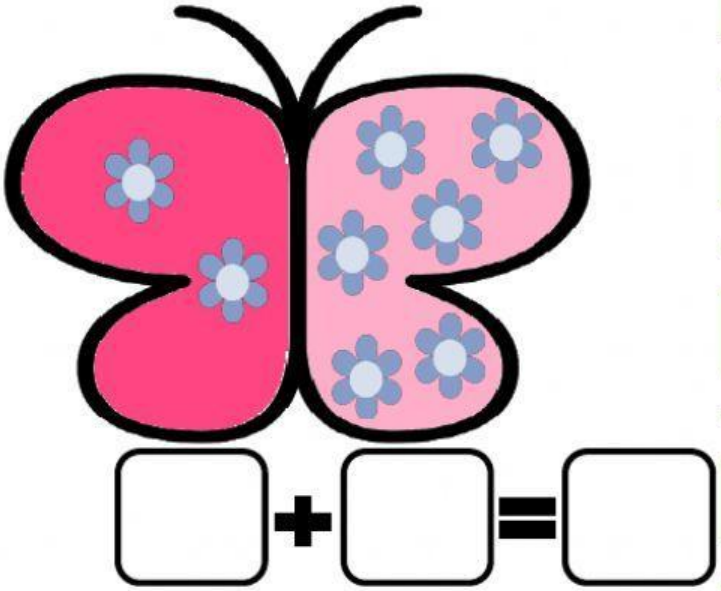

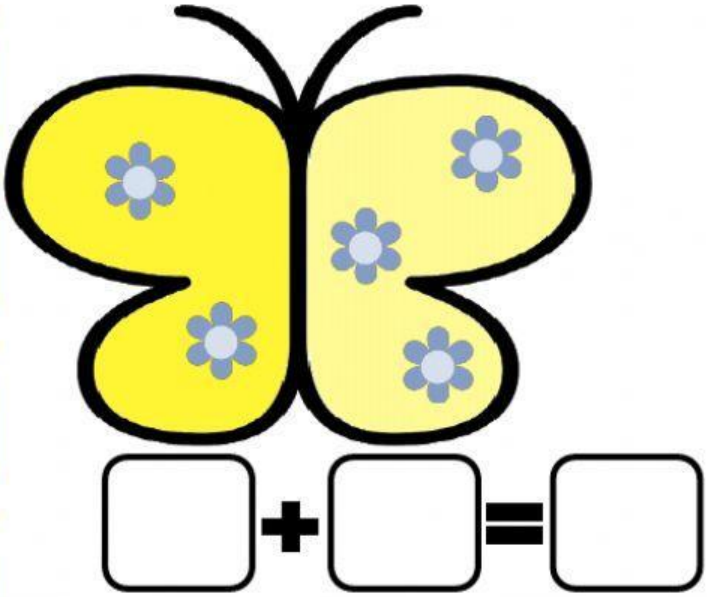

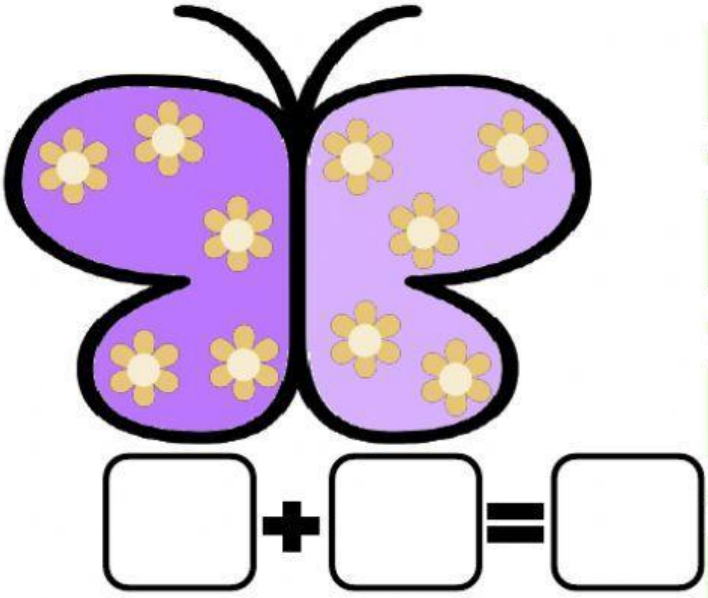

ORGANIZE AS ADIÇÕES ARRASTANDO OS NÚMEROS DE ACORDO COM A QUANTIDADE DE FLORES NAS BORBOLETAS.

5 8 2 10 7 2

4 6 3 5 3 5

LIVEWORKSHEETS