Clasificá los triángulos por sus lados *y* ángulos (Ej: isósceles, obtusángulo).

1a. 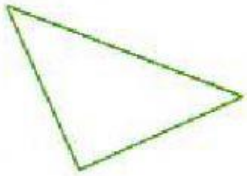	1b. 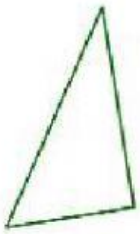
2a. 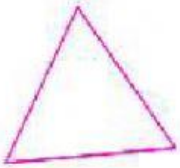	2b. 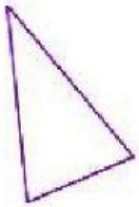
3a. 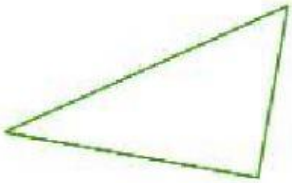	3b. 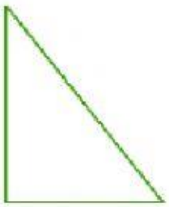
4a. 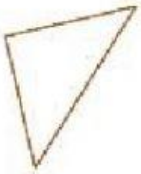	4b. 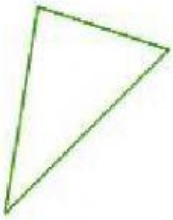

LIVEWORKSHEETS

LIVEWORKSHEETS