Name:

Penny and Nickel Count

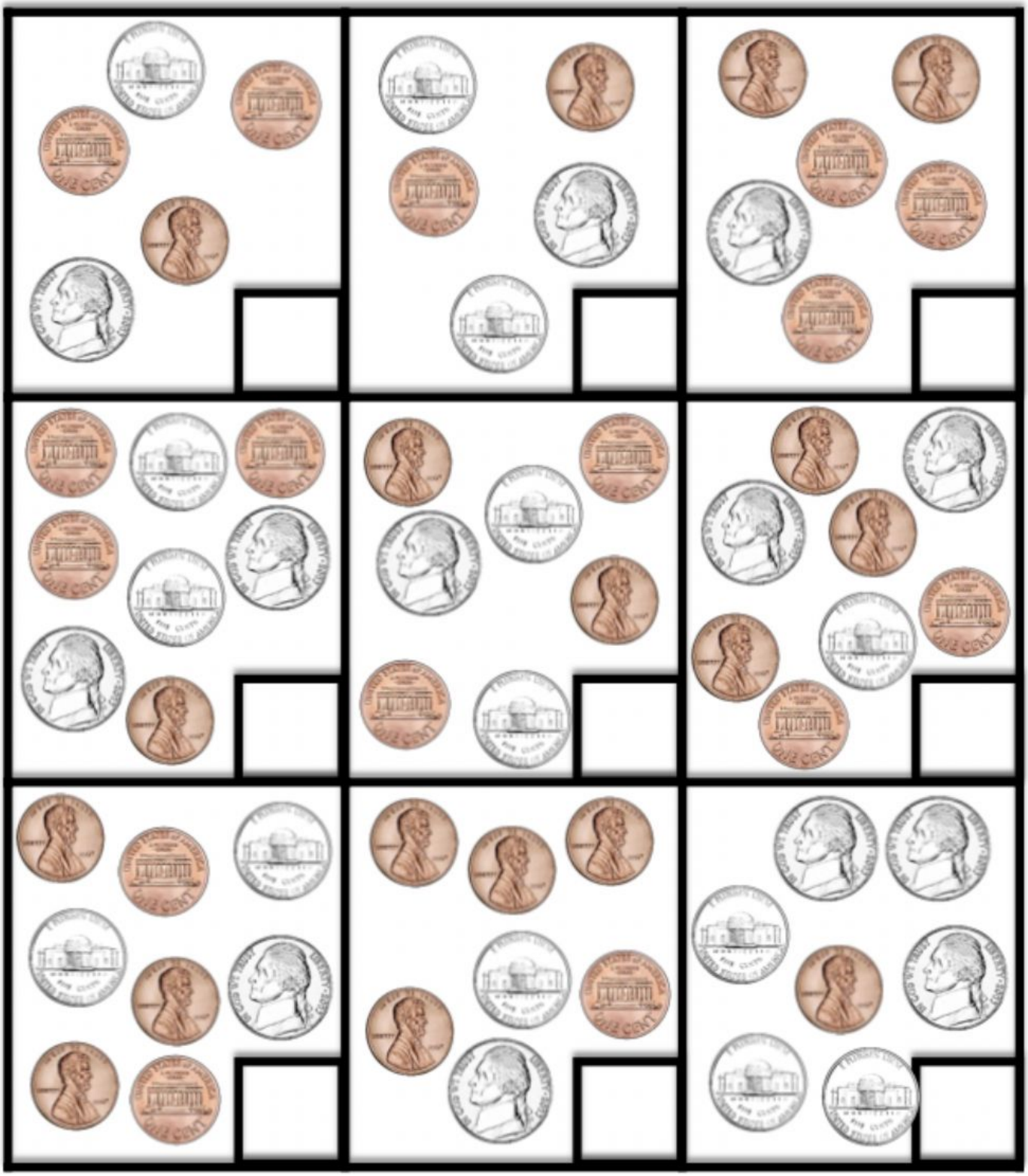

Find the value of the coins.