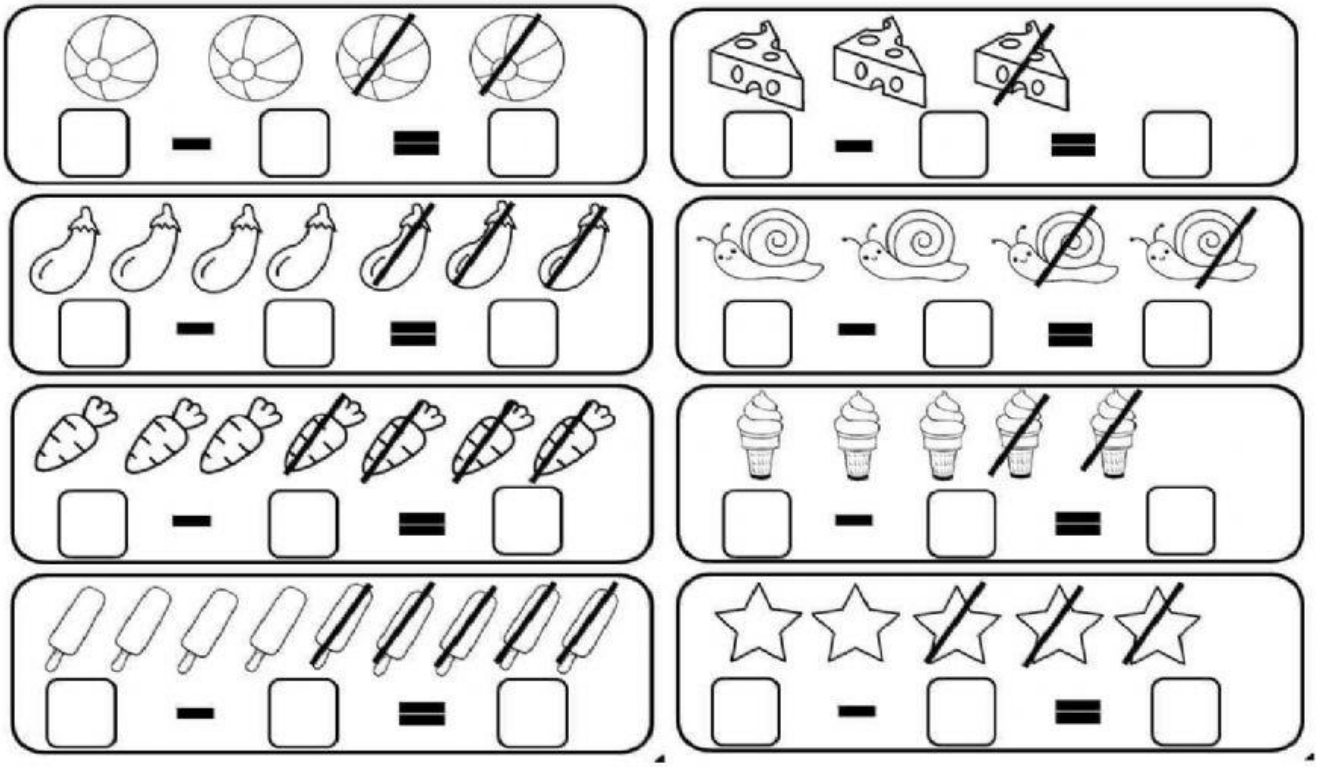

Arahan: Kira dan tuliskan jawapannya.

LIVEWORKSHEETS

LIVEWORKSHEETS