Comparing Fractions Check-in

Compare the shaded areas and tick the larger value.

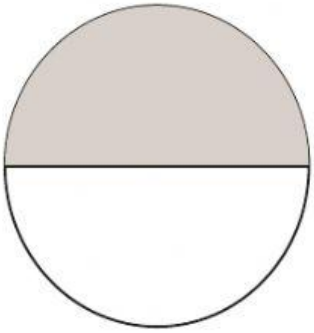

$\frac{1}{2}$

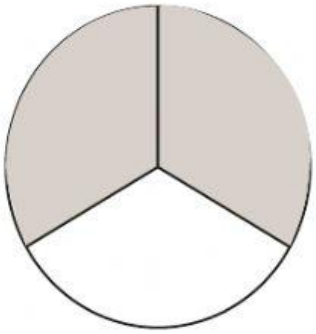

$\frac{1}{3}$

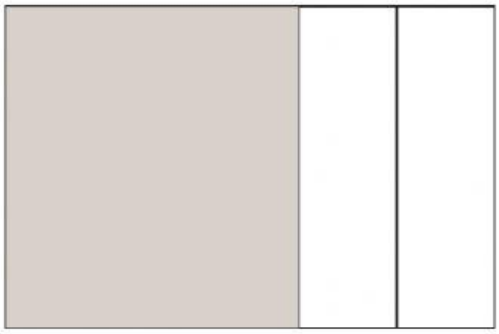

$\frac{3}{5}$

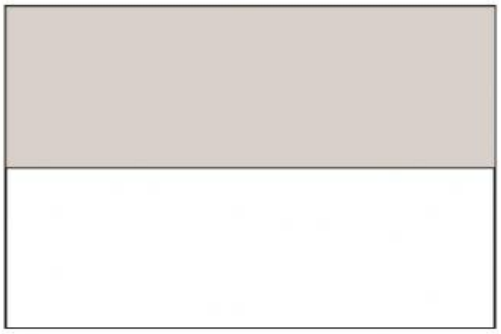

$\frac{1}{2}$

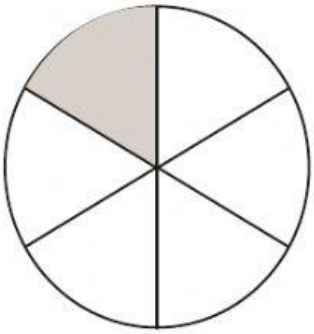

$\frac{1}{6}$

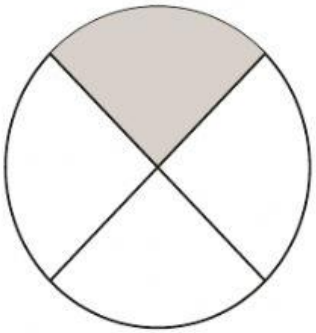

$\frac{1}{4}$

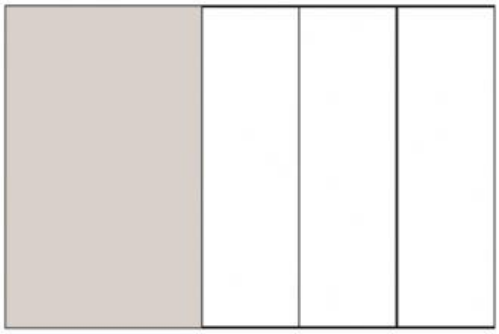

$\frac{2}{5}$

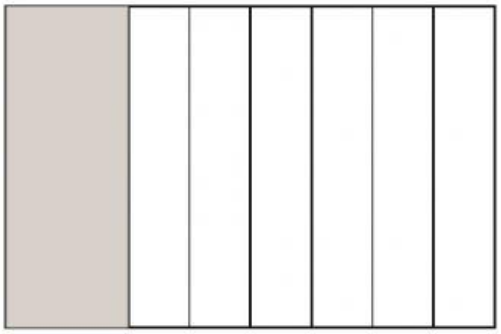

$\frac{2}{8}$

LIVEWORKSHEETS