Which Objects Have Capacity?

Capacity is the amount that a container will hold.

Which of these objects have capacity? Write YES or NO

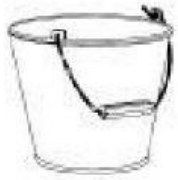 bucket	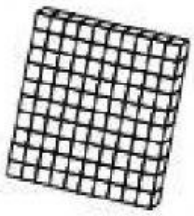 MAB hundreds block	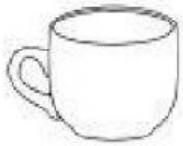 cup
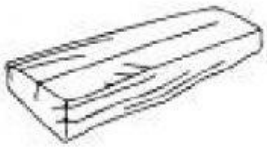 piece of wood	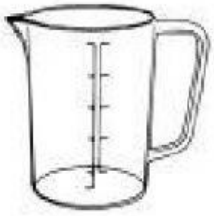 jug	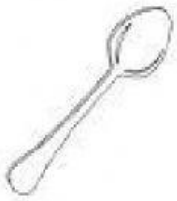 spoon
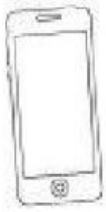 phone	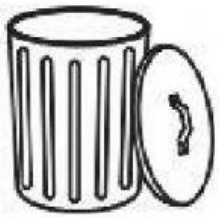 trash can	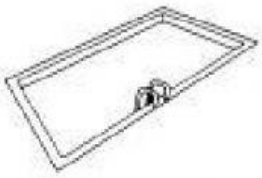 swimming pool

LIVEWORKSHEETS