ESCOLA ESTADUAL DE ENSINO FUNDAMENTAL CÂNDIDO GENRO

ATIVIDADE PROGRAMADA PARA ALUNOS DO SAEE

PROFESSOR(A): Alessandra Minussi

ALUNO(A):

ANO:

1)

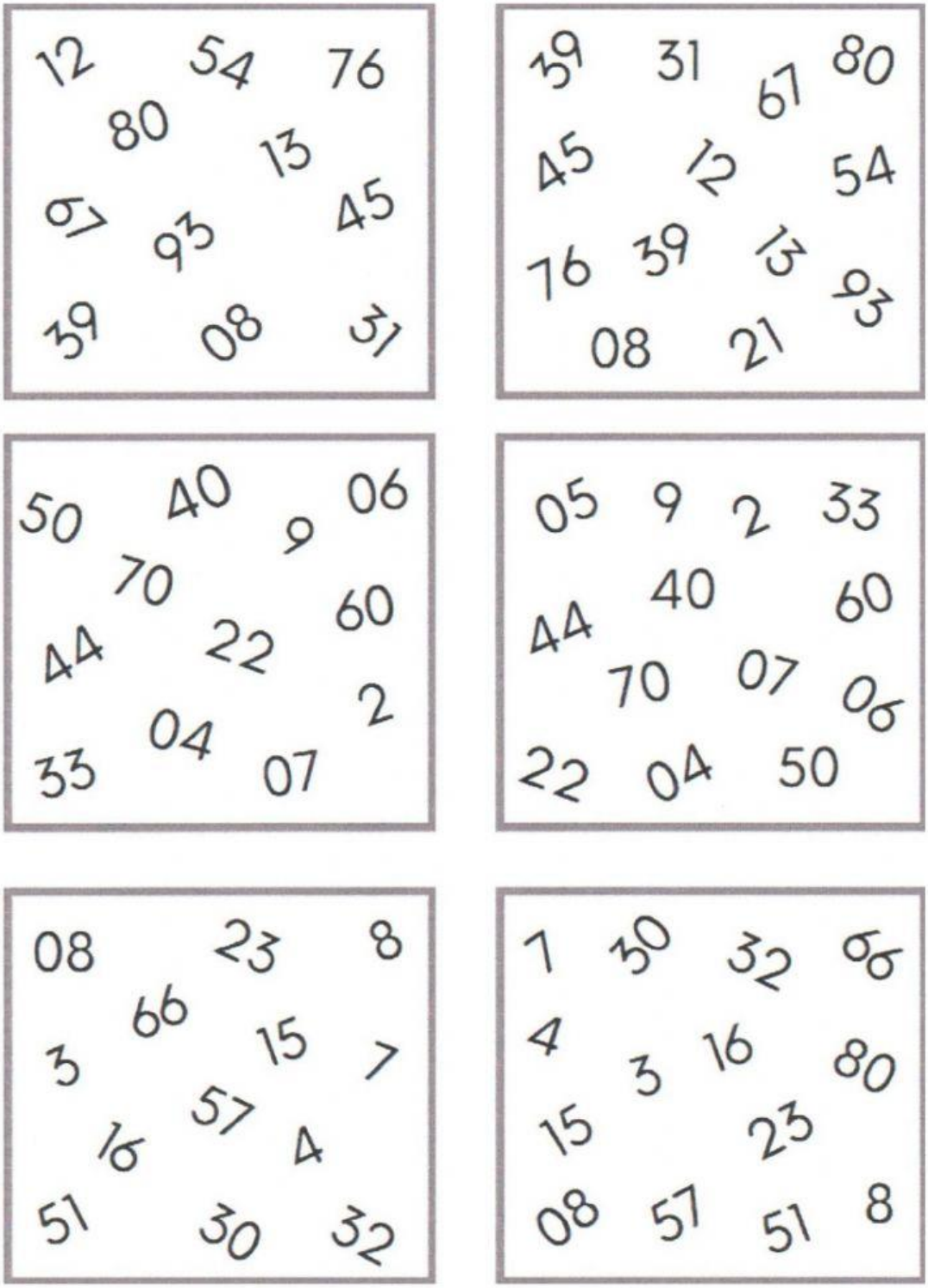

O quadrado da direita possui um número a mais. Descubra e marque com um X:

LIVEWORKSHEETS

2)

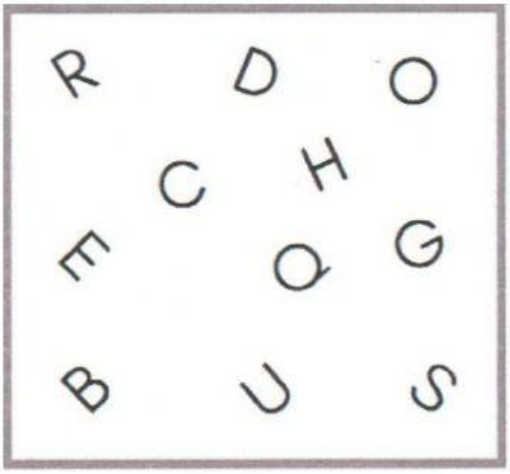

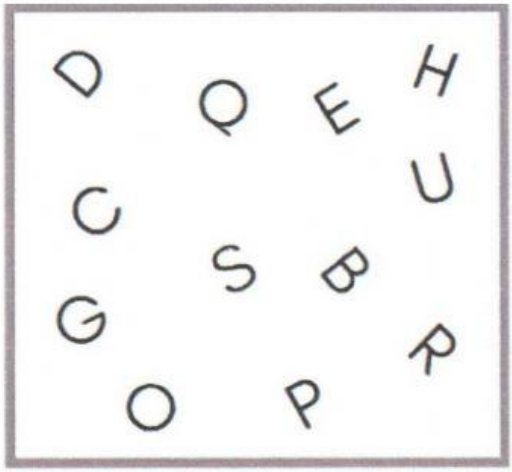

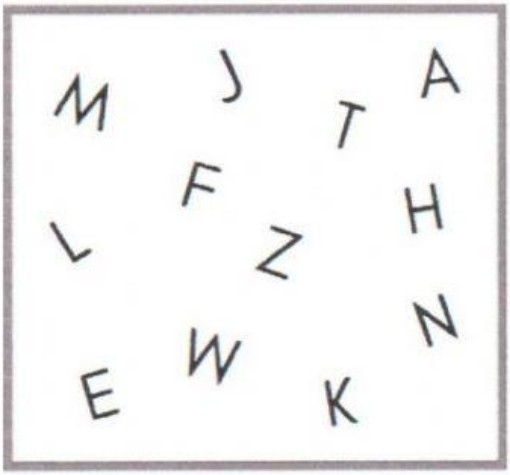

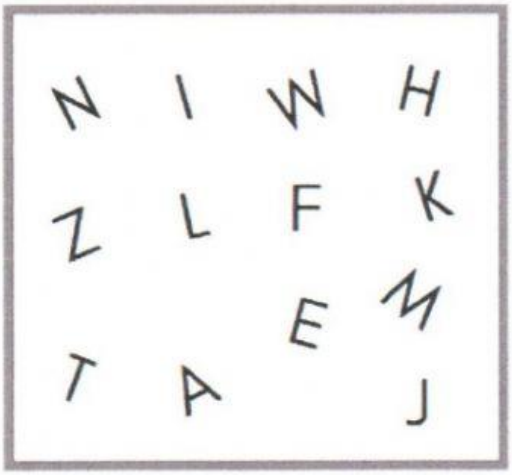

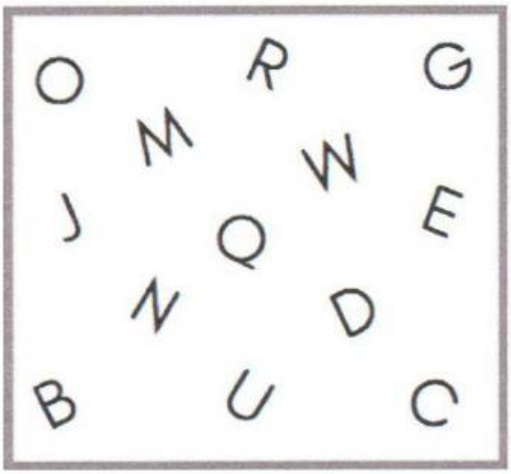

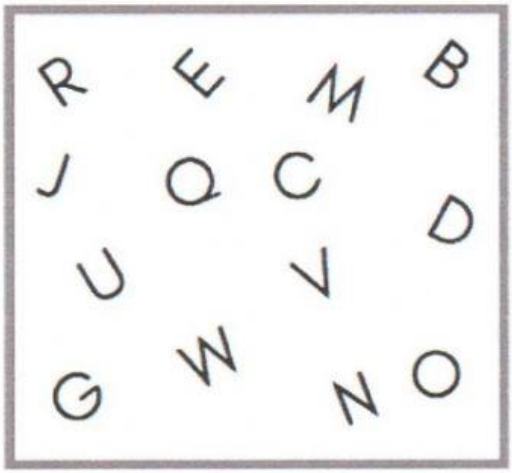

O quadrado da direita possui uma letra a mais. Descubra e marque com um X:

LIVEWORKSHEETS

3) A tabela número 1 contém todos os números do 1 ao 20, exceto um. Encontre o número que falta e preencha no quadrado vazio.

A tabela número 2 contém todos os números do 21 ao 40, exceto um. Encontre o número que falta e preencha no quadrado vazio.

1

16	18	11	10
1	15	3	14
7	4	20	5
13	19	6	17
9	12	2	

2

25	31	28	22
23	29	39	37
32	34	26	24
36	40	30	35
21	38	27	

LIVEWORKSHEETS