Name: _____

Apple Additions

Directions: Add the apples and write the number in the box.

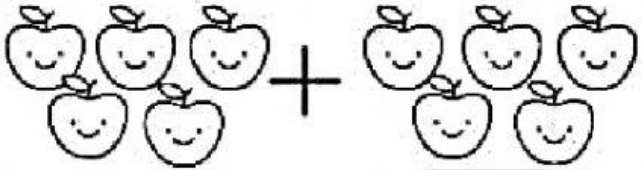

5 + 5 = ☐

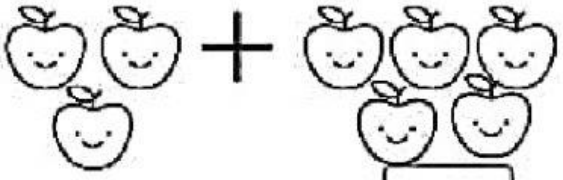

3 + 5 = ☐

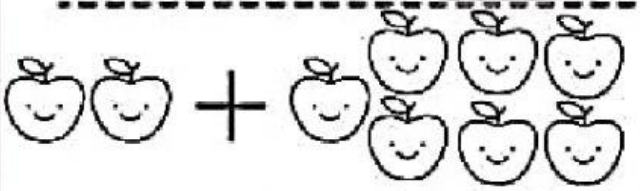

2 + 7 = ☐

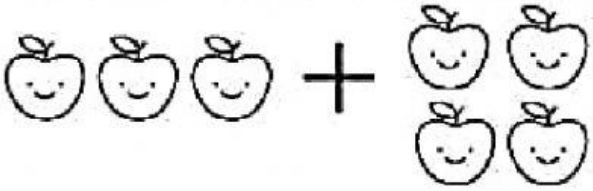

3 + 4 = ☐

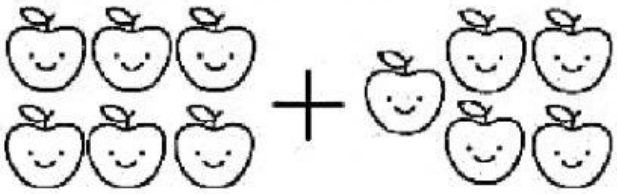

6 + 5 = ☐

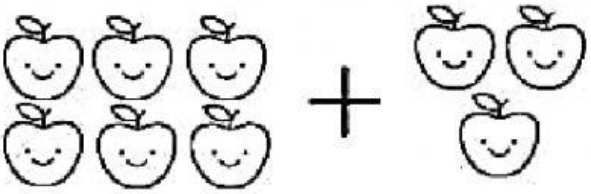

6 + 3 = ☐

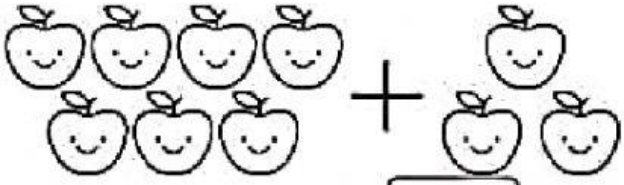

7 + 3 = ☐

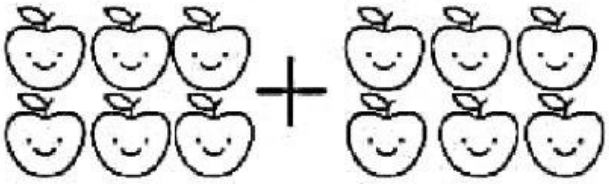

6 + 6 = ☐

LIVEWORKSHEETS