FUERZAS MILITARES DE COLOMBIA
FUERZA AÉREA
GIMNASIOS MILITARES FAC

OLIMPIADAS MATEMATICAS
TRANSICION
2021

1.

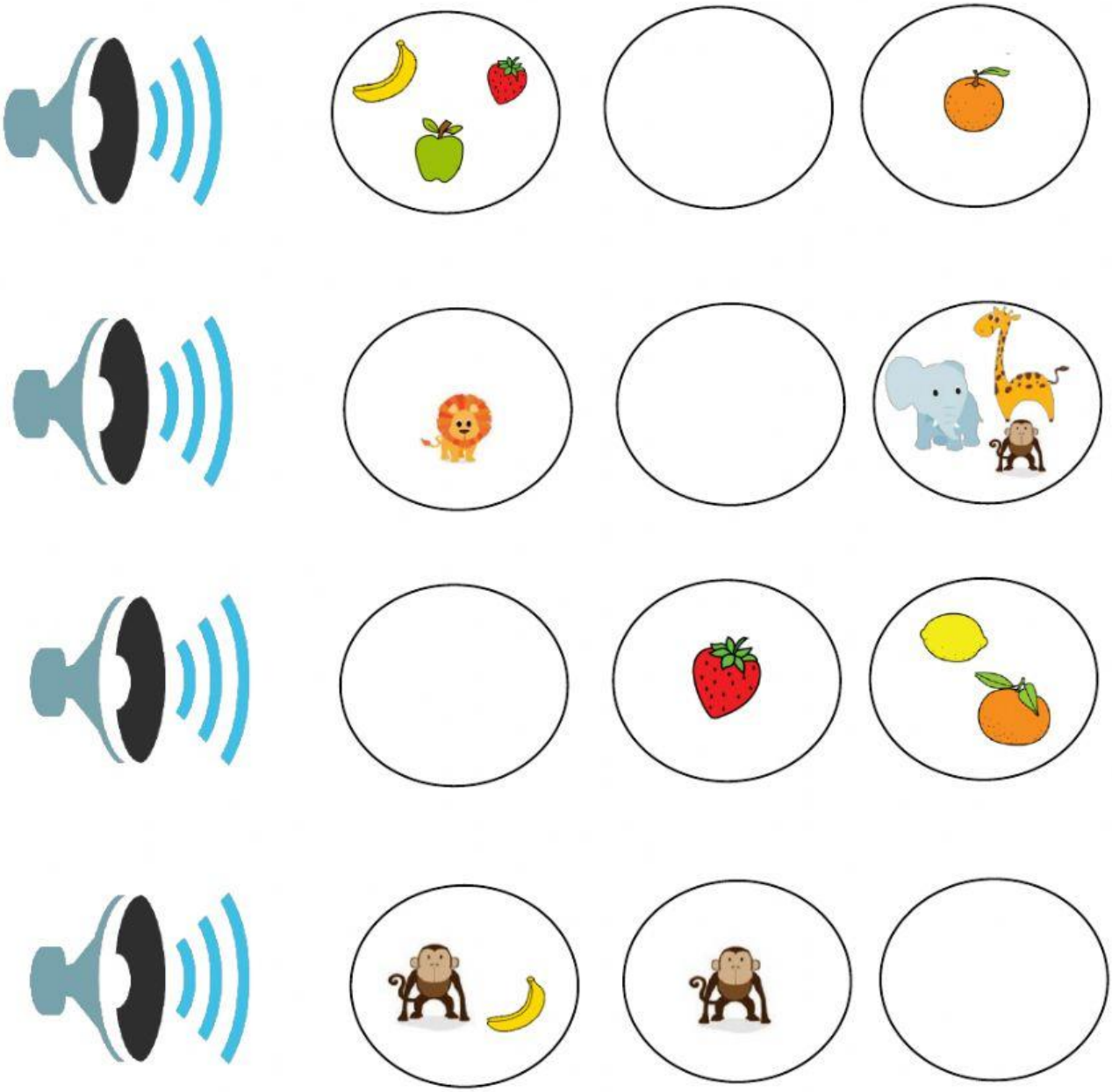

Relaciona el nombre de cada tipo de conjunto

LIVEWORKSHEETS

2.

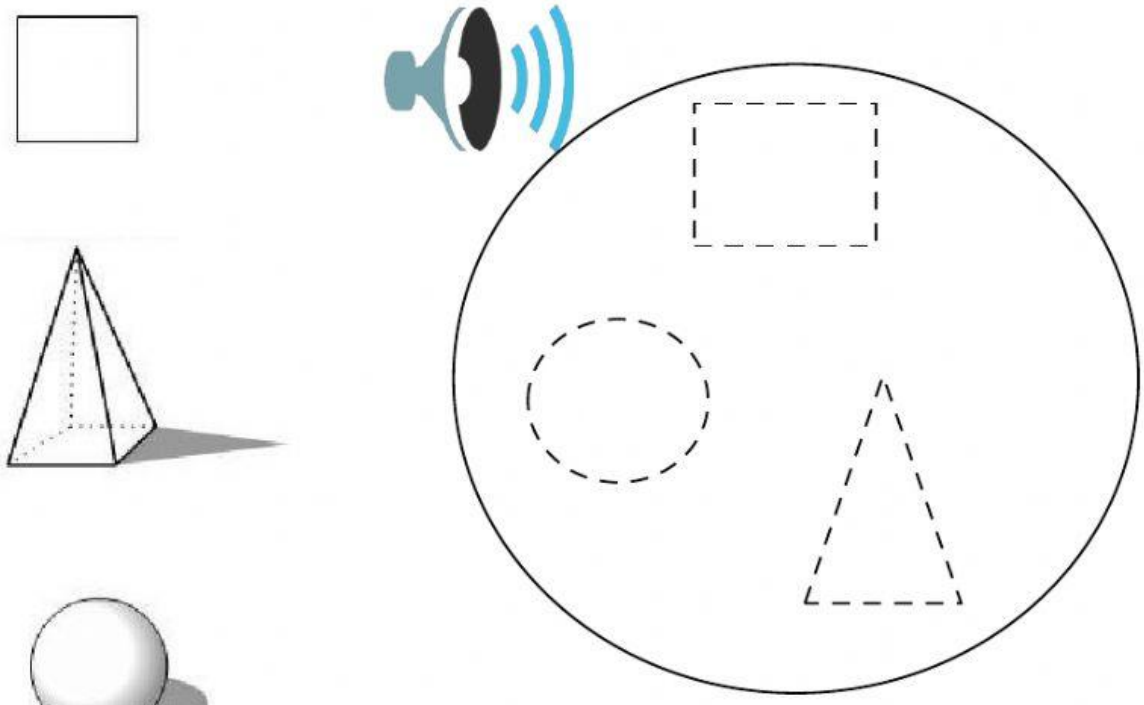

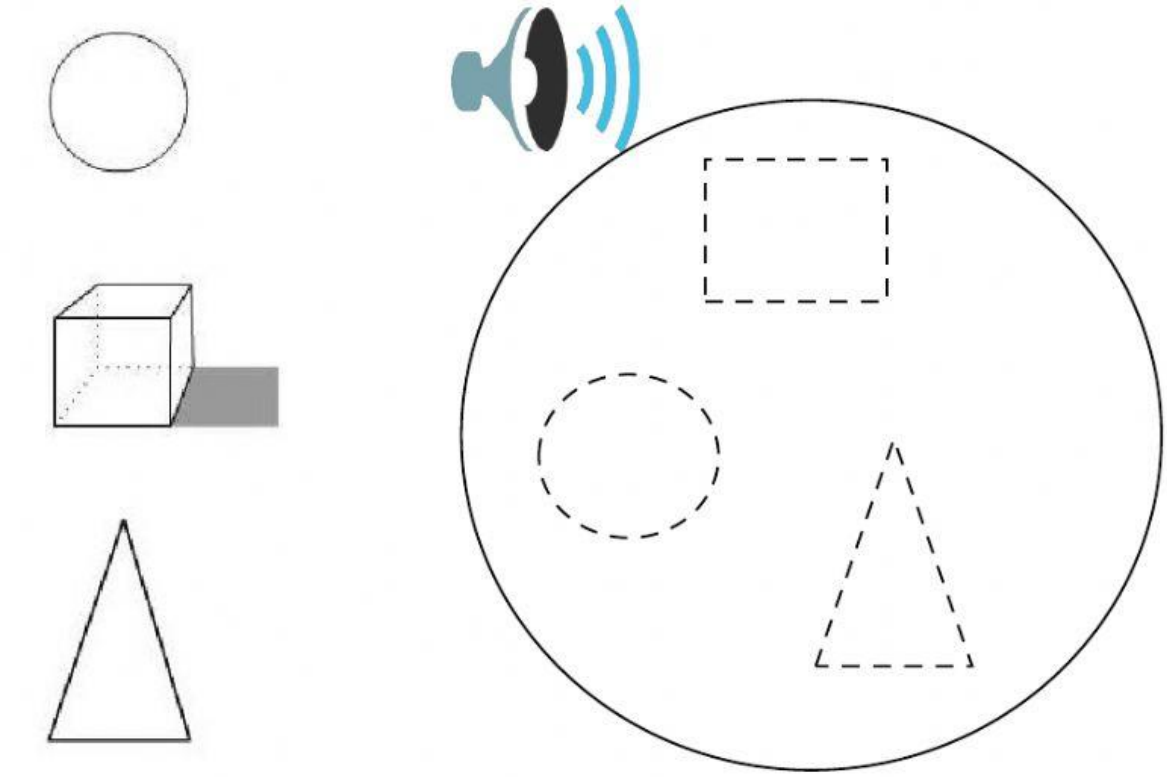

Completa los conjuntos con las formas bidimensionales y tridimensionales.

LIVEWORKSHEETS

3. **Completa la familia de numeros:**

0			3		5	6			

10	11			14					19

20		22				26			

30			33		35				39

40							47		

LIVEWORKSHEETS