Name:-

Shapes

Count the sides on each shape and pressthe correct answer below.

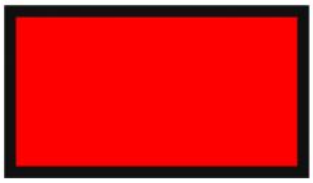 5 3 4	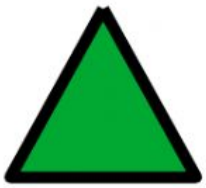 3 2 1	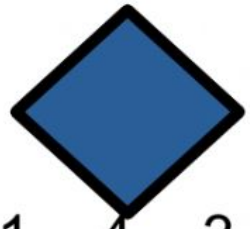 1 4 3
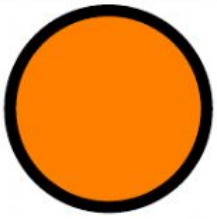 2 1 6	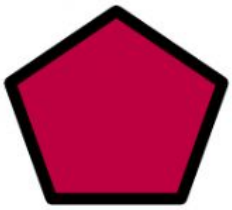 1 5 3	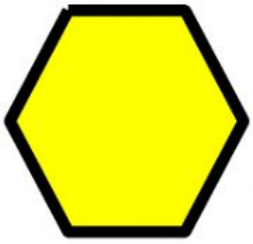 3 2 6
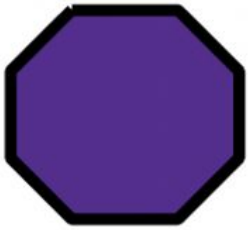 1 4 8	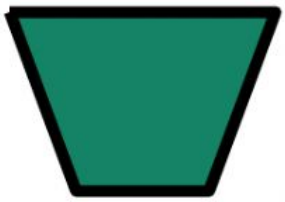 3 4 1	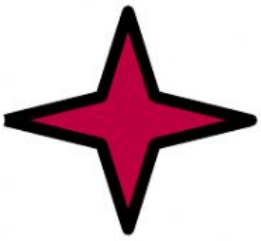 2 3 8

LIVEWORKSHEETS

Click on the correct name for each shape below

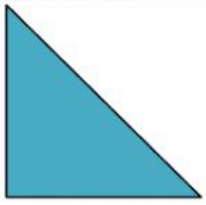 Trapezoid Triangle Rectangle	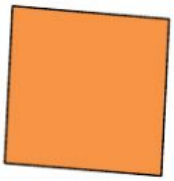 Rectangle Trapezoid Square	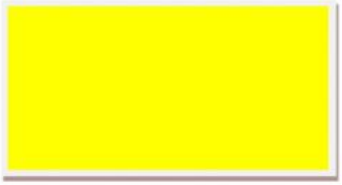 Trapezoid Triangle Rectangle
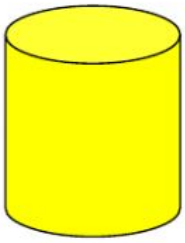 Trapezoid Triangle Cylinder	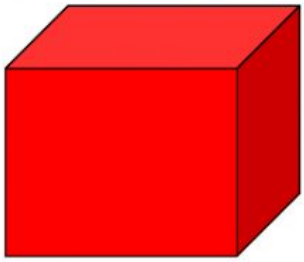 Cuboid Triangle Rectangle	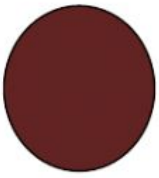 Circle Triangle Rectangle

LIVEWORKSHEETS