Pictograph

Look at the pictograph and answer the questions below.

Apple Bought

Students	Apples Bought
Mark	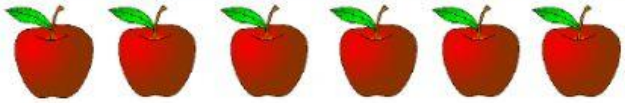
Sam	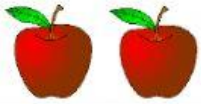
Mary	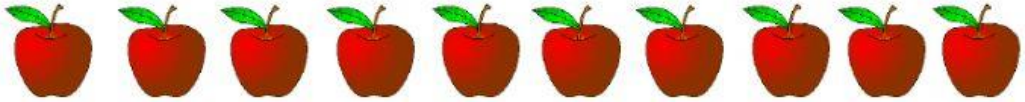
Jack	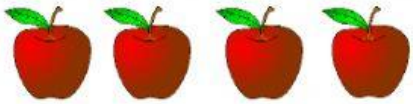
Rick	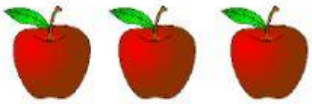

1.) Rick bought _____ apples.

2.) Mary bought _____ apples.

3.) _____ bought the most apples.

4.) _____ bought the fewest apples.

LIVEWORKSHEETS