Name:

UNIT 5: ECOSYSTEMS

1.

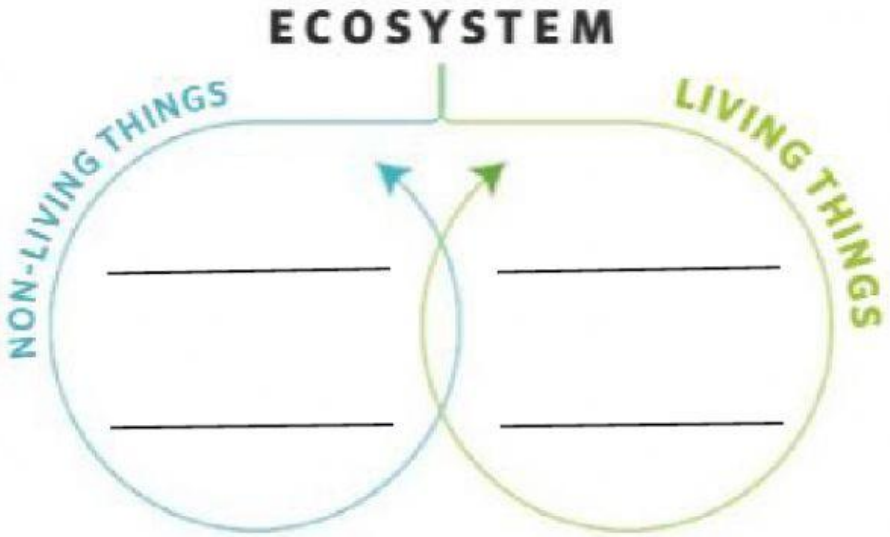

Complete this mind map with four examples of elements in an ecosystem:

2.

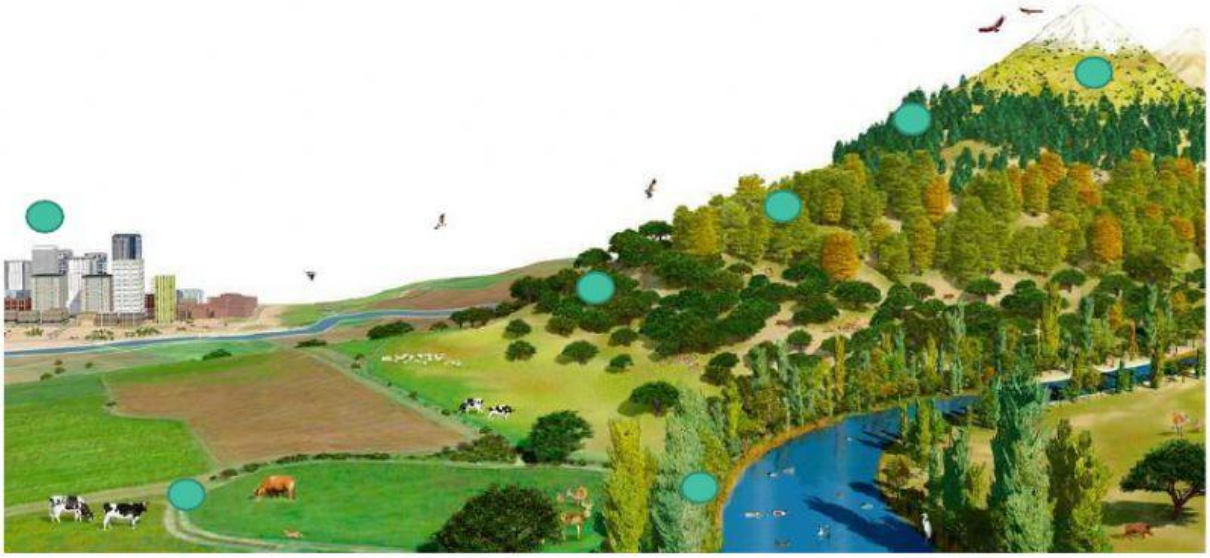

Drag and drop. Use the words in the box:

mountain pine forest – pasture - holm oak forest – city – riparian forest
oak grove - scrubland

LIVEWORKSHEETS

3.

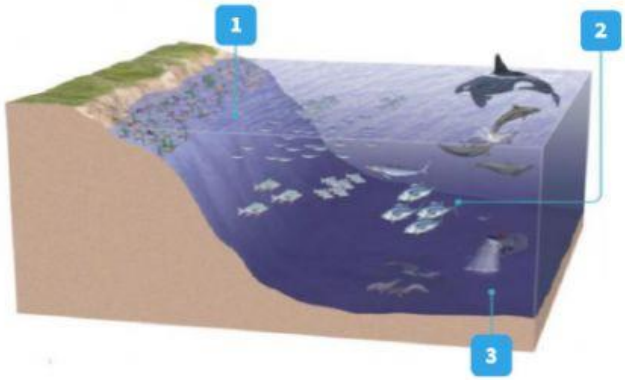

Number the marine zones:

Coastal zone is...

Deepest zone is ...

Middle zone is...

4.

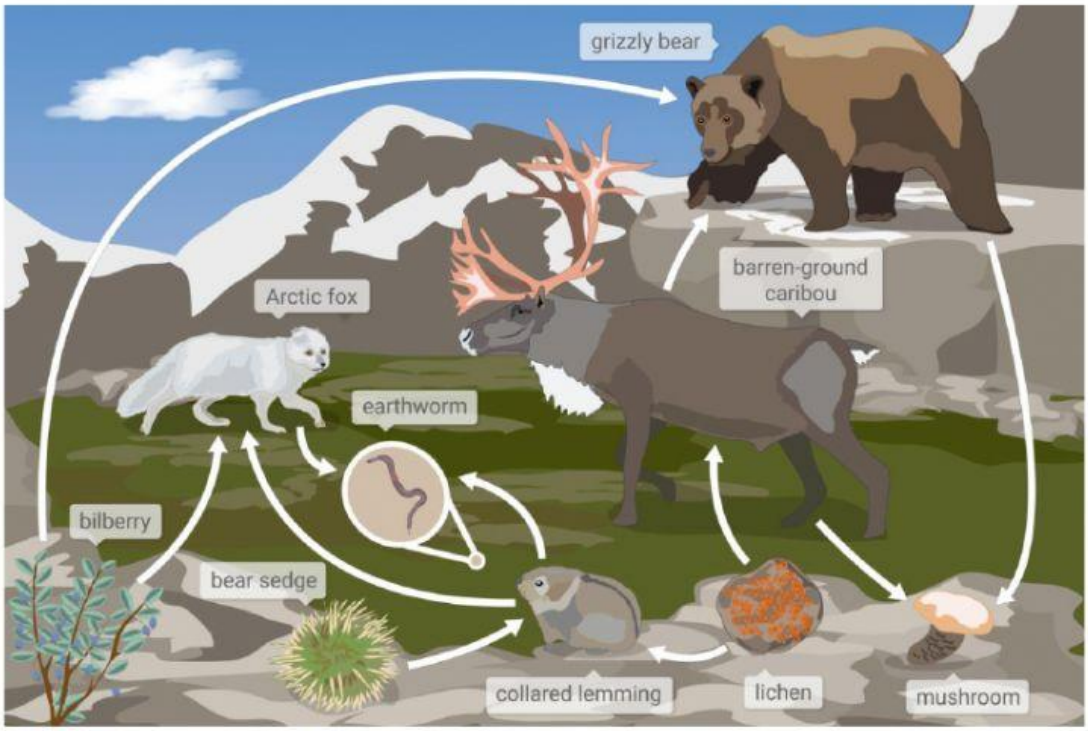

Look at this picture and answer the questions

a) Is this a food chain or a food web?

_____

b) Identify one producer, one consumer and one decomposer in this ecosystem.

- Producer: _____
- Consumer: _____
- Decomposer: _____

c) What do your consumer eat?

_____

LIVEWORKSHEETS