NAME_____ DATE_____

AREA OF QUADRILATERALS WORKSHEET

Calculate the area of the figures. Enter you answers in the spaces.

1.

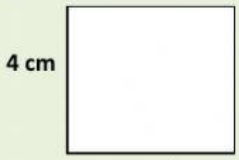

Area= _____

2.

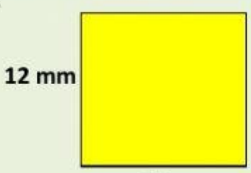

Area= _____

3.

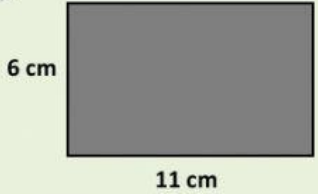

Area= _____

4.

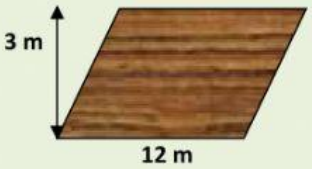

Area= _____

5.

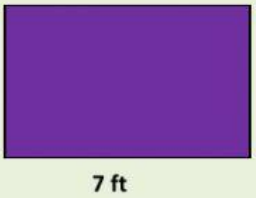

Area= _____

6.

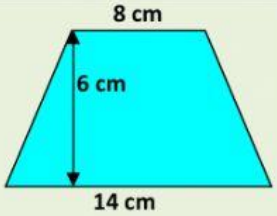

Area= _____

7.

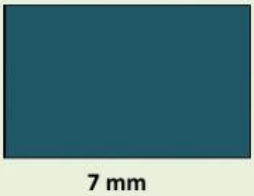

Area = _____

8.

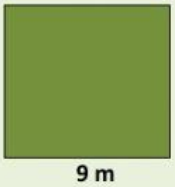

Area = _____

9.

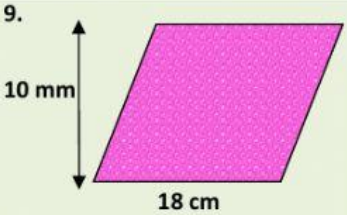

Area = _____

10.

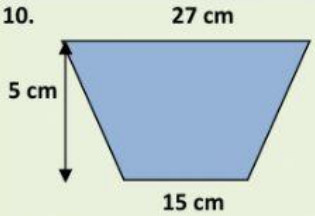

Area = _____

LIVEWORKSHEETS