*** OFICINA DE NUMERAMENTO ***

NOME: _____

ESCOLA: _____

TURMA: _____ DATA: ___/___/_____

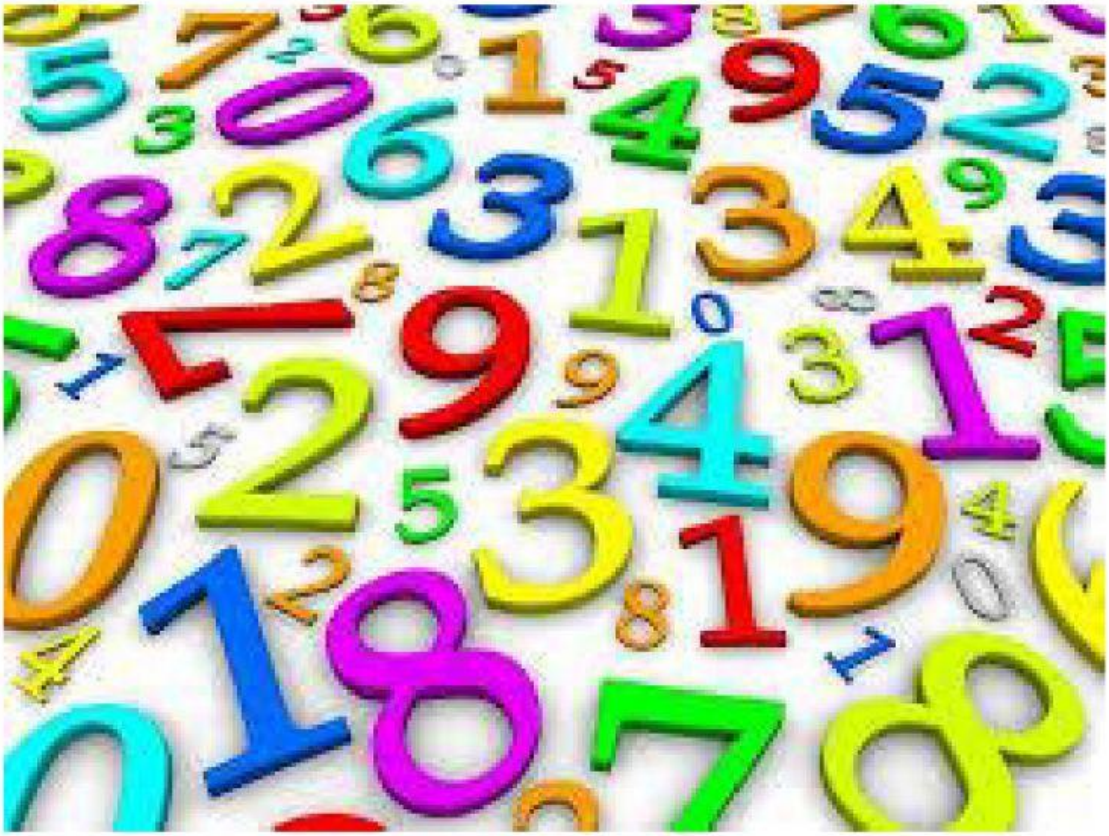

ESCOLA ESTADUAL FRANCISCO SALES SOBRAL

ANO CALEDÁRIO 2021

LIVEWORKSHEETS

*** OFICINA DE NUMERAMENTO ***

HISTÓRIAS DOS NÚMEROS

LIVEWORKSHEETS

1)

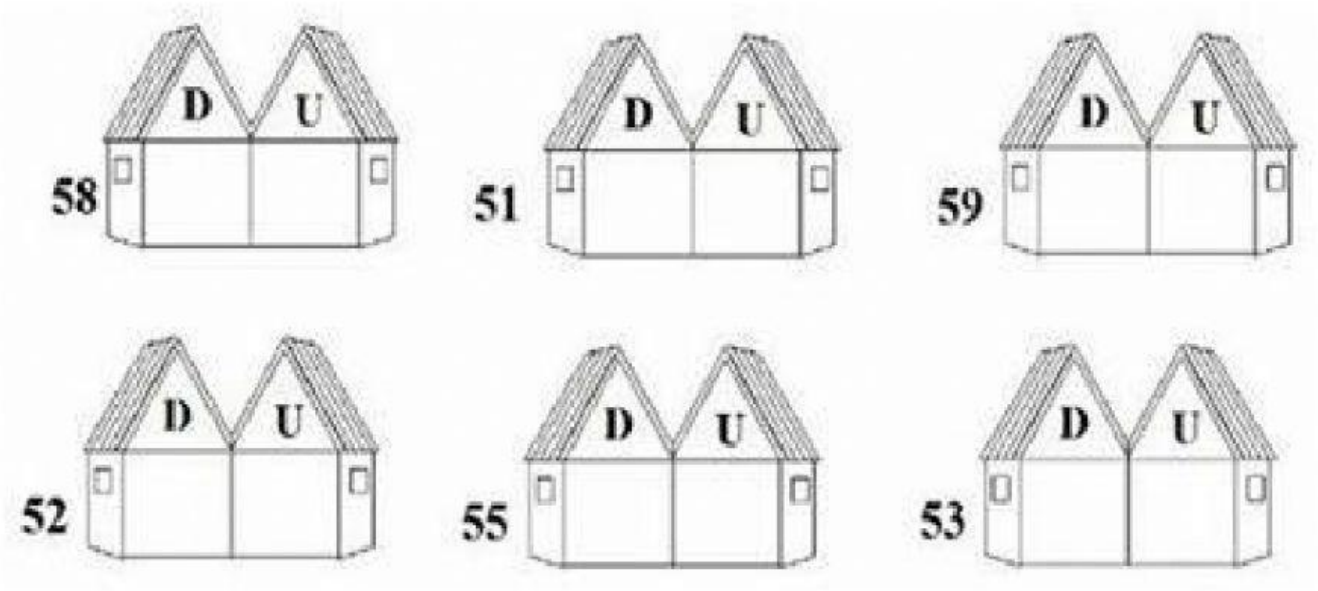

Organize os números no quadro:

2)

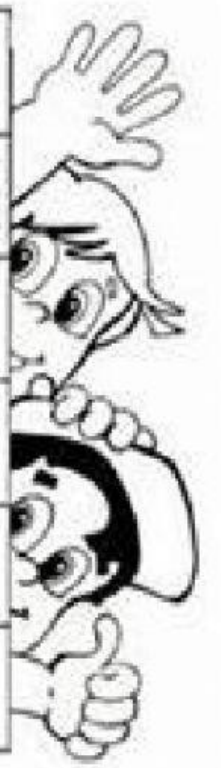

Escreva os números que estão faltando:

0			3				7		
10		12			15				19
20			23					28	
30				34		36			
40	41				45				
50		52					57		

LIVEWORKSHEETS

3)

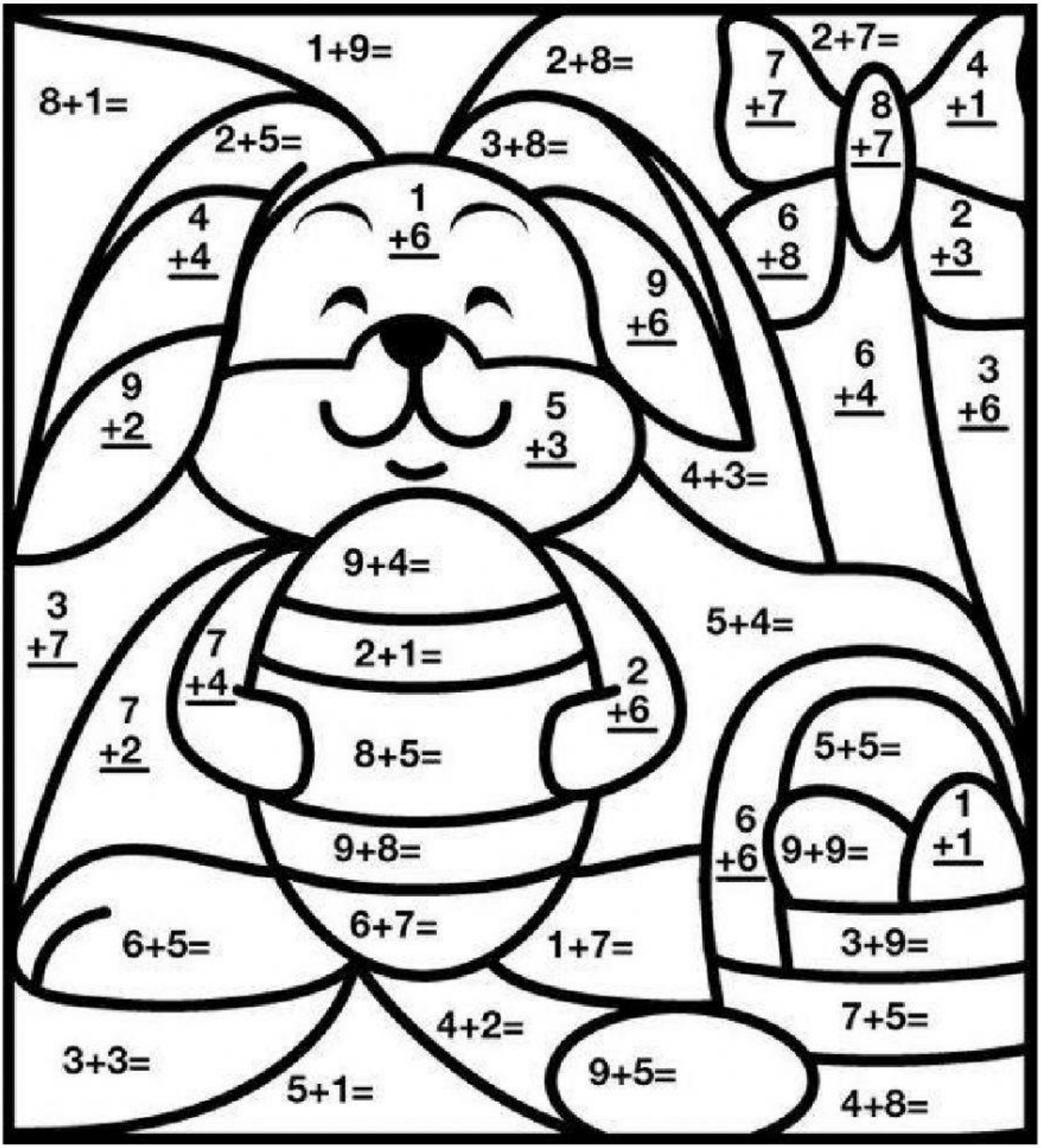

Faça as continhas de Adição:

LIVEWORKSHEETS

4)

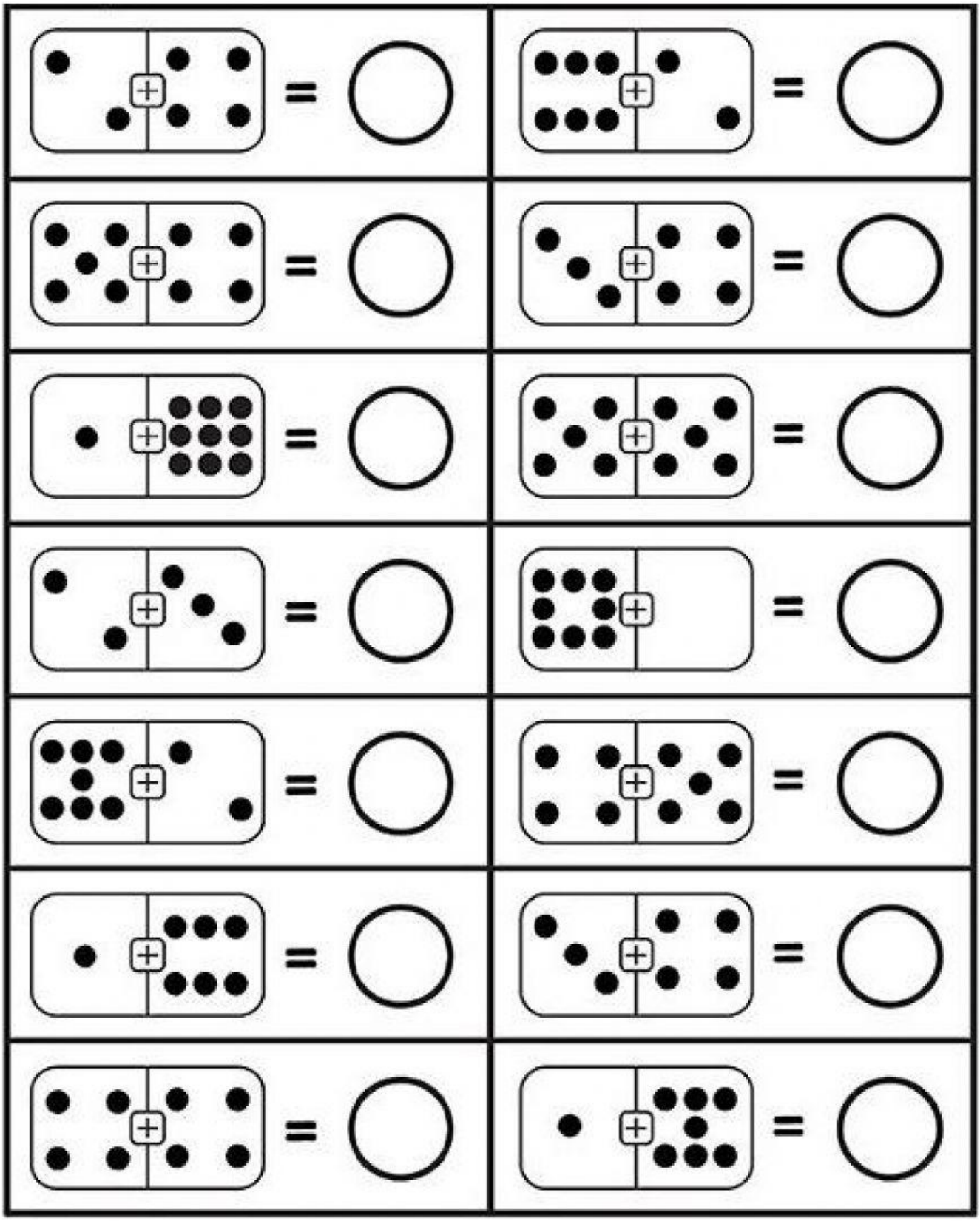

Faça as continhas de Adição dos dados:

LIVEWORKSHEETS