VIJAYAM CBSE SCHOOL A/C Campus

Committed To Excellence In Education

MATH WORKSHEET- SHAPES - THINK ROOM 2

Identify the shape of the object and click on the relevant shape:

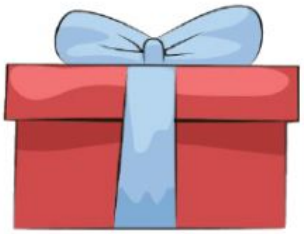	Cuboid 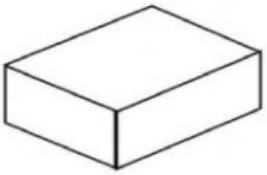	Cube 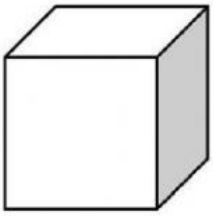
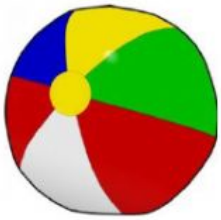	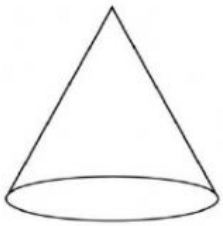 CONE	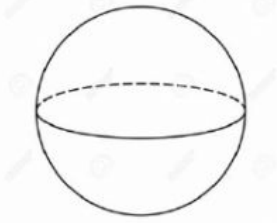 SPHERE
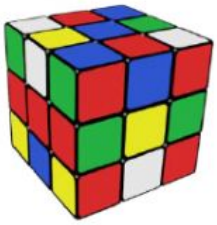	Cuboid 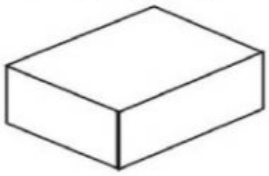	Cube 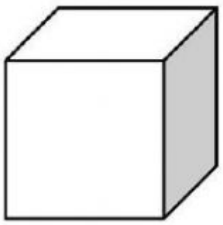
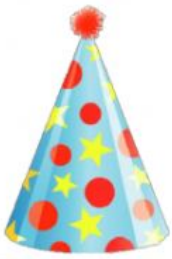	Cylinder 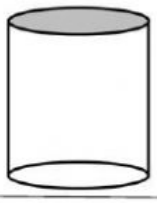	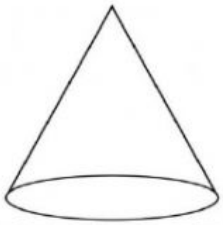 CONE
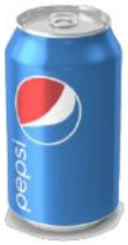	Cylinder 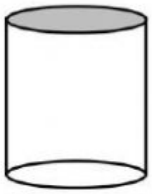	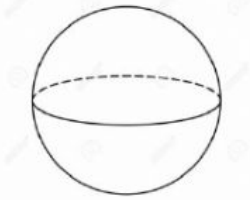 SPHERE

LIVEWORKSHEETS