ICM INSAN CENDEKIA MADANI	PUSH and PULL are FORCES	Name :
		Class :
		Teacher :
		Date :
Pre-assessment	Individual guided practice	Marks: 100 / Score:
✓ Independent/fluency practice	Formative Assessment	

Choose the correct answer and answer the question.

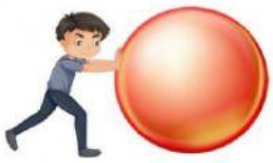	push	pull
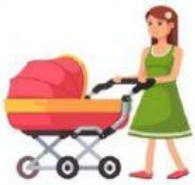	push	pull
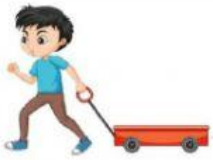	push	pull
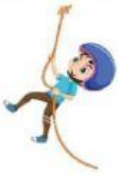	push	pull
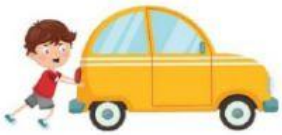	push	pull

Is it easier to push or pull something with a rope?

_____

LIVEWORKSHEETS

Choose the correct answer and answer the question.

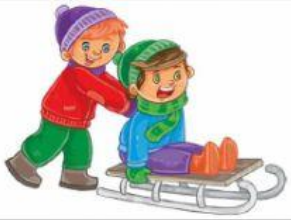	push	pull
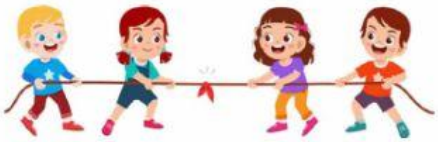	push	pull
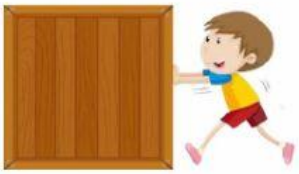	push	pull
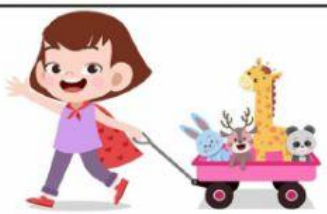	push	pull
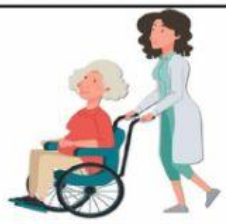	push	pull

Is it easier to push a box or a box on wheels?

_____

LIVEWORKSHEETS

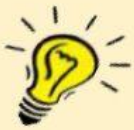

Write each activity in the diagram below.

A **push** is a force that moves something farther away.
A **pull** is a force that moves things closer.
Sometimes we pull things and sometimes we push them.
Sometimes we do both!

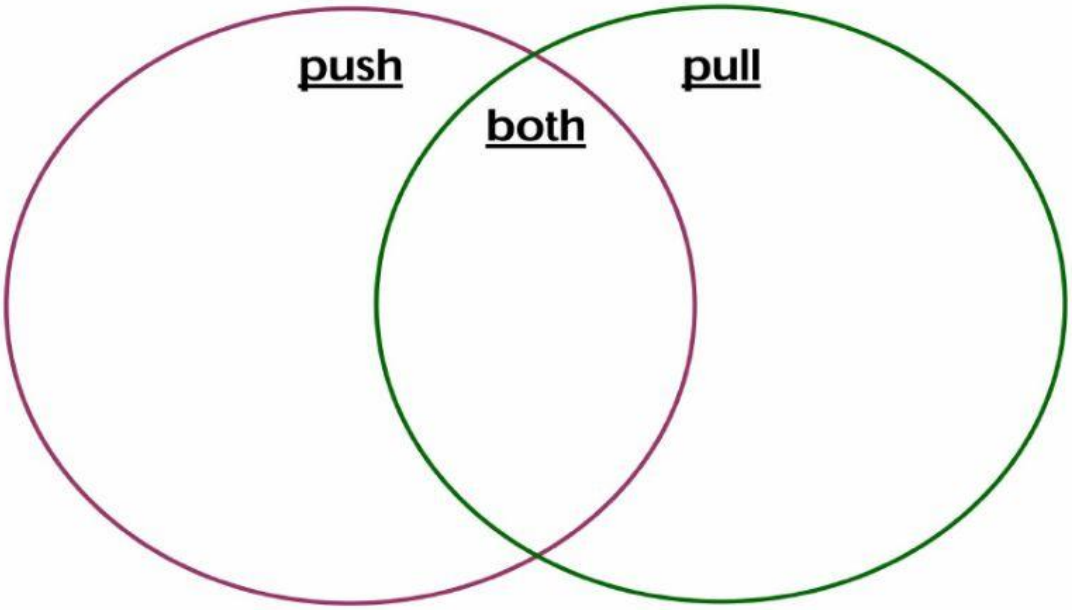

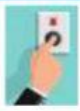
ring a doorbell

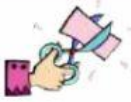
cut with scissors

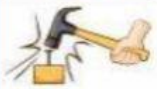
hammer

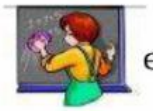
erase

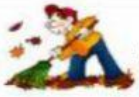
rake leaves

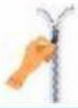
zip a zipper

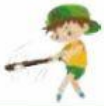
hit a ball

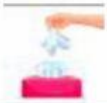
get a tissue

Self reflection: (tick √ the picture)

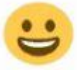
I can do the task by myself

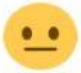
I need a little help

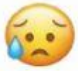
I need a lot of help

LIVEWORKSHEETS