Write the fractions for the shaded parts.

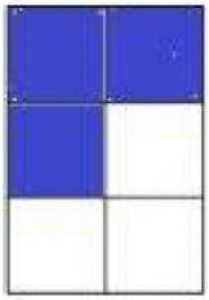

1. _____

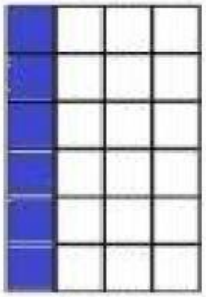

2. _____

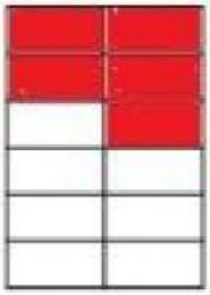

3. _____

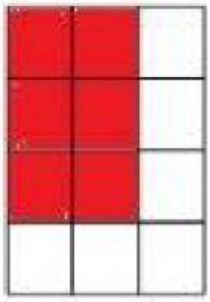

4. _____

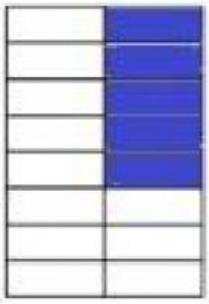

5. _____

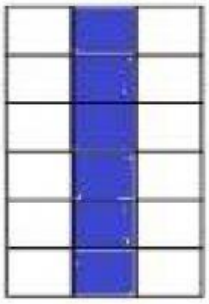

6. _____

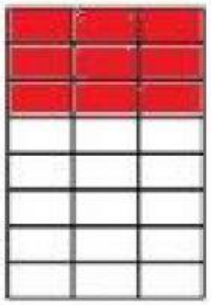

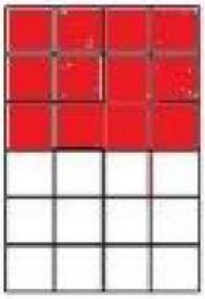

LIVEWORKSHEETS

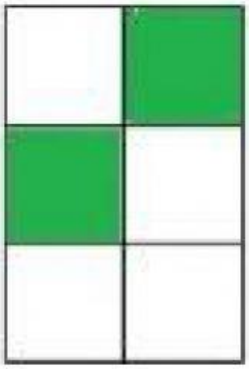

1. _____

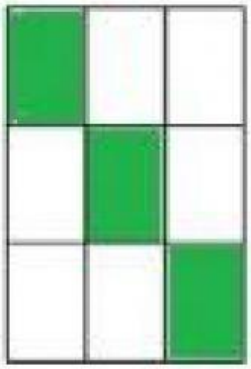

2. _____

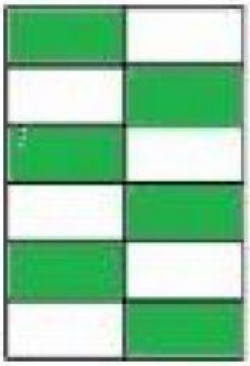

3. _____

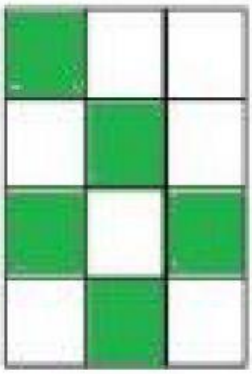

4. _____

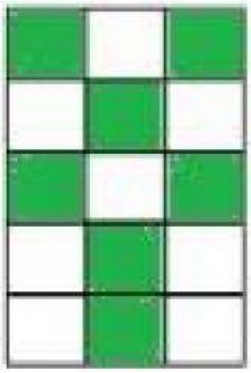

5. _____

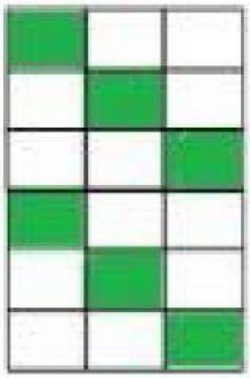

6. _____

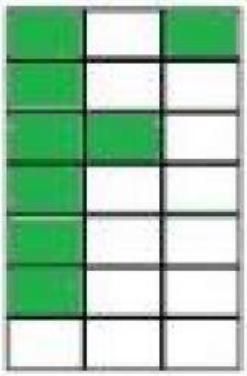

7. _____

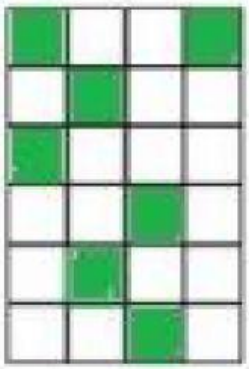

8. _____

LIVEWORKSHEETS

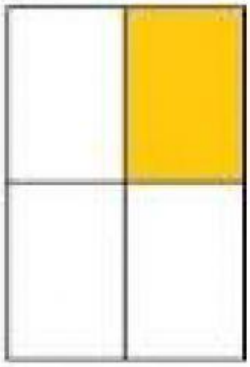

_____

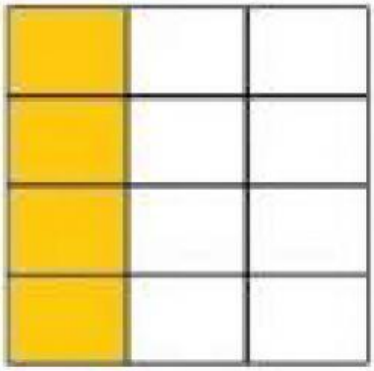

2. _____

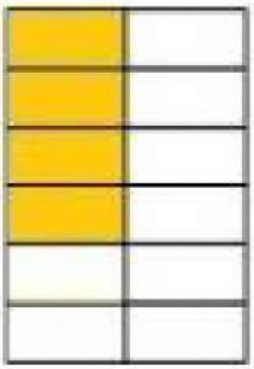

3. _____

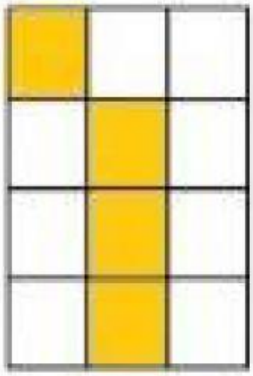

_____

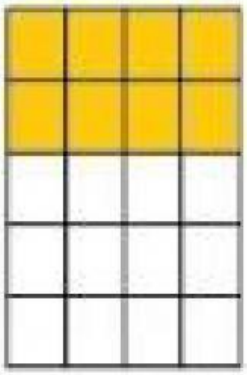

5. _____

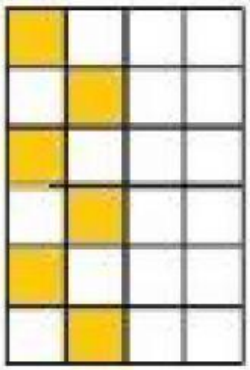

6. _____

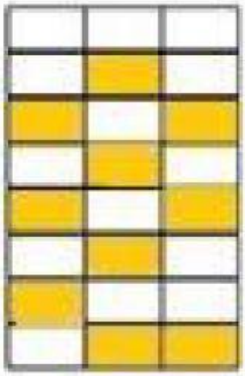

7. _____

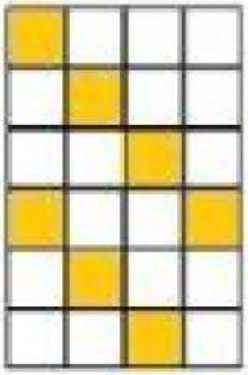

8. _____

LIVEWORKSHEETS