# D.A.V. PUBLIC SCHOOL, ROHINI

## CLASS 1 MATHS

**Q. Number them - from the smallest to biggest**

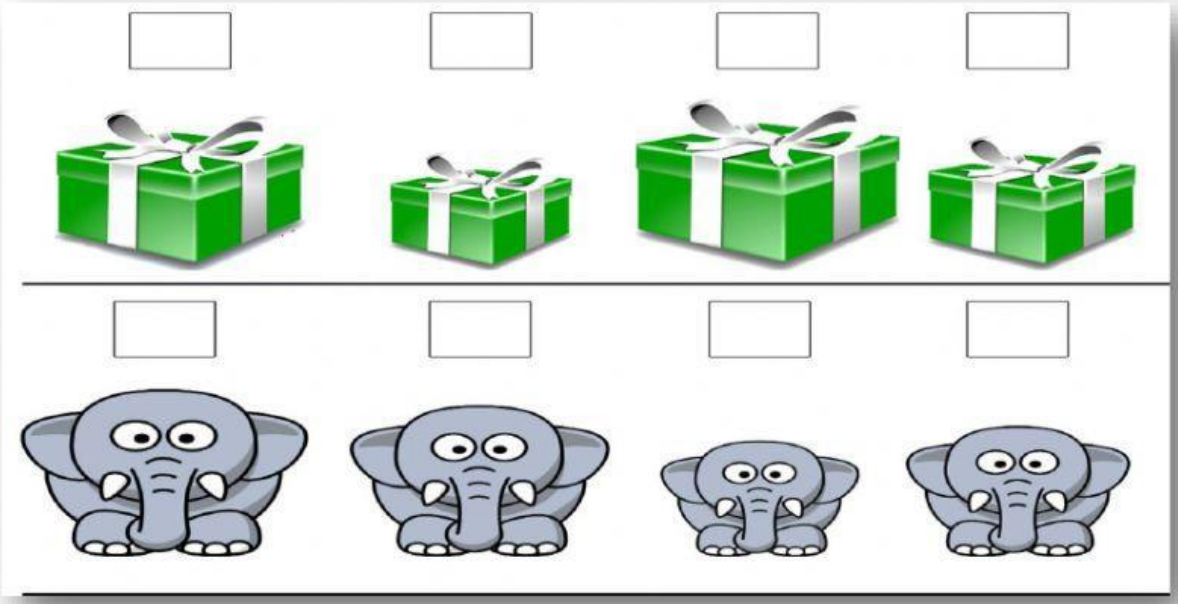

**Q. Number them – from the tallest to shortest.**

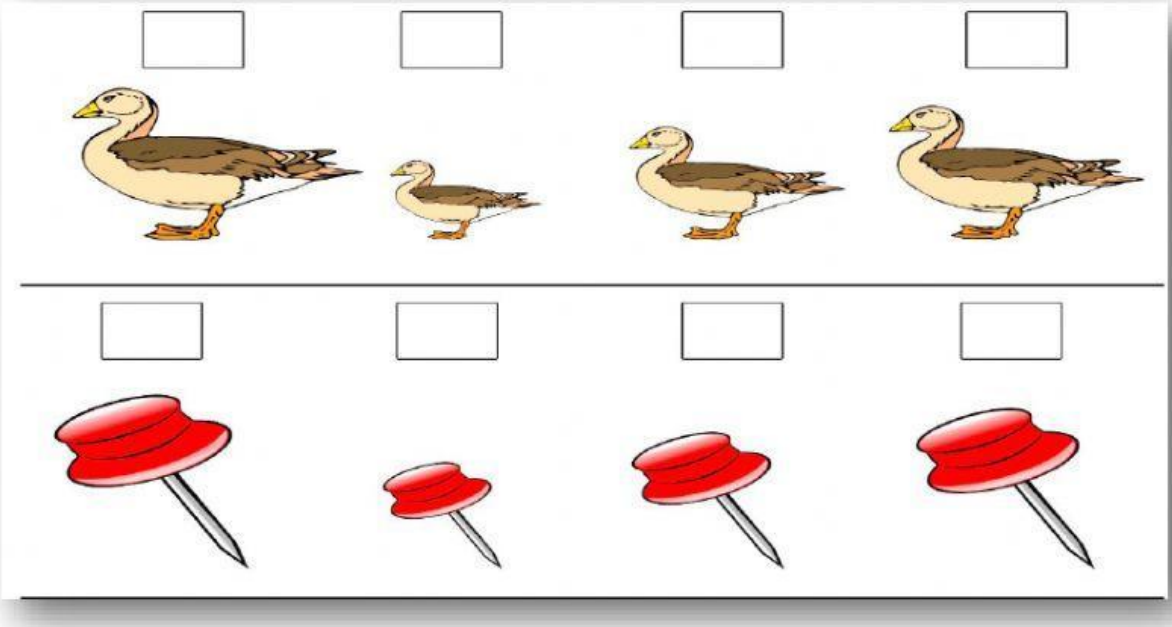

LIVEWORKSHEETS