What is the mass of the objects?

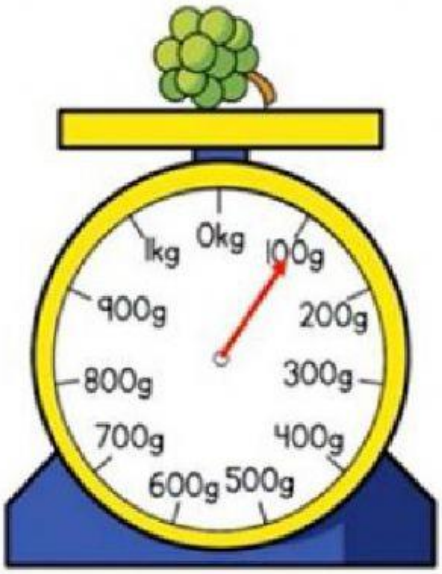

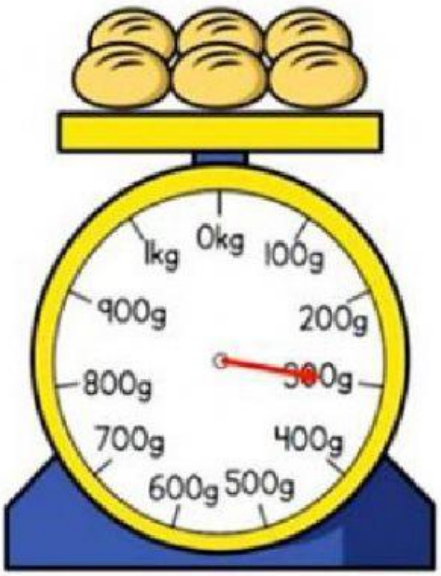

The mass of the grapes is _____ g

The mass of the bread rolls is _____ g

What is the weight of the eggplant?

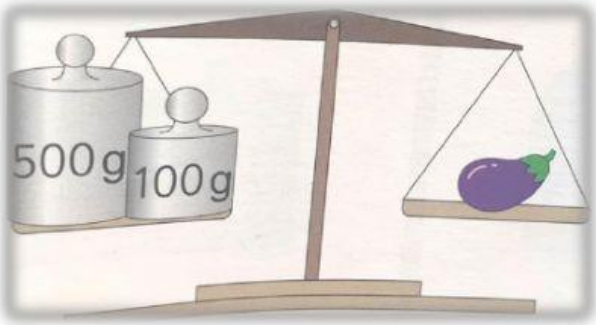

_____g

MS POONAM

LIVEWORKSHEETS

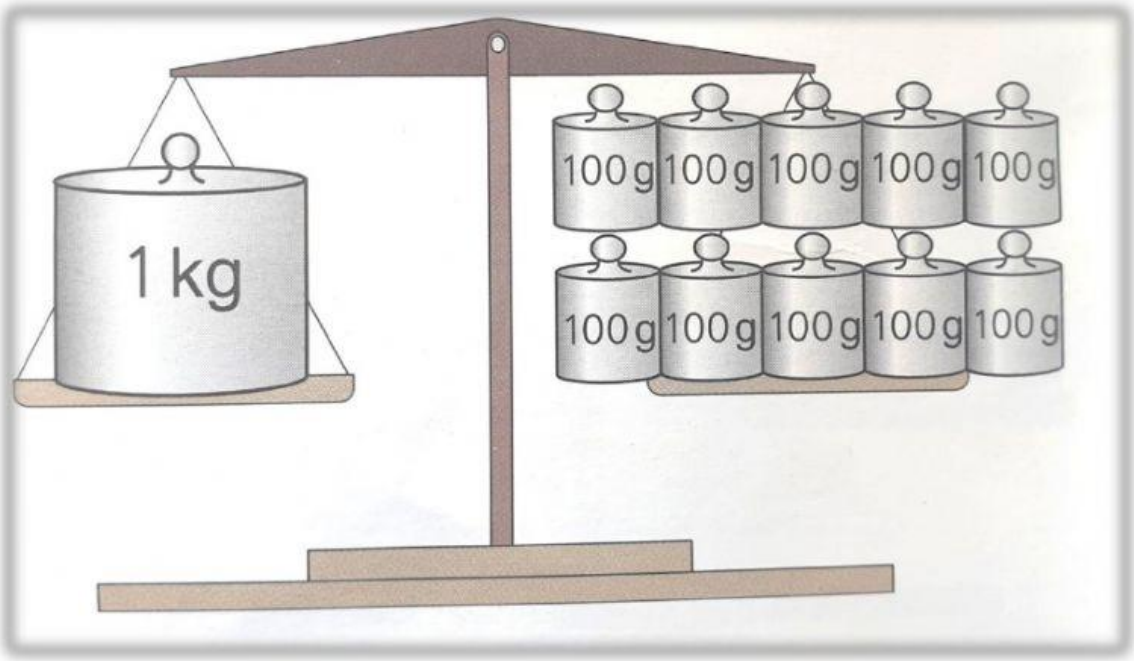

1 Kg = _____g

Fill in the blanks

1. Mass is also called _____.
2. 1 kilogram is _____
3. All _____ objects are weighed in Kilograms.
4. All light objects are weighed in _____

MS POONAM

LIVEWORKSHEETS

Write down the correct mass of each item on the scales.

(a)

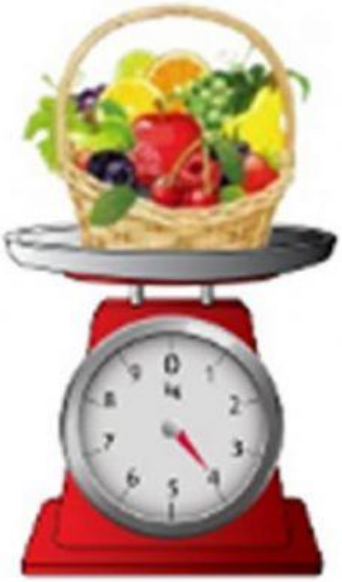

_____ kg

(b)

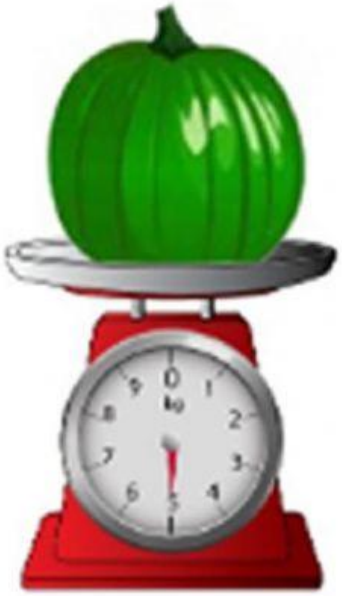

_____ kg

(c)

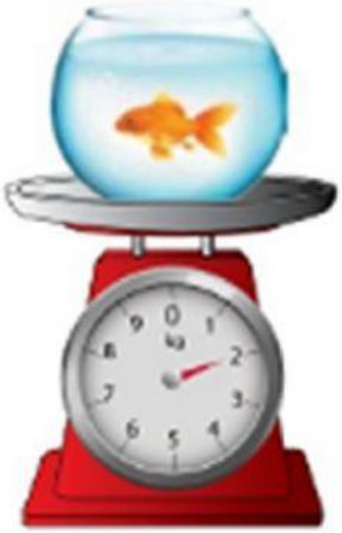

_____ kg

Match the following. Choose the correct weight.

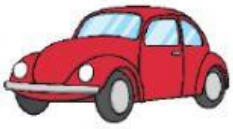

50g

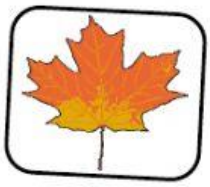

4 kg.

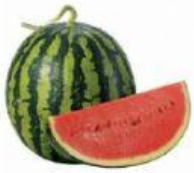

2000 kg.

MS POONAM

LIVEWORKSHEETS