1.

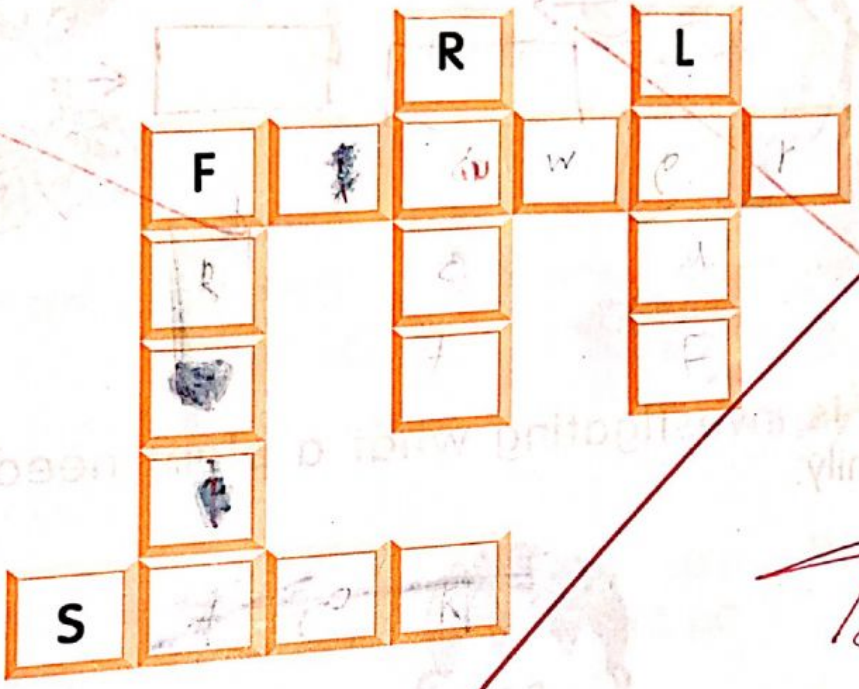

What are the different parts that make up a plant? Fill in the blanks.

2. Label the parts of these plants.

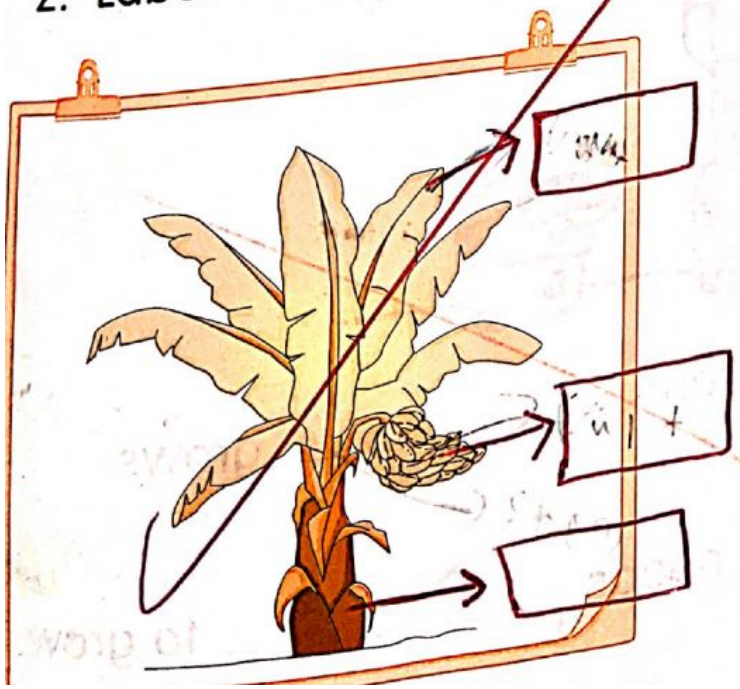

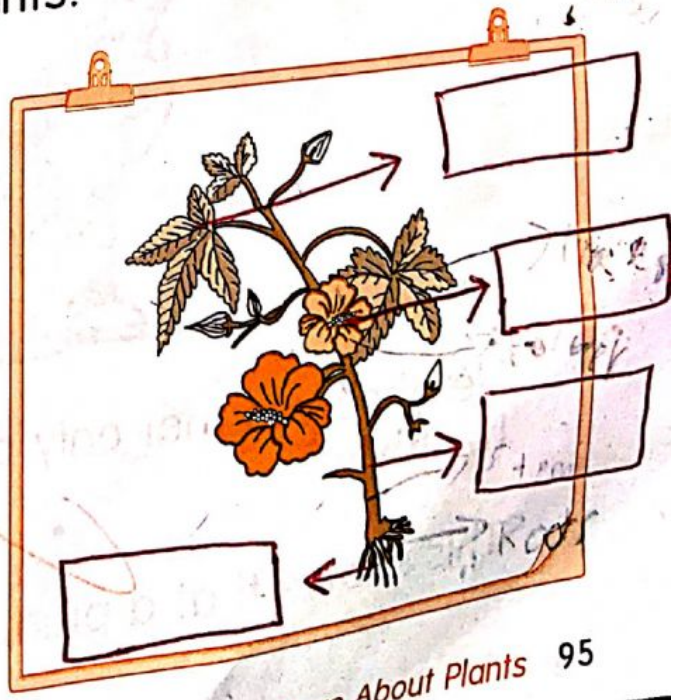

LIVEWORKSHEETS

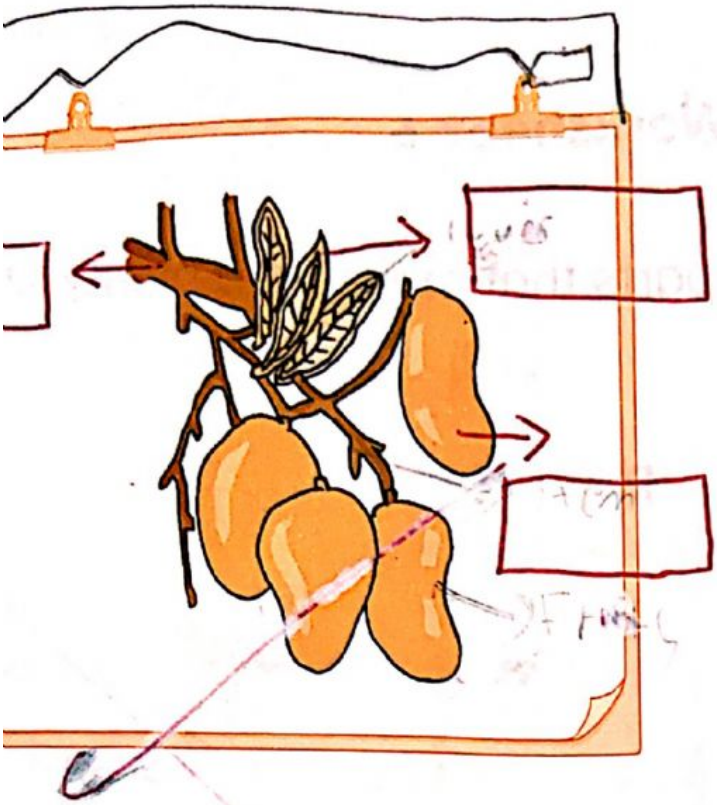

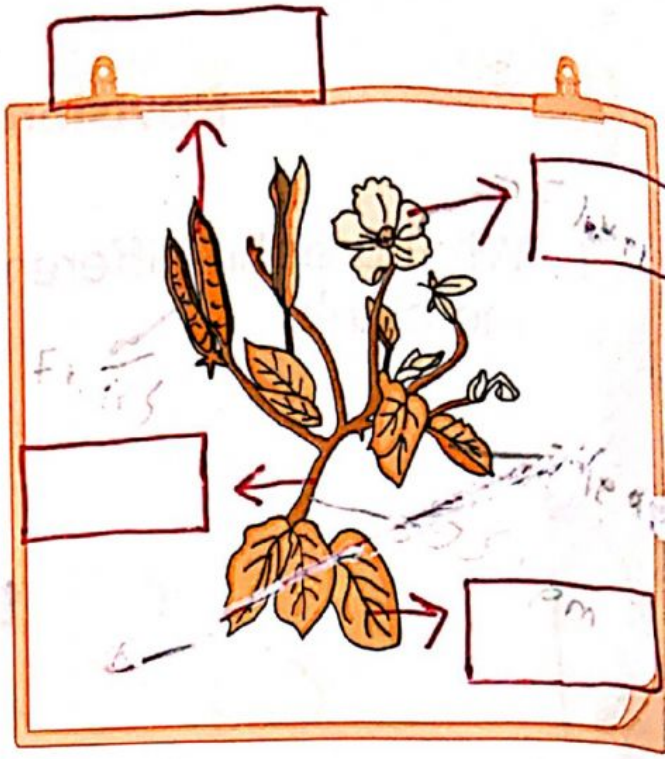

Dave is investigating what a plant needs to grow healthily.

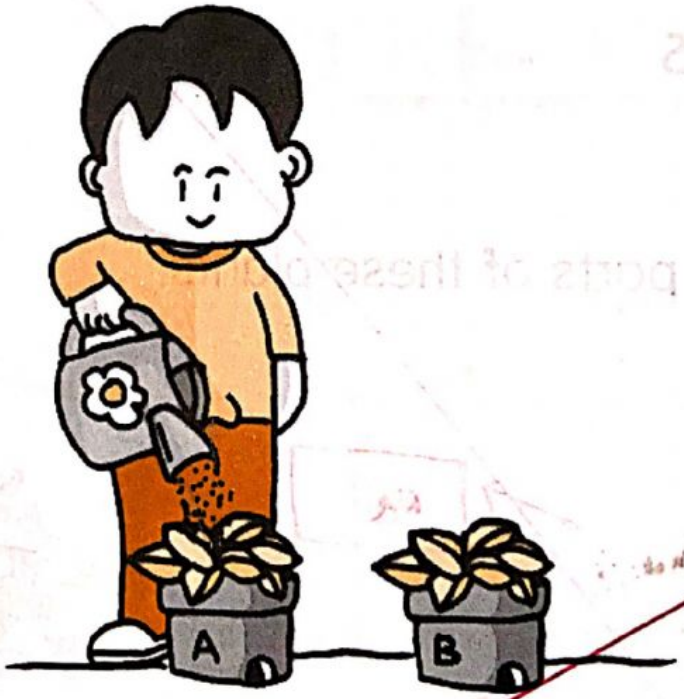

He observes that only plant _____ grows healthily.

This shows that a plant needs _____ to grow.

LIVEWORKSHEETS

4.

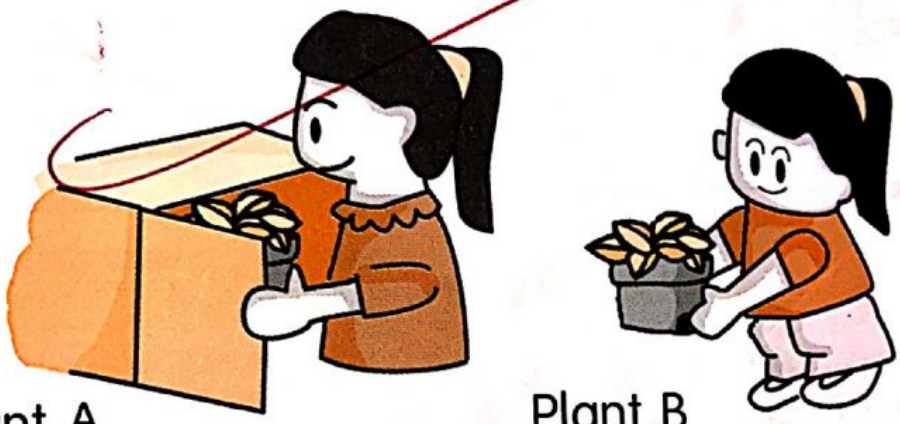

Michelle is investigating what a plant needs to grow healthily.

She observes that only plant B grows healthily.

This shows that a plant needs sunlight to grow.

Plant A Plant B

5.

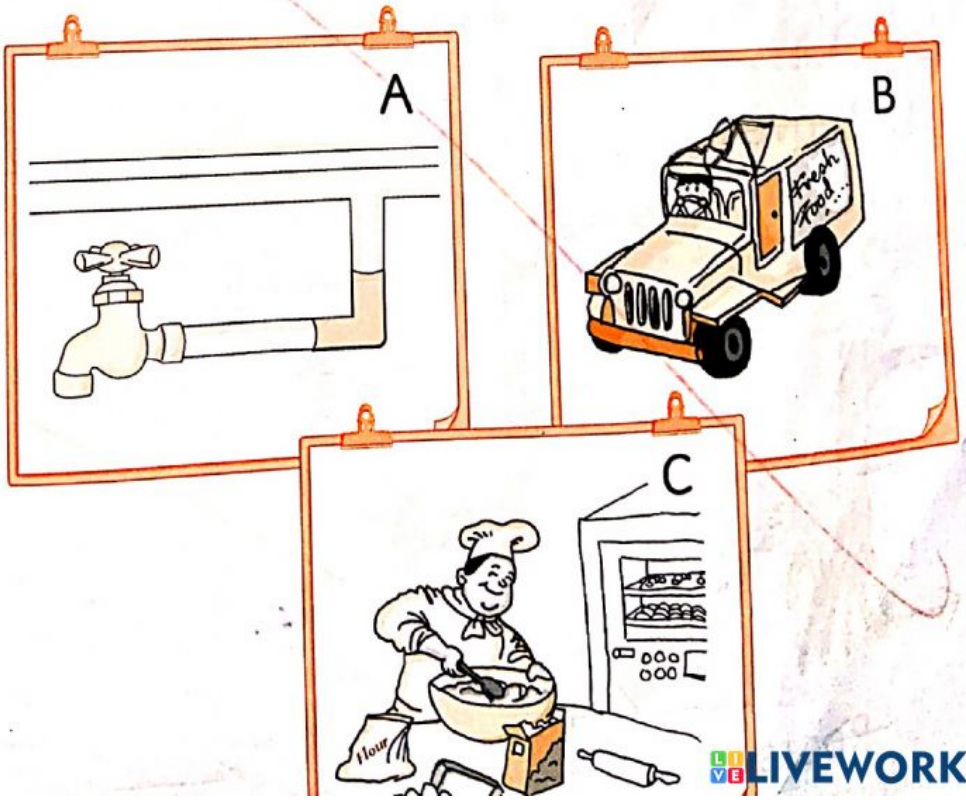

Plant parts are useful. How would you use the following examples to show the uses of plant parts?

LIVEWORKSHEETS

Write the correct letters in the boxes. Answer can be used more than one time.

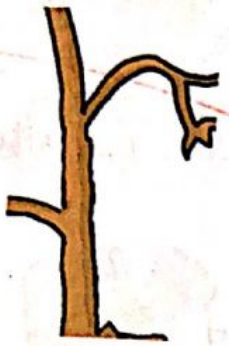

Stems

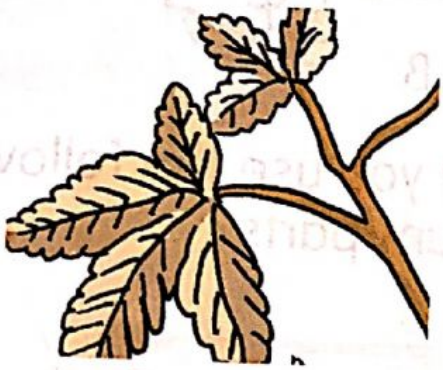

Leaves

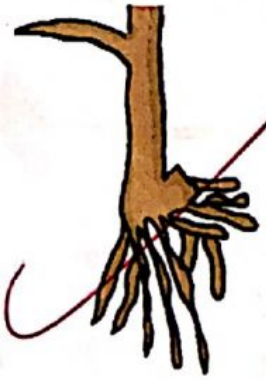

Roots

LIVEWORKSHEETS

6.

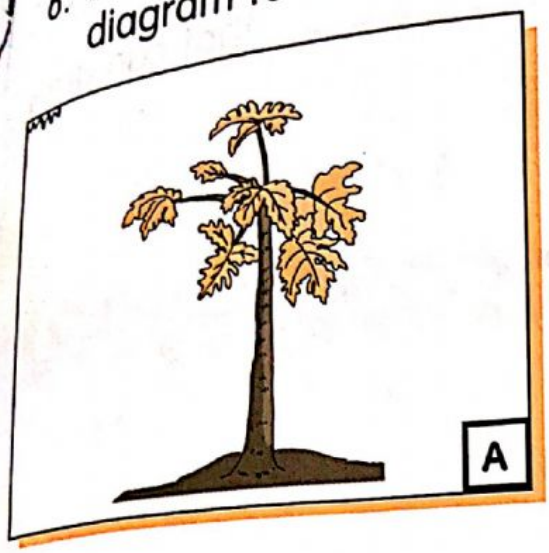

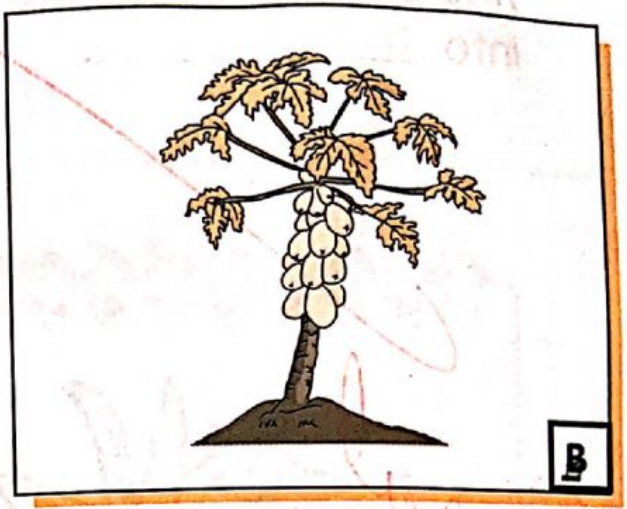

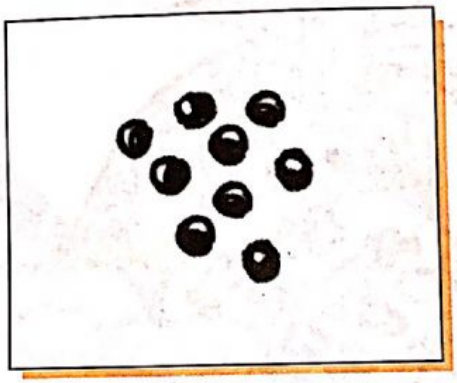

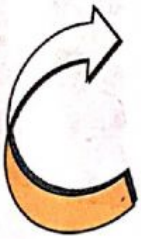

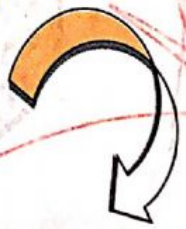

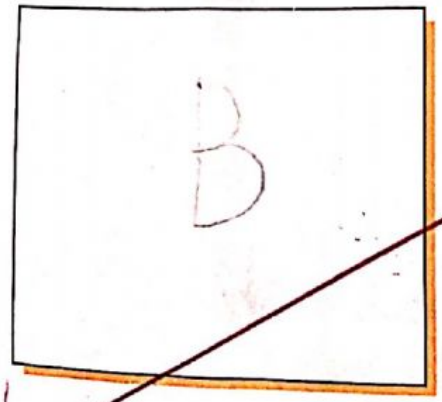

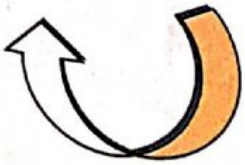

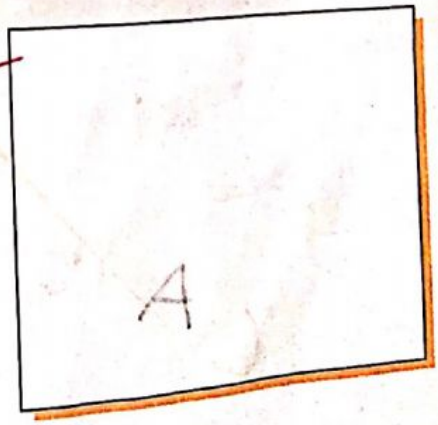

Study the pictures carefully and fill in the diagram to show how a seed becomes a flower.

LIVEWORKSHEETS

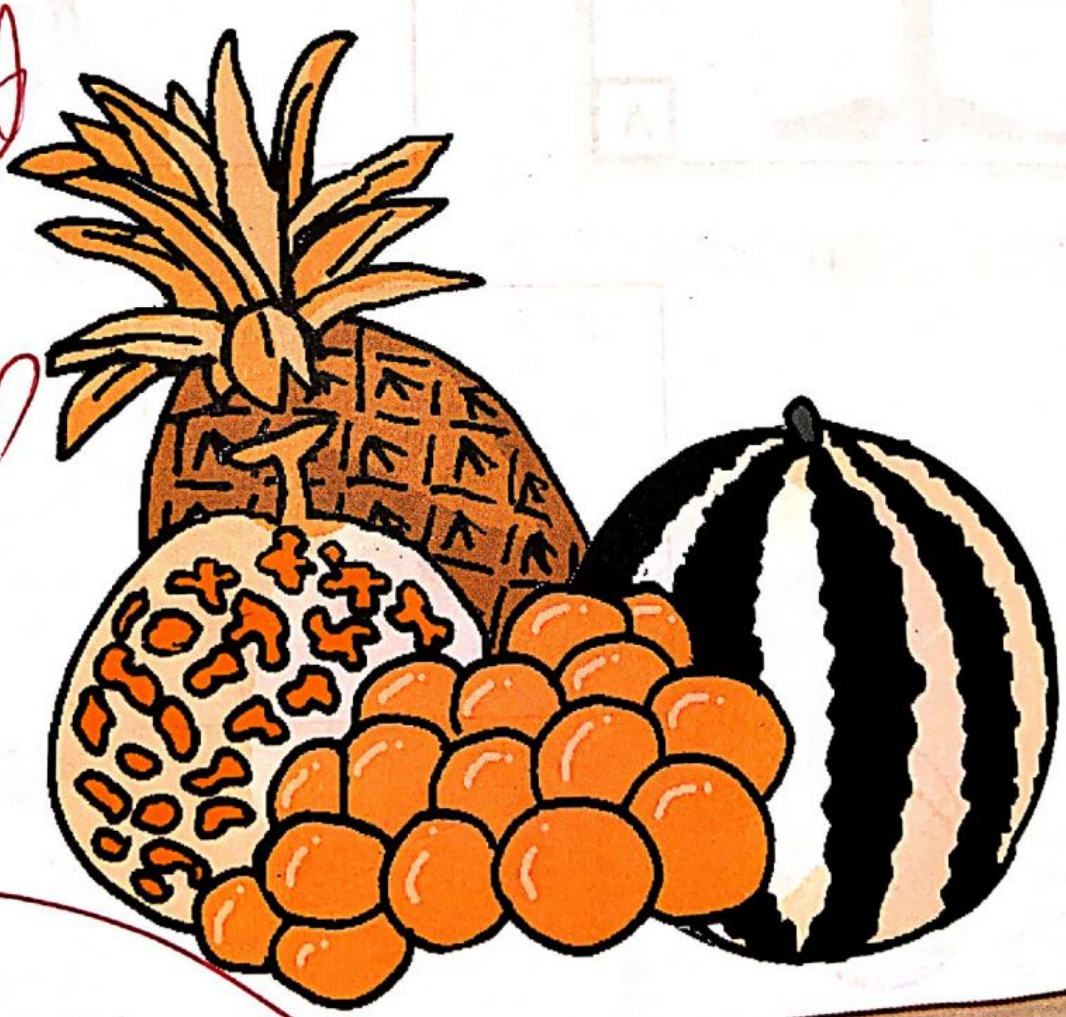

. Why are fruits important to a plant?

It is because they contain _____ that can grow into _____.

LIVEWORKSHEETS